ADDITION

{1-20}

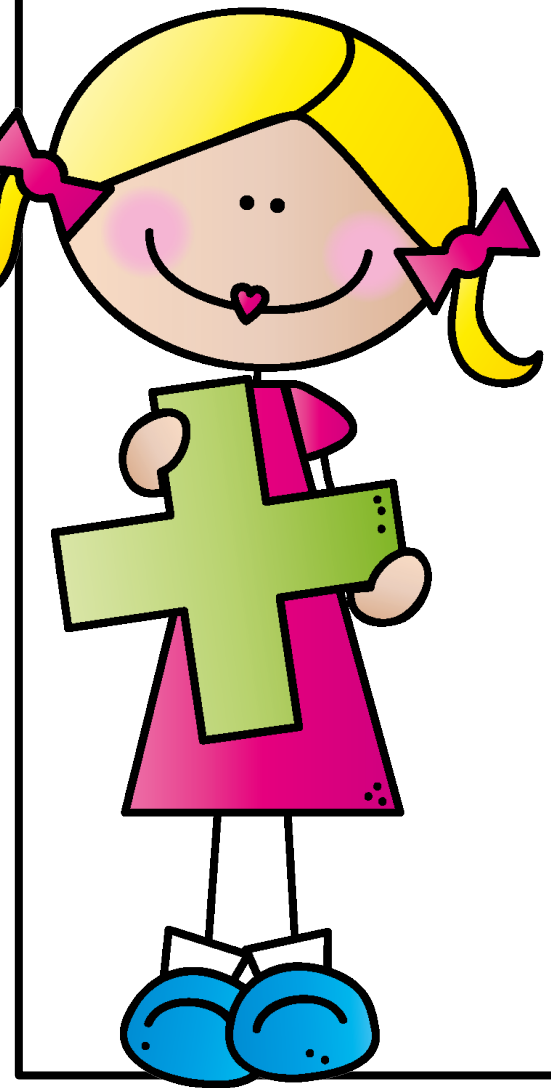

Choose a game:

ADDING PICTURES

ADDING NUMBERS

NUMBER LINES

WORD PROBLEMS

© All Students Can SHINE

Adding PICTURES

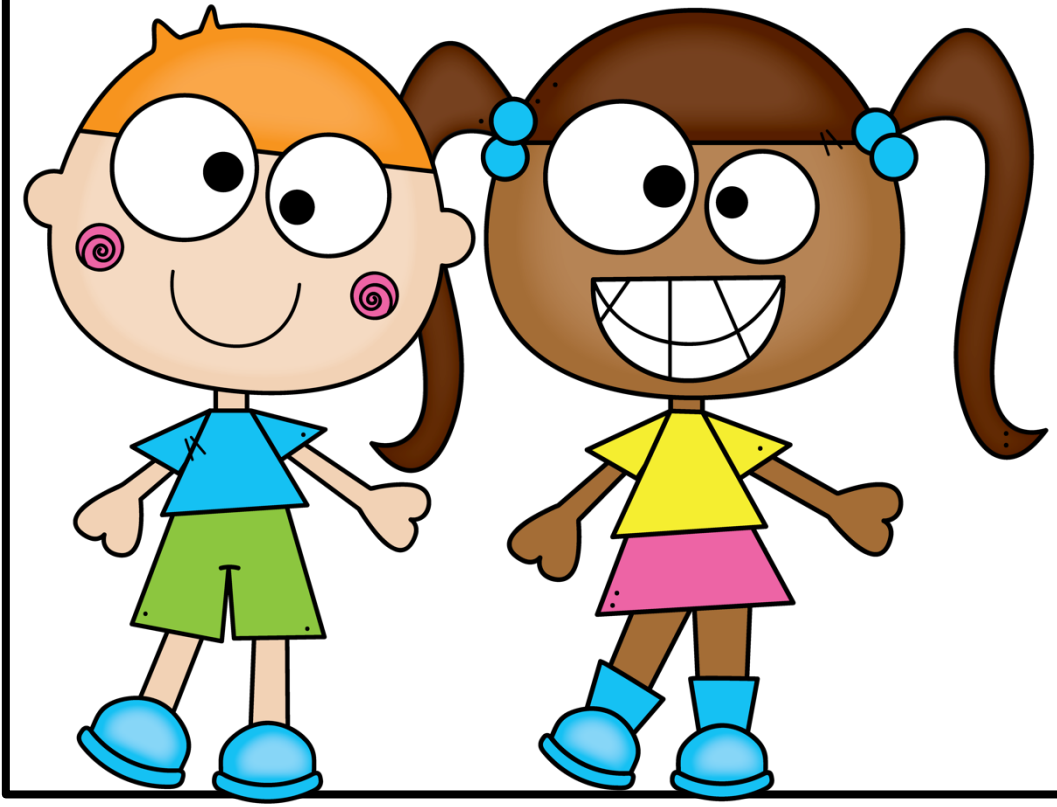

Ready to get started?

yes, please!

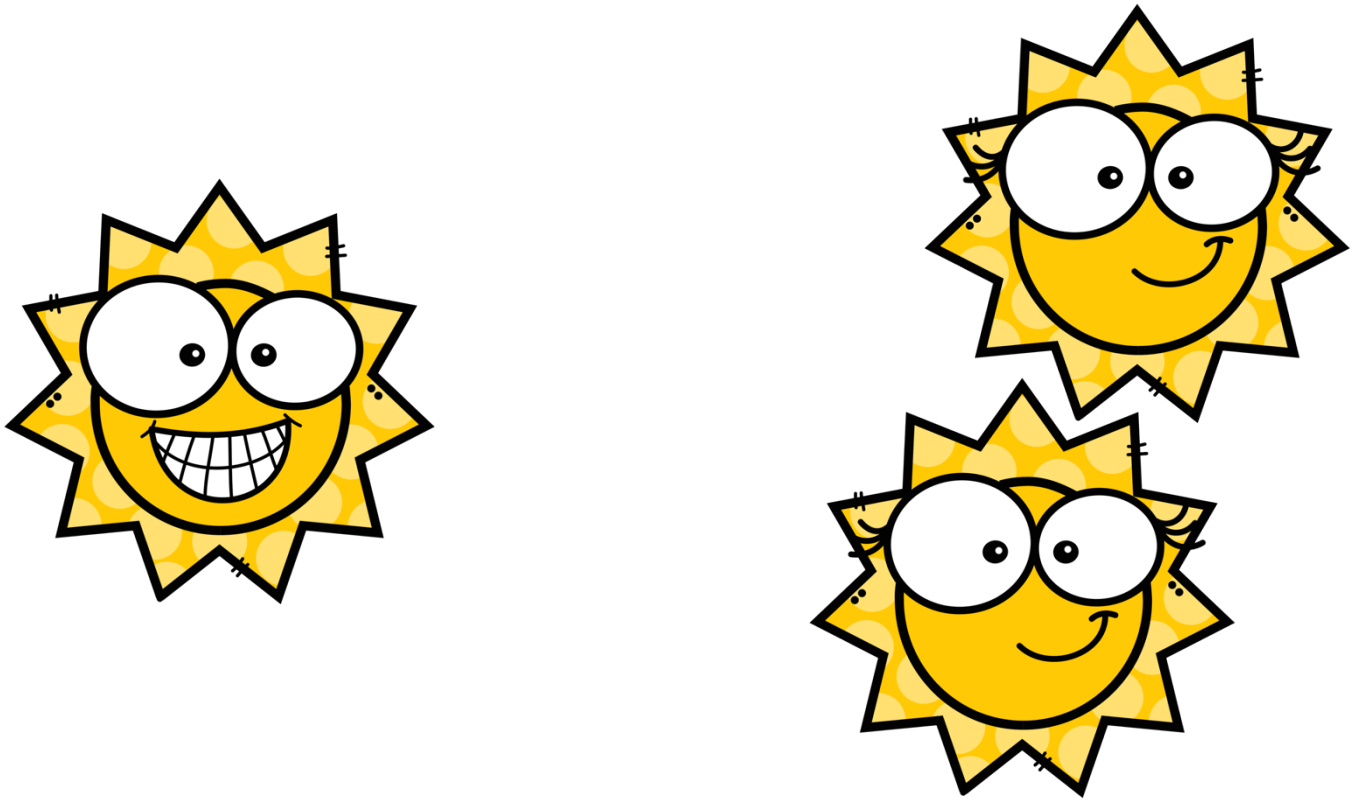

1

How many suns are there in all?

4 3 2

HOME

NEXT

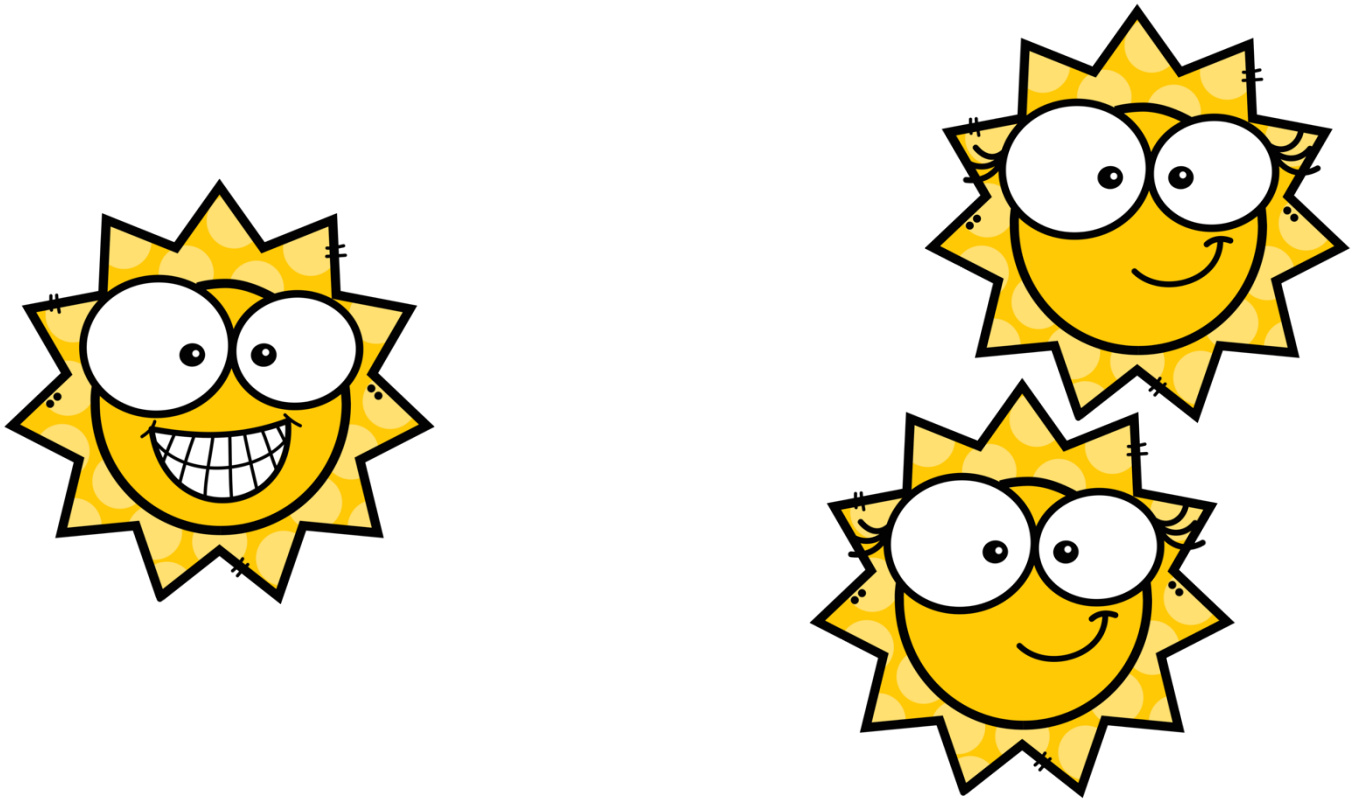

1

How many suns are there in all?

Oops! Try again

HOME

NEXT

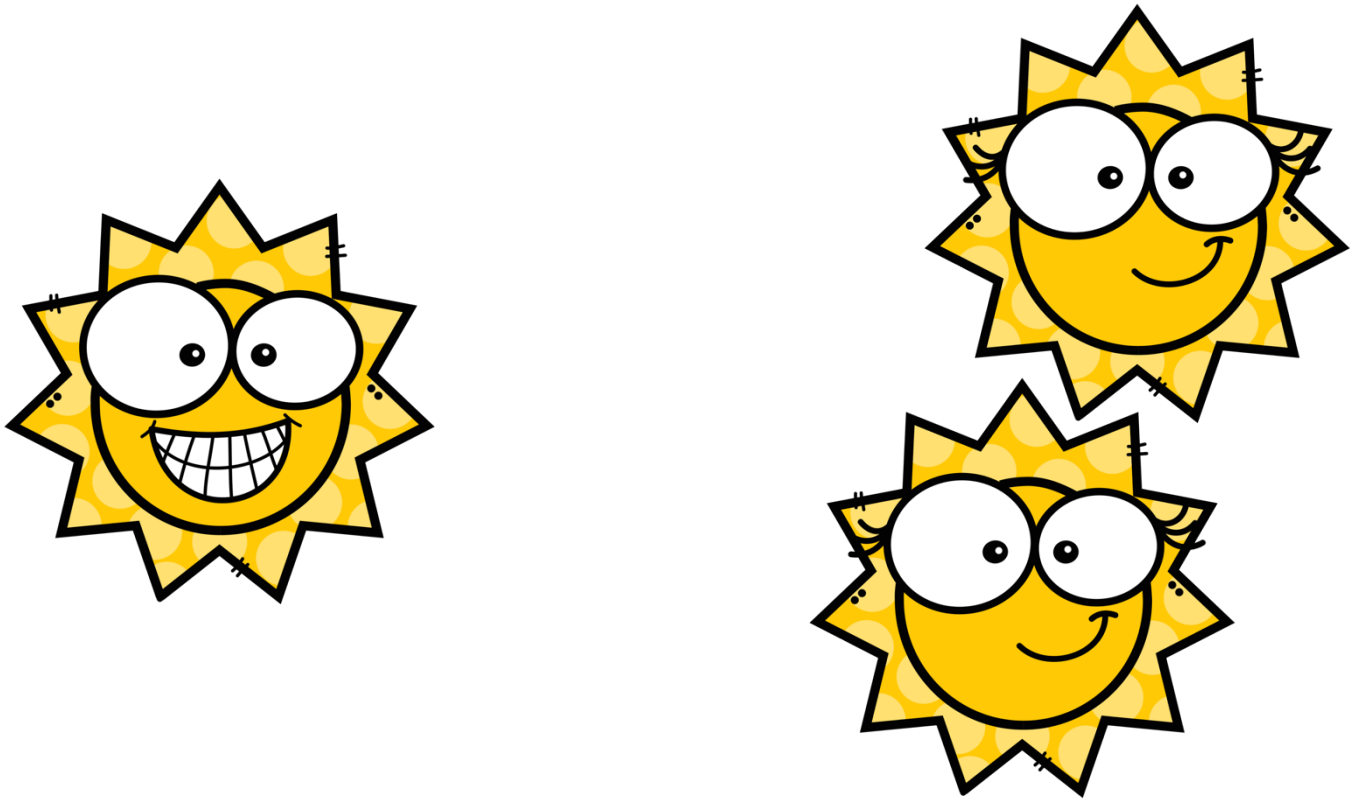

1

YES! There are 3 suns.

4 3 2

HOME

NEXT

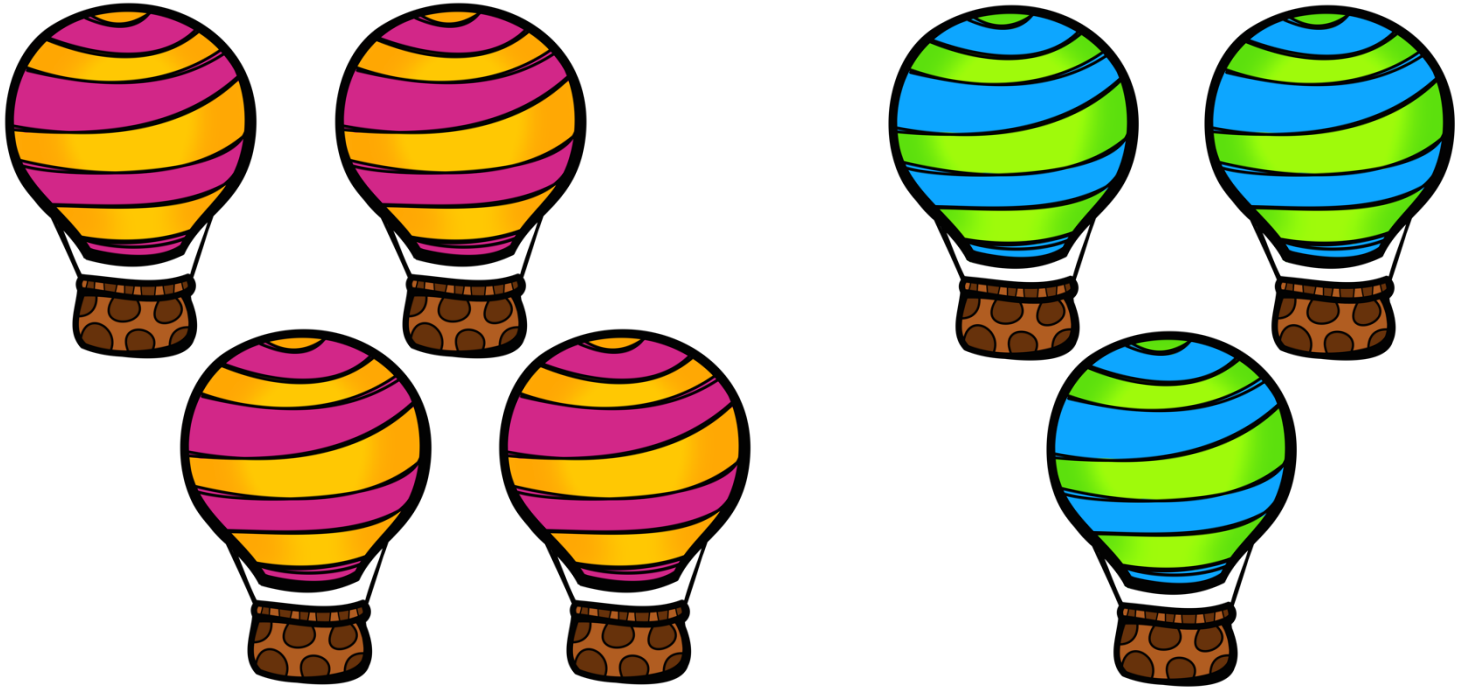

2

How many balloons are there in all?

7 9 5

HOME

NEXT

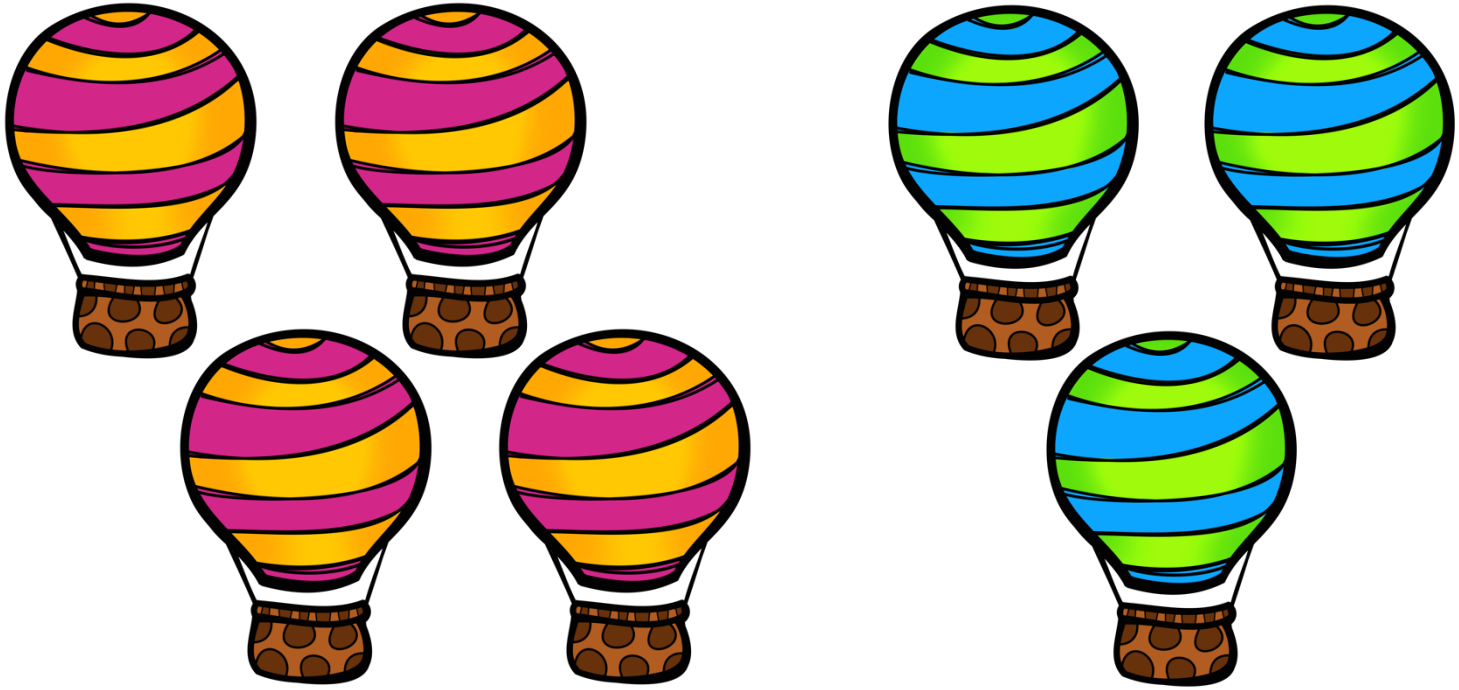

2

How many balloons are there in all?

Oops! Try again

HOME

NEXT

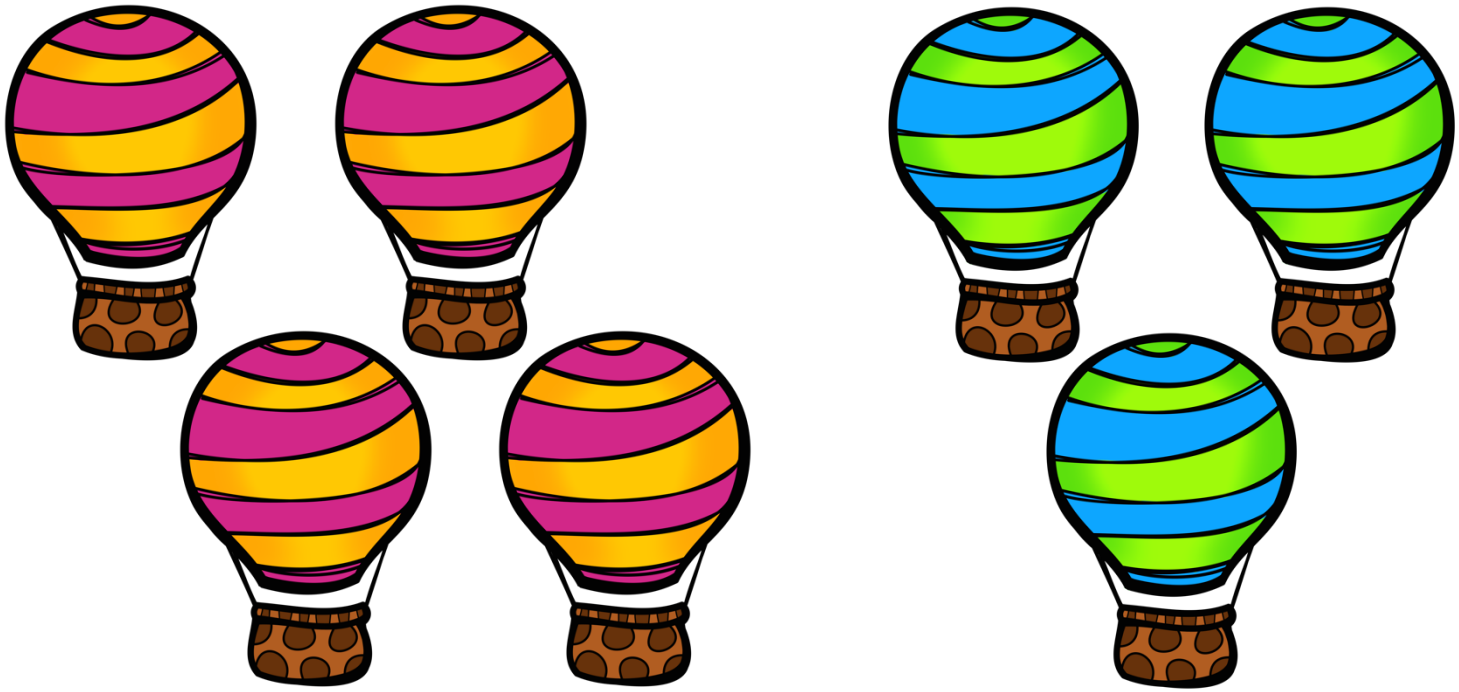

2

YES! There are 7 balloons.

7 9 5

HOME

NEXT

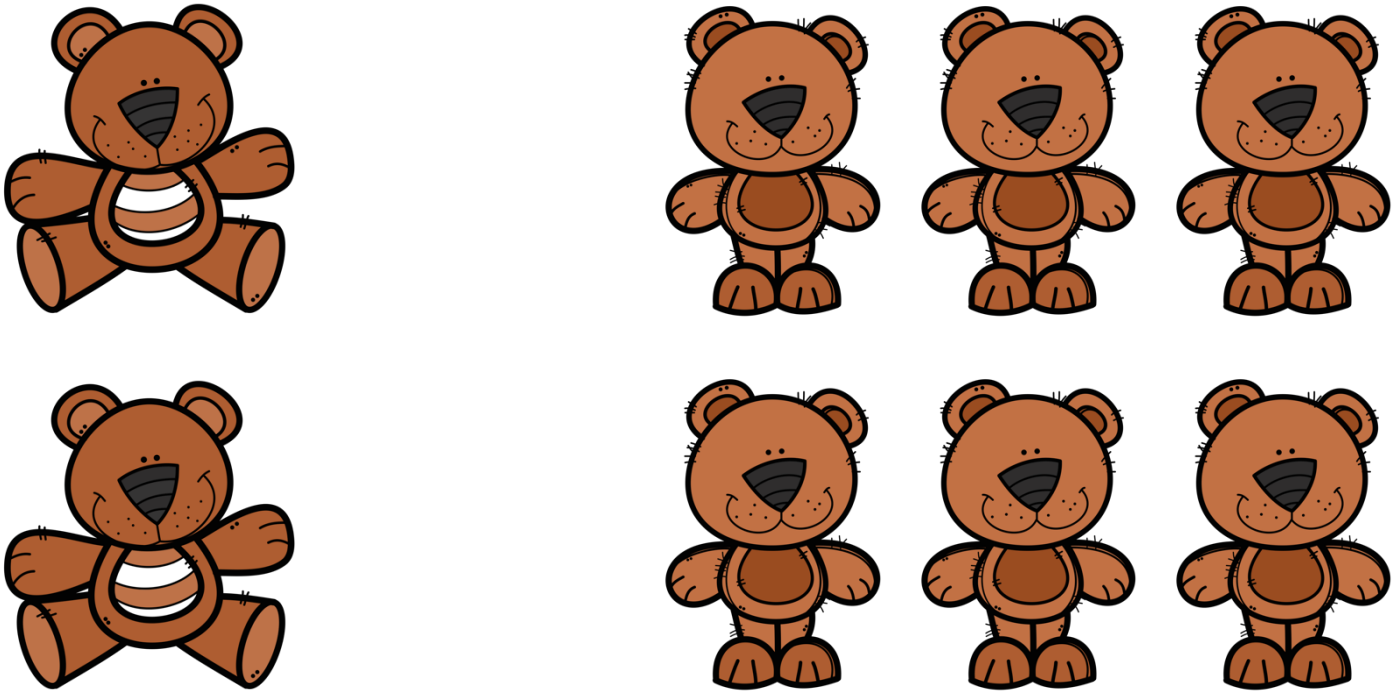

3

How many bears are there in all?

8 5 7

HOME

NEXT

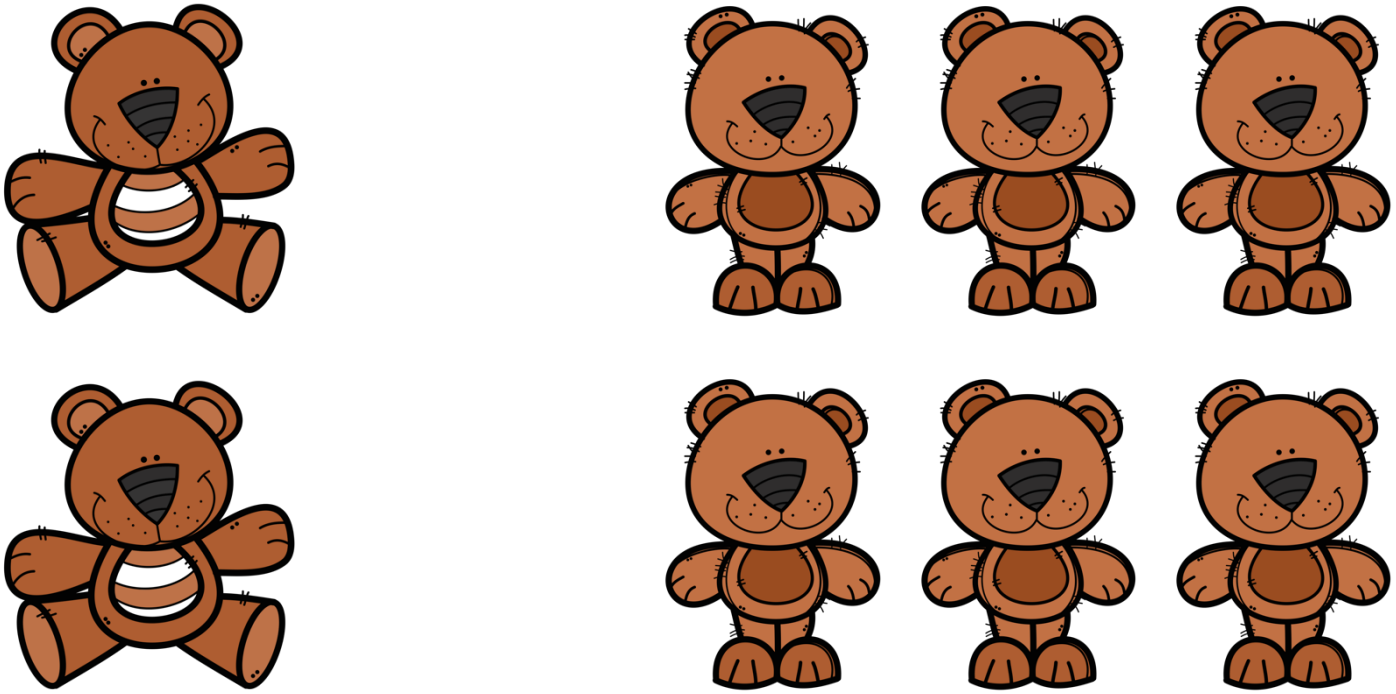

3

How many bears are there in all?

Oops! Try again

HOME

NEXT

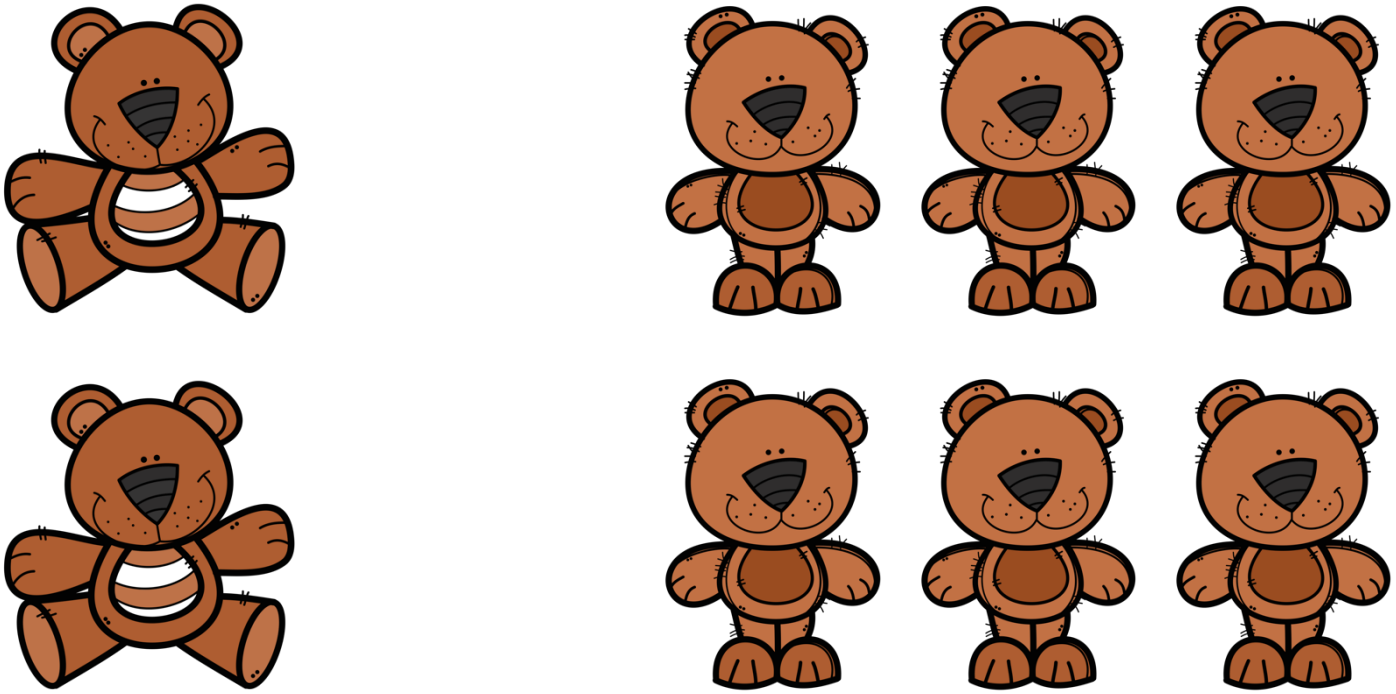

3

YES! There are 8 bears.

8 5 7

HOME

NEXT

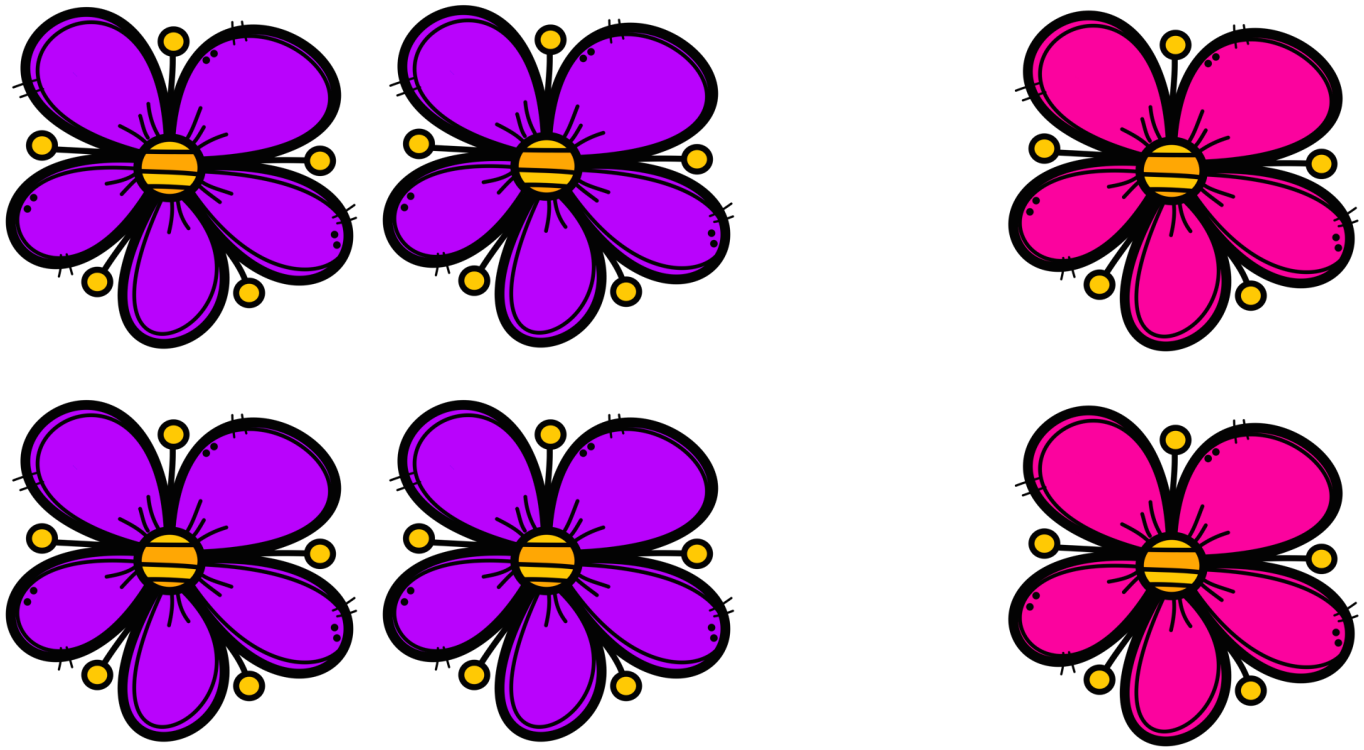

4

How many flowers are there in all?

9 4 6

HOME

NEXT

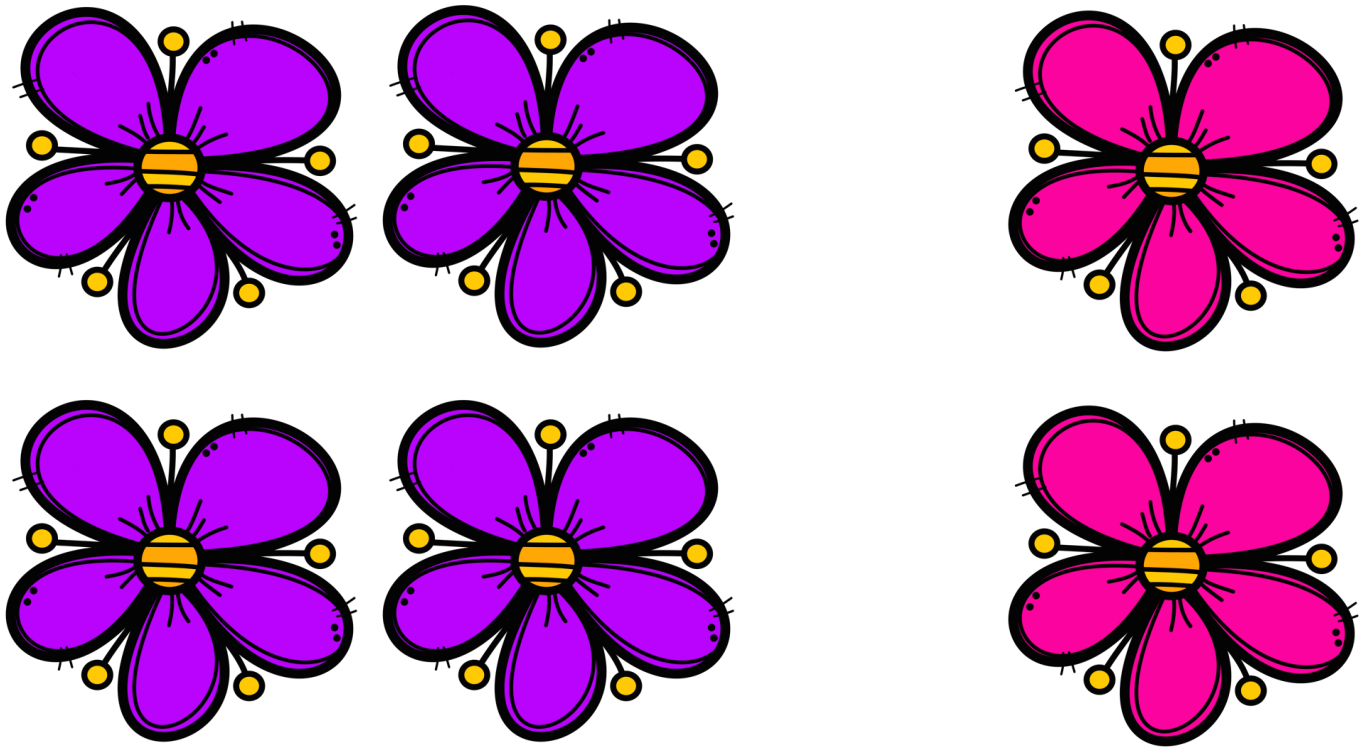

4

How many flowers are there in all?

Oops! Try again

HOME

NEXT

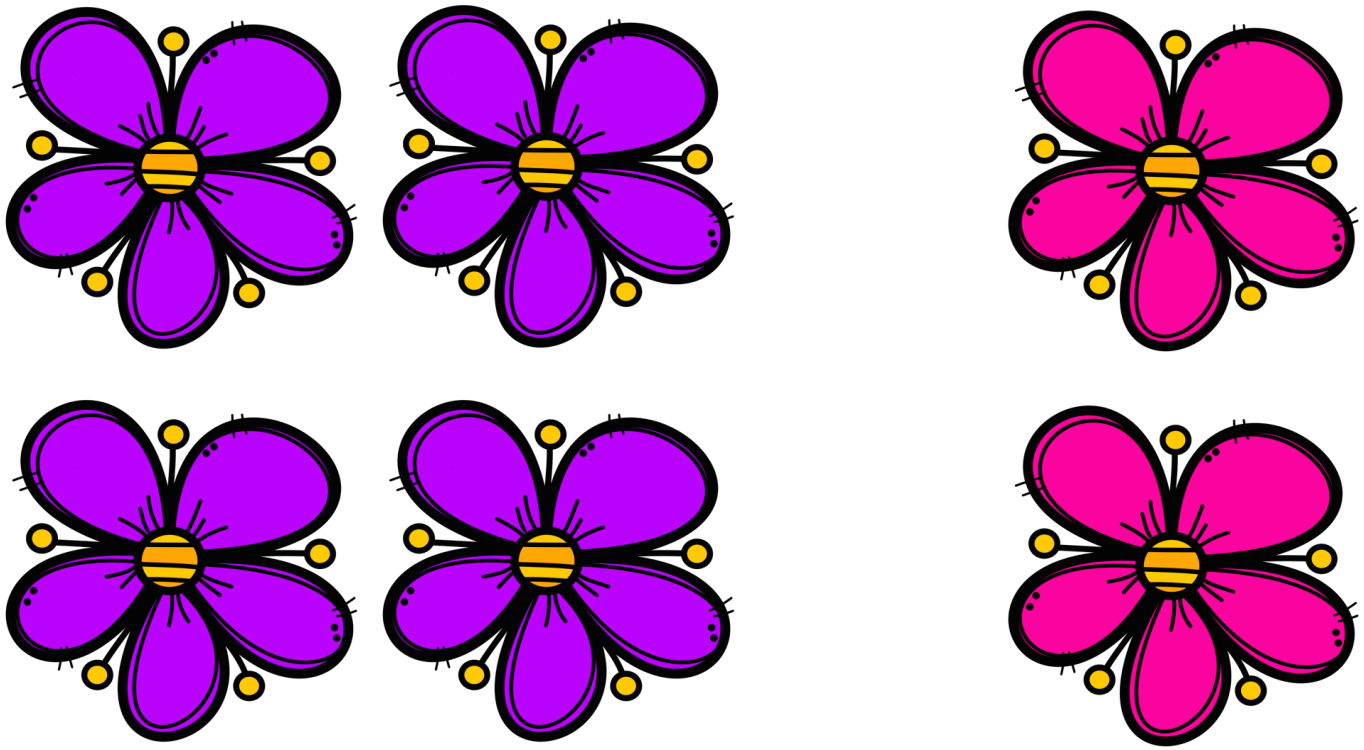

4

YES! There are 6 flowers.

9 4 6

HOME

NEXT

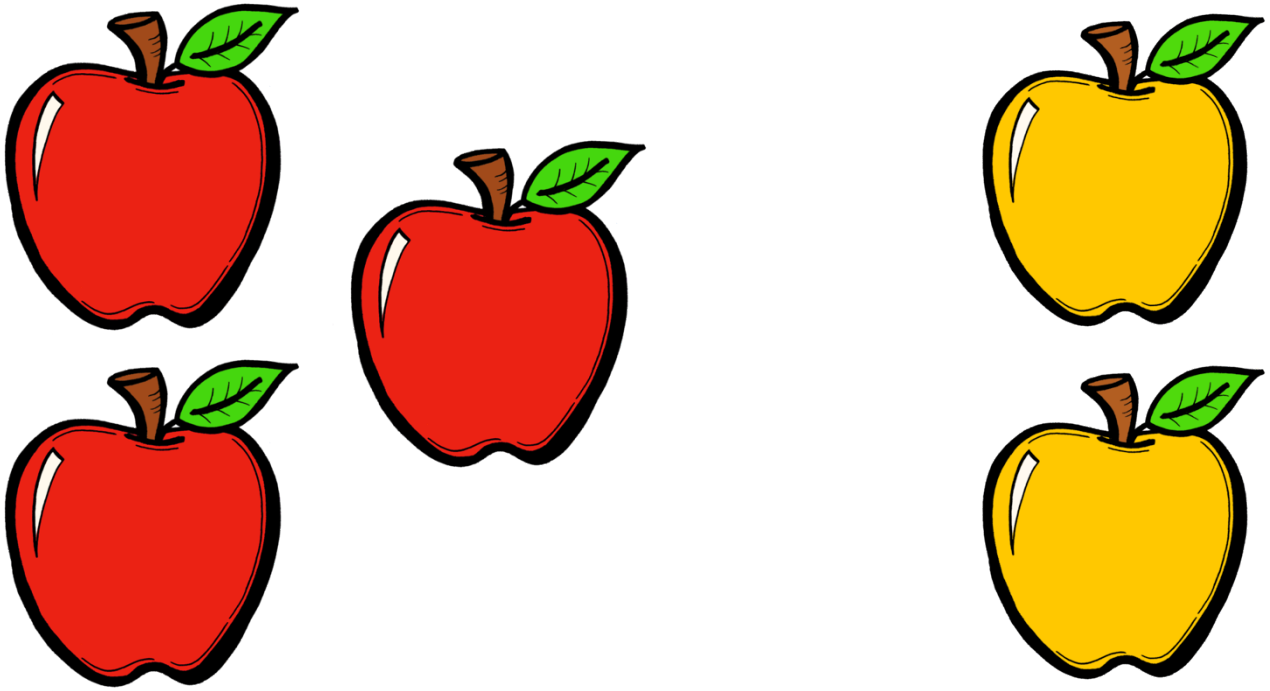

5

How many apples are there in all?

8 5 7

HOME

NEXT

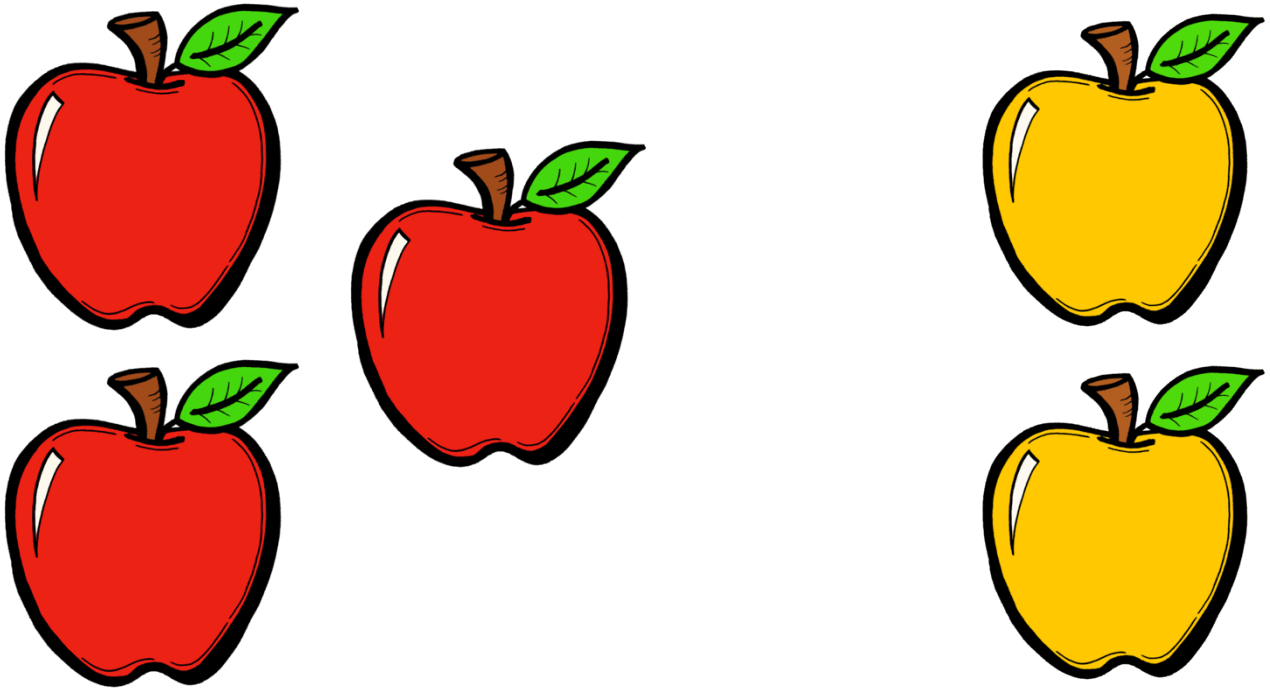

5

How many apples are there in all?

Oops! Try again

HOME

NEXT

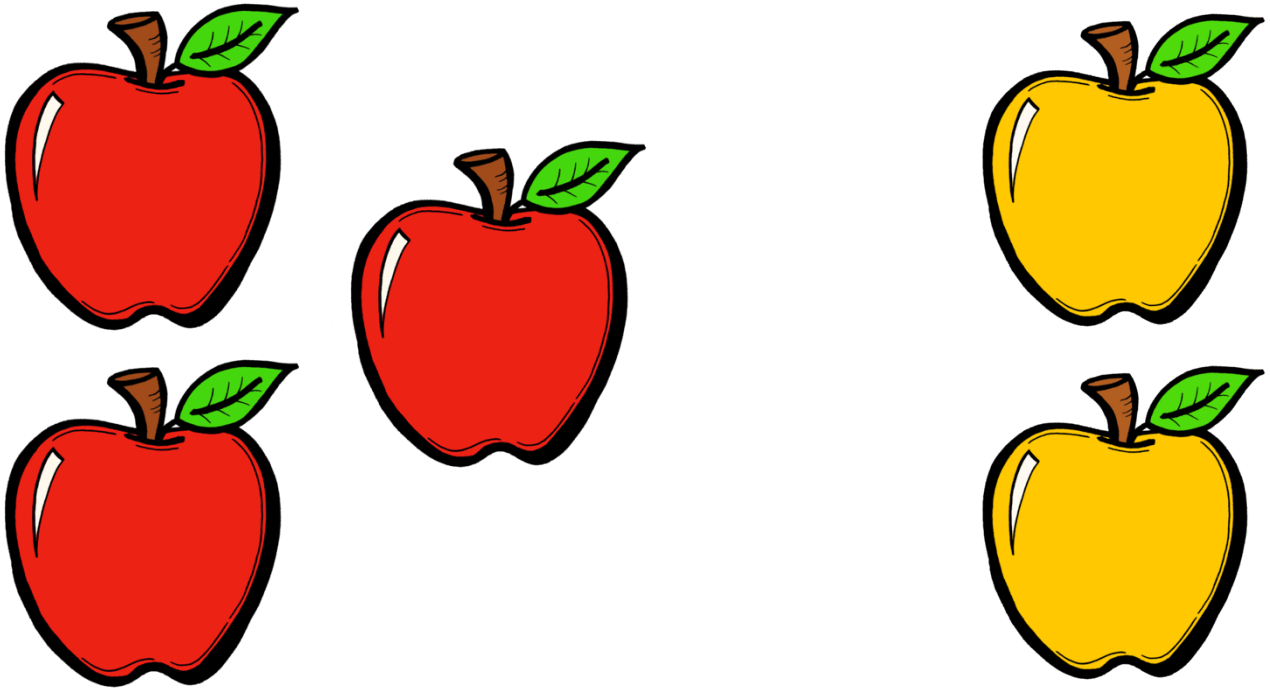

5

YES! There are 5 apples.

8 5 7

HOME

NEXT

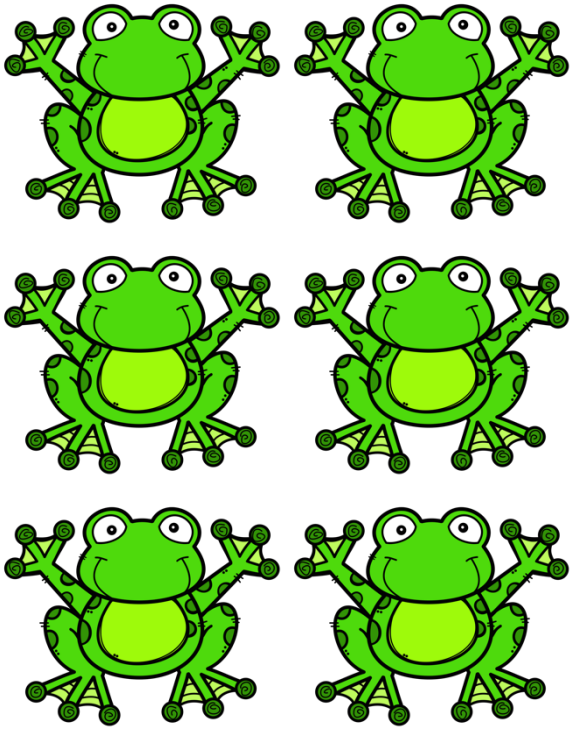

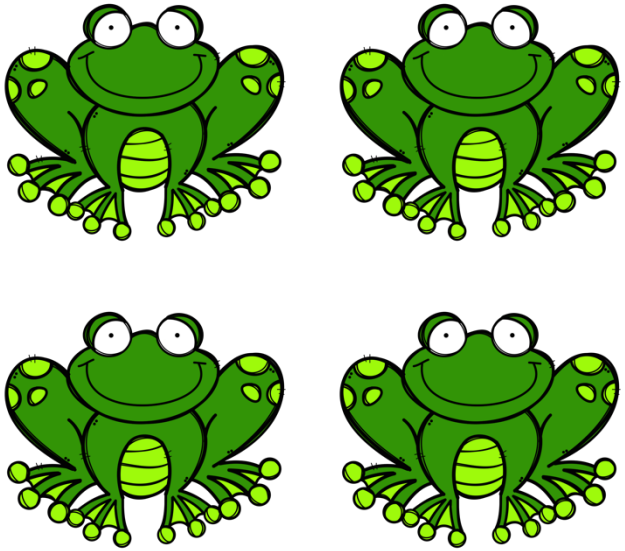

6

How many frogs are there in all?

12 | 10 | 6

HOME

NEXT

6

How many frogs are there in all?

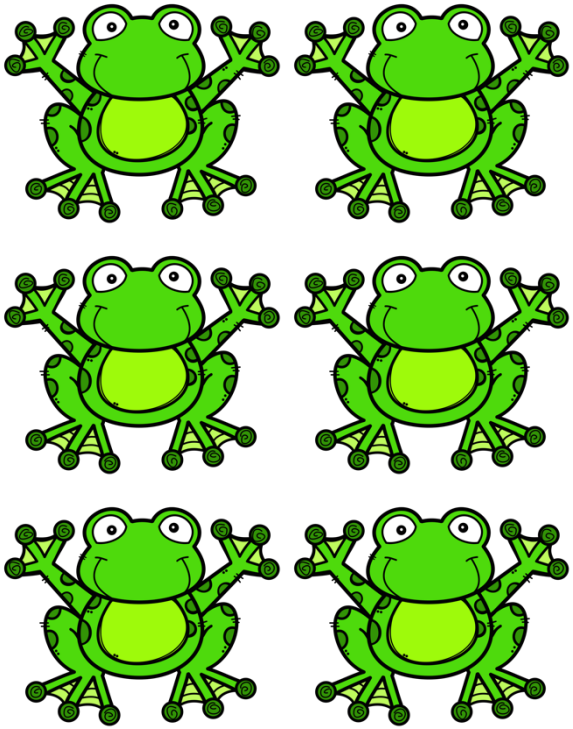

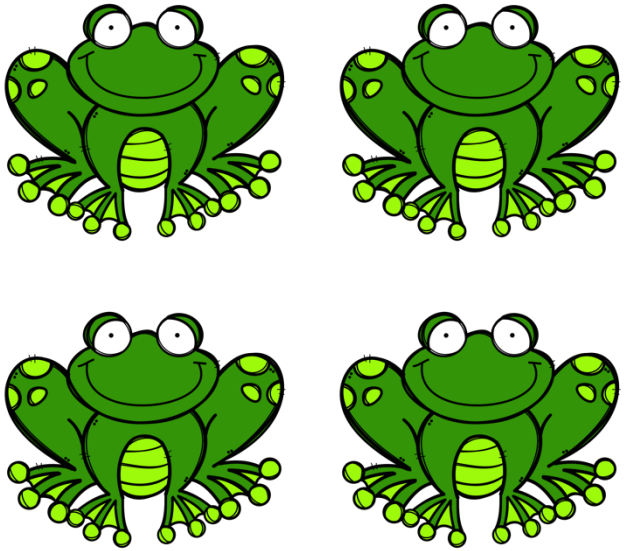

Oops! Try again

HOME

NEXT

6

YES! There are 10 frogs.

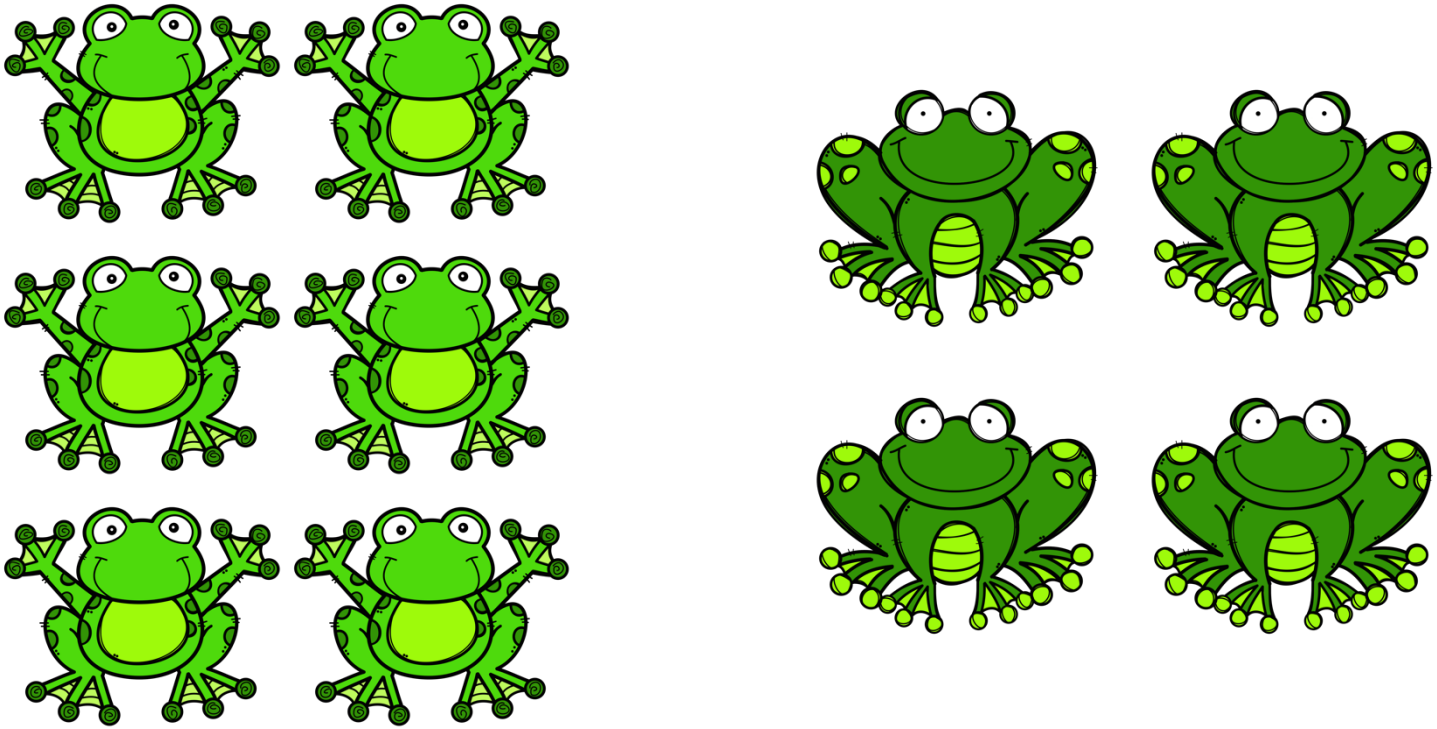

12 10 6

HOME

NEXT

7

How many hearts are there in all?

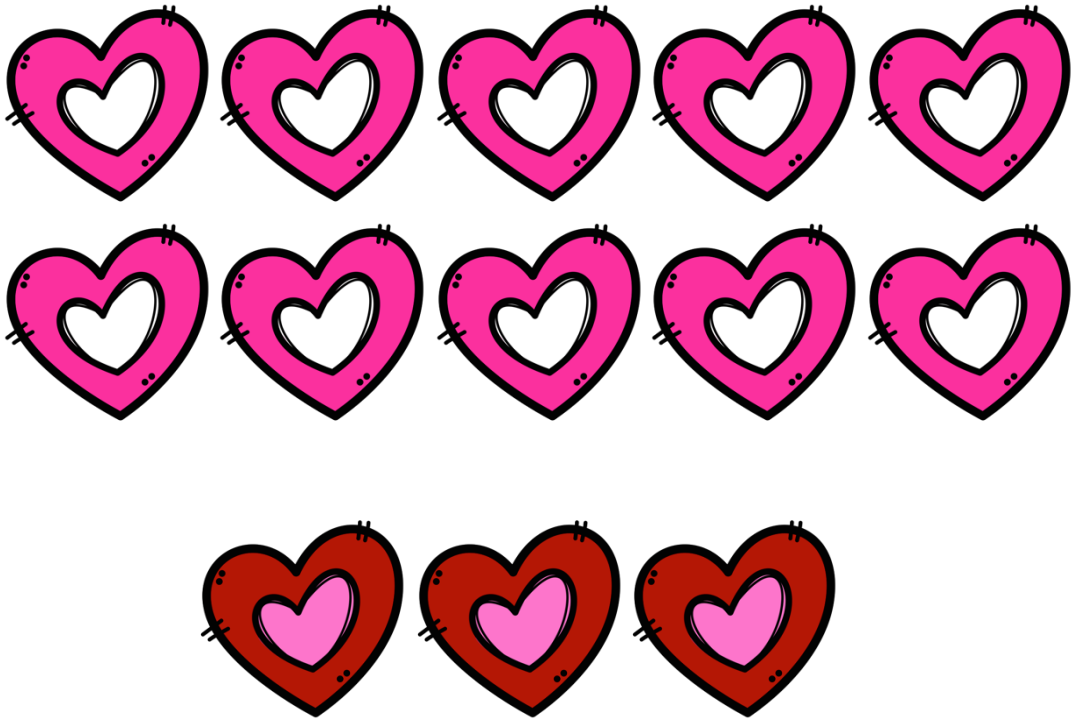

13 10 15

HOME

NEXT

7

How many hearts are there in all?

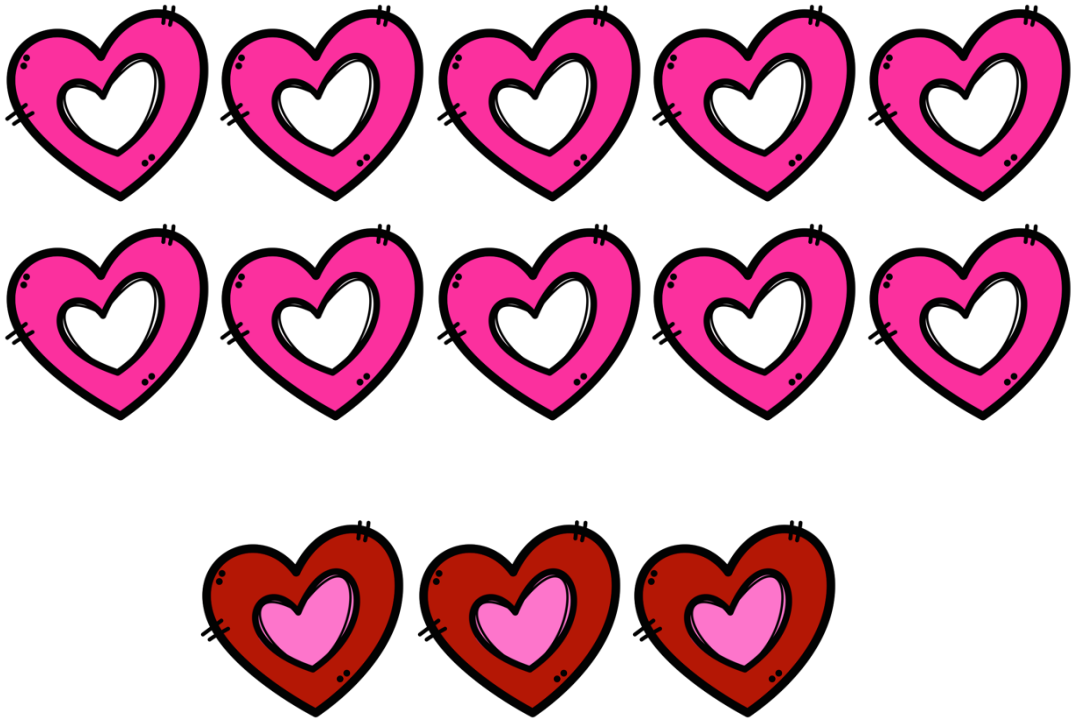

Oops! Try again

HOME

NEXT

7

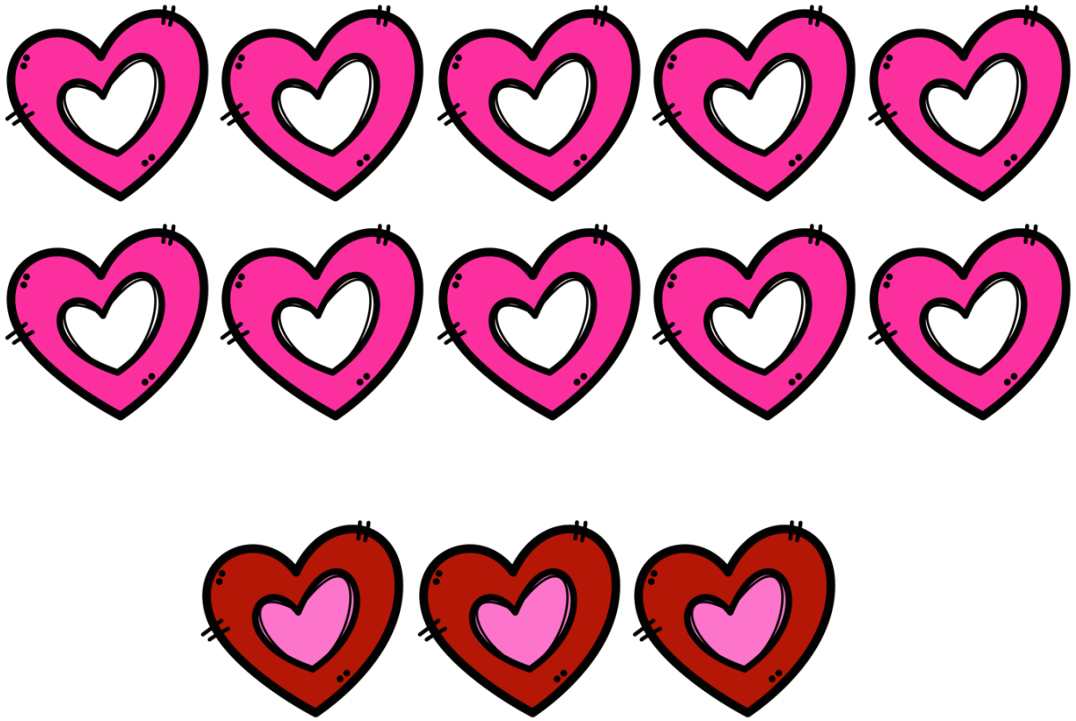

YES! There are 13 hearts.

13 10 15

HOME

NEXT

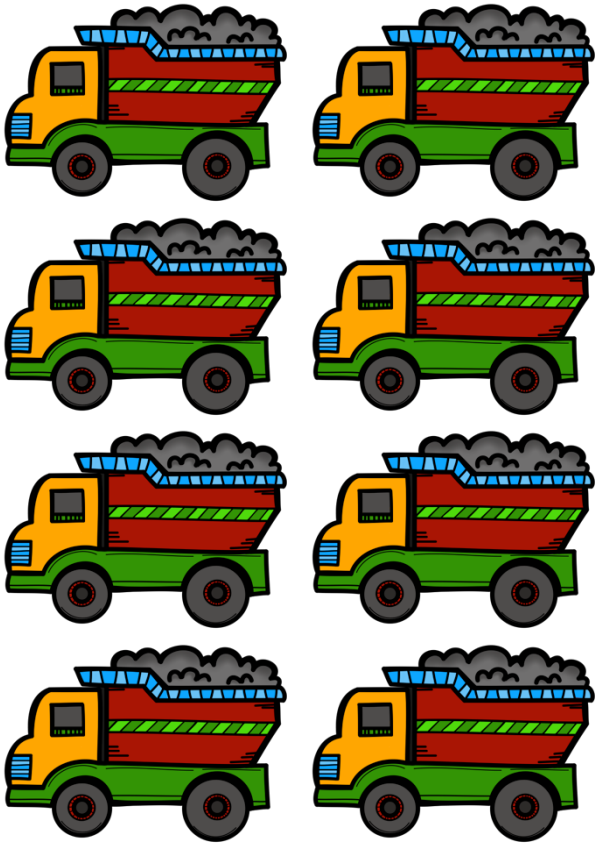

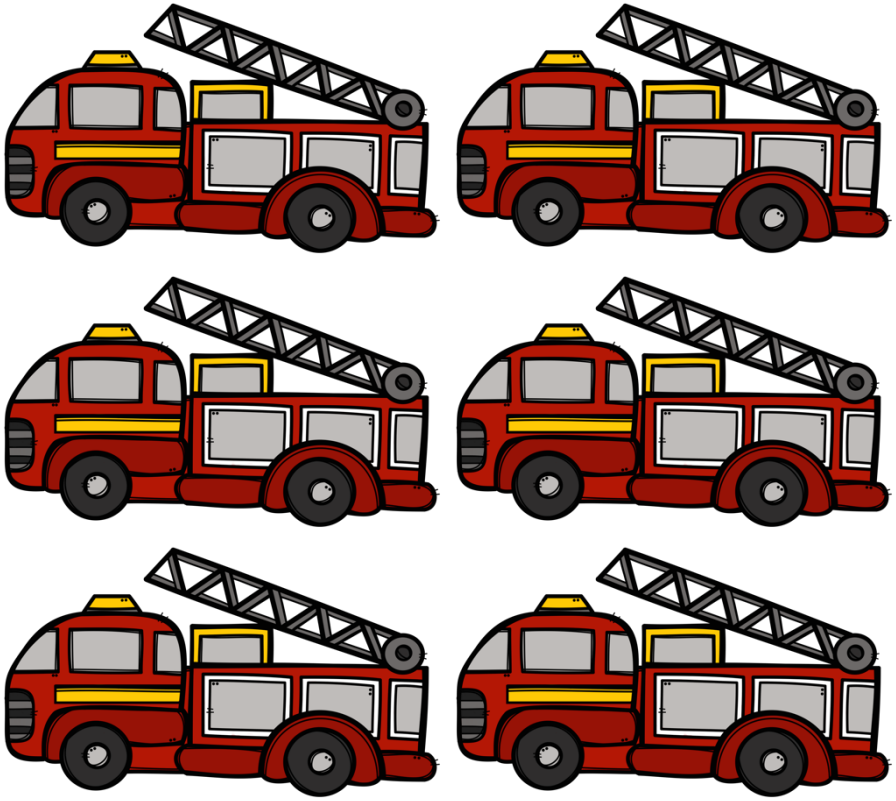

8

How many trucks are there in all?

18

12

14

HOME

NEXT

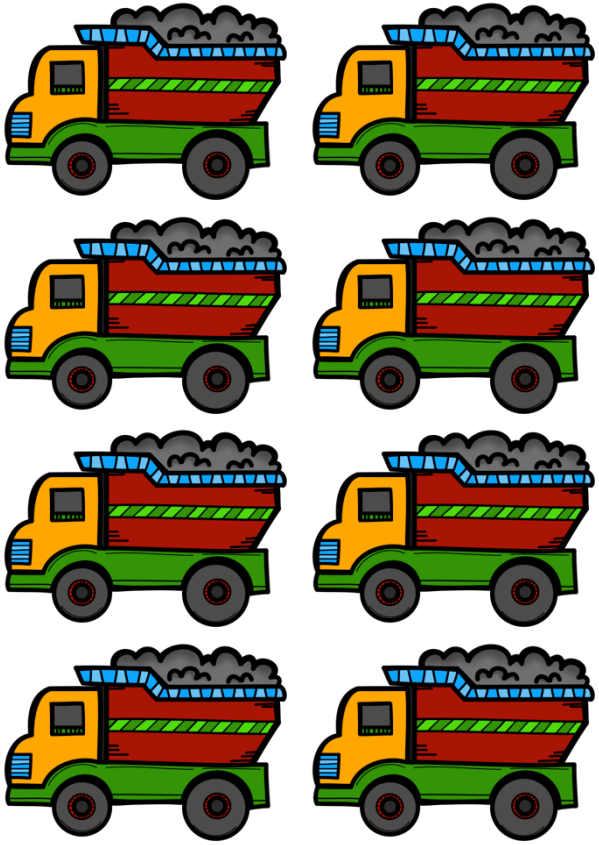

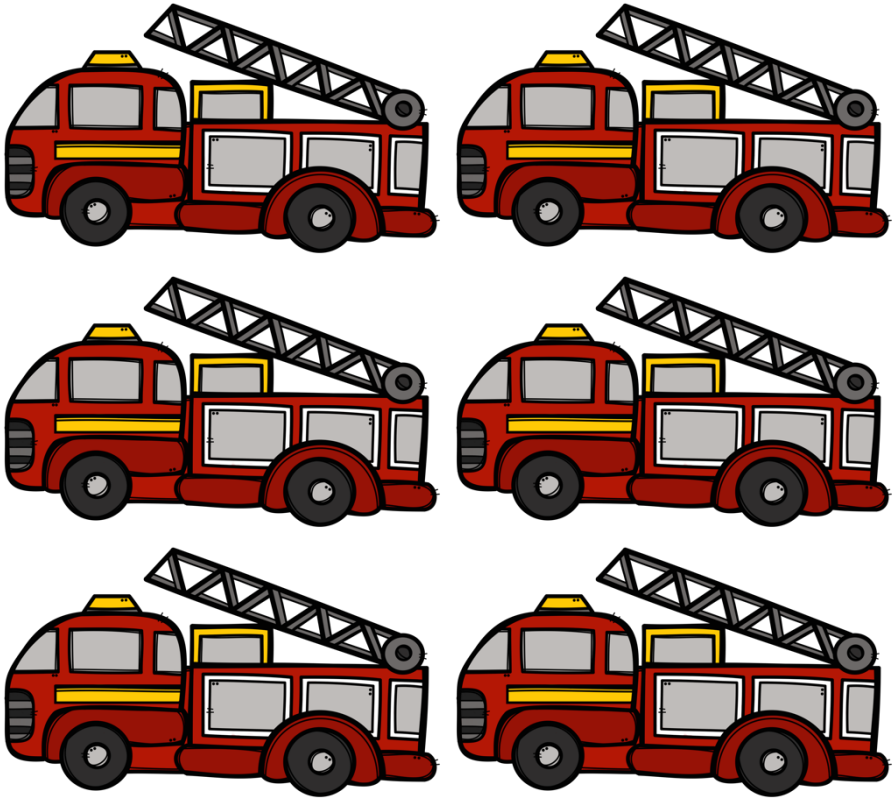

8

How many trucks are there in all?

Oops! Try again

HOME

NEXT

8

YES! There are 14 trucks.

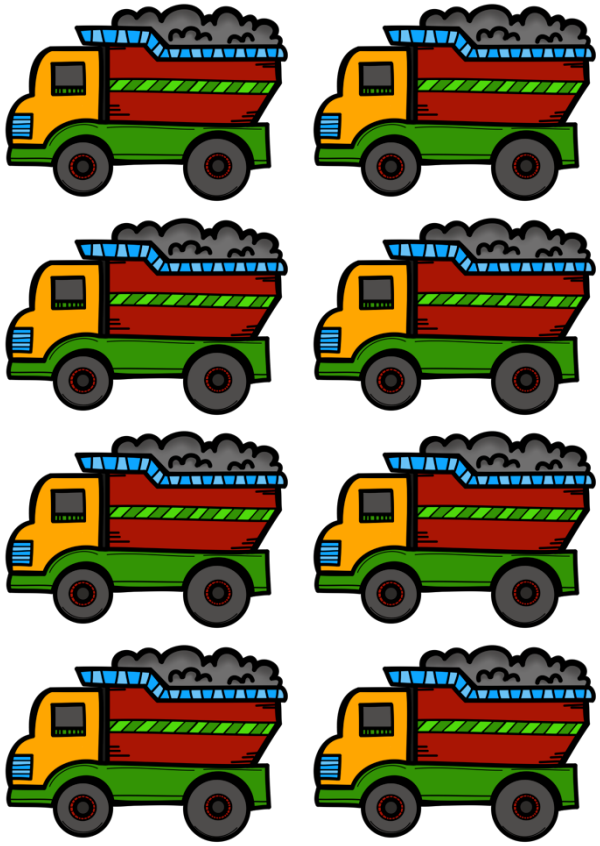

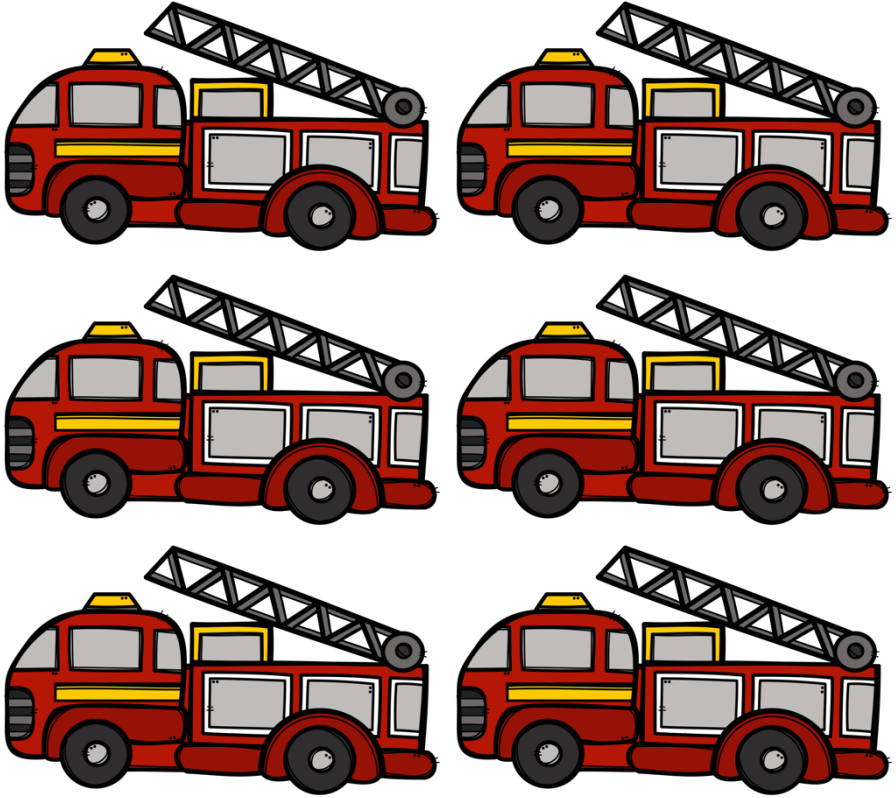

18

12

14

HOME

NEXT

9

How many robots are there in all?

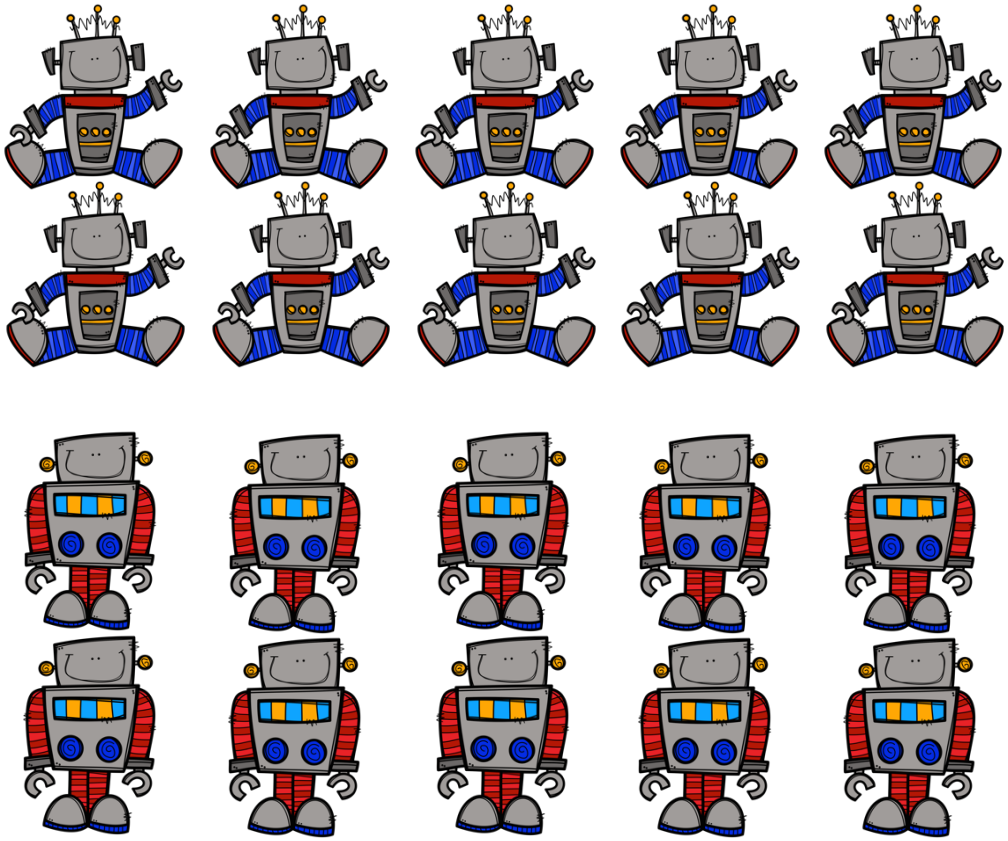

19 12 20

HOME

NEXT

How many robots are there in all?

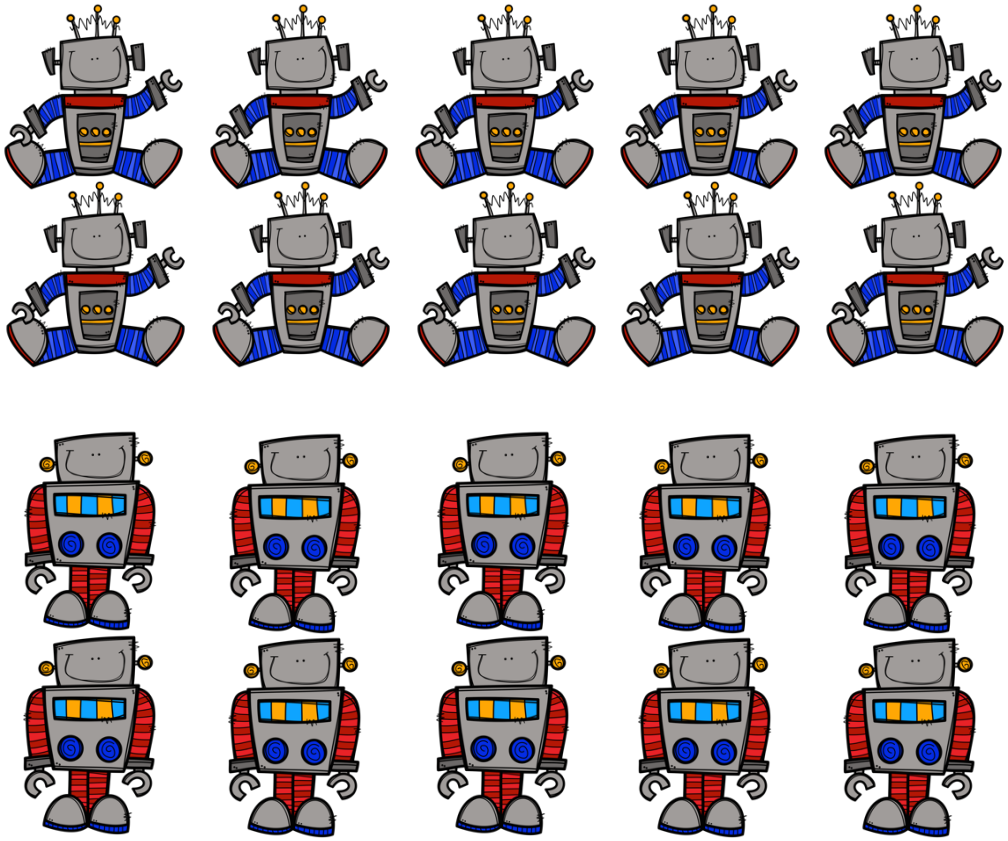

Oops! Try again

HOME

NEXT

9

YES! There are 20 robots.

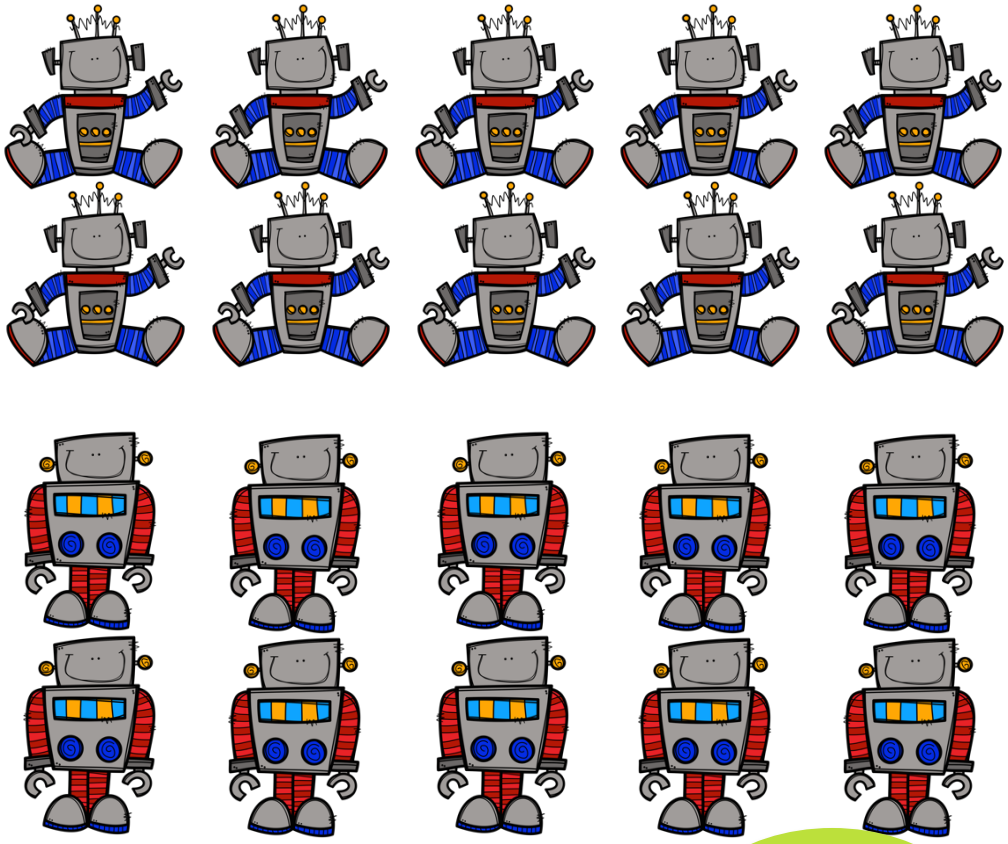

19 12 20

HOME

NEXT

10

How many unicorns are there in all?

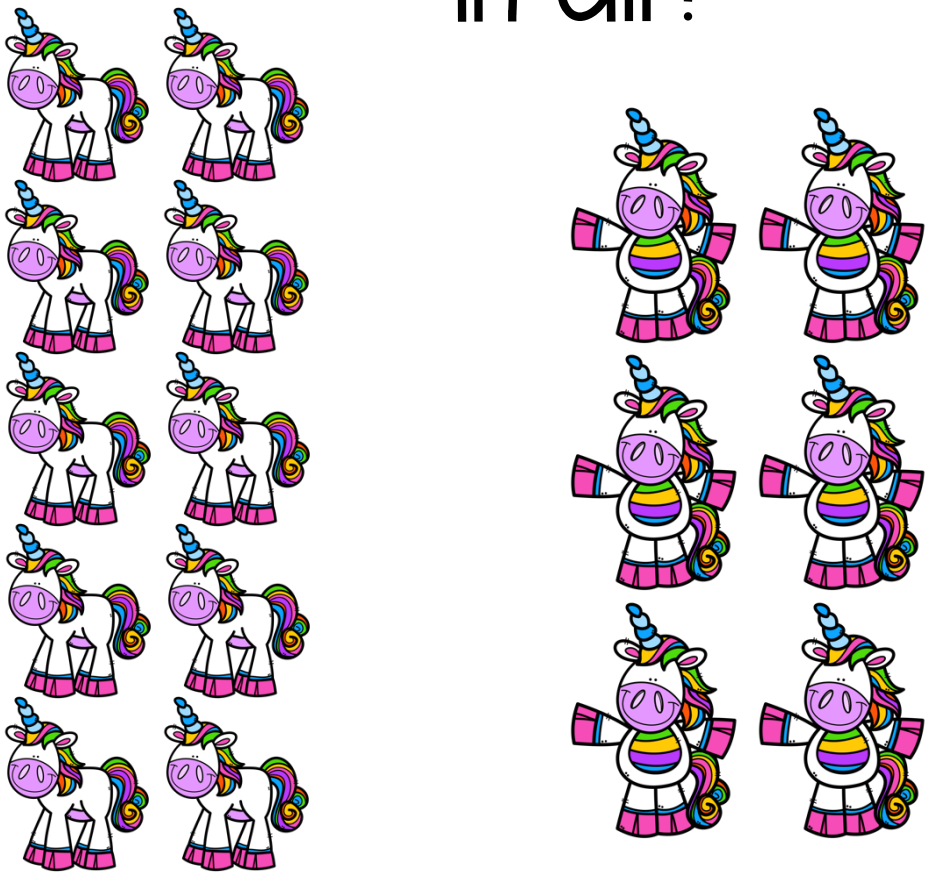

16 15 17

HOME

NEXT

10

How many unicorns are there in all?

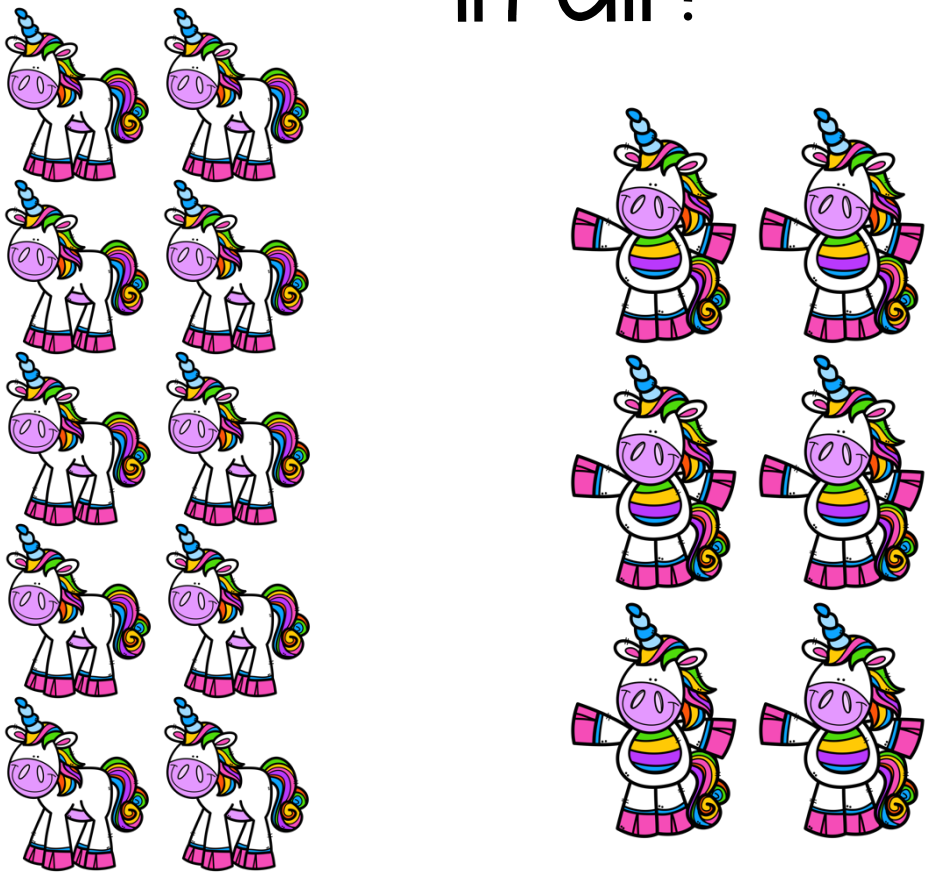

Oops! Try again

HOME

NEXT

10

YES! There are 16 unicorns.

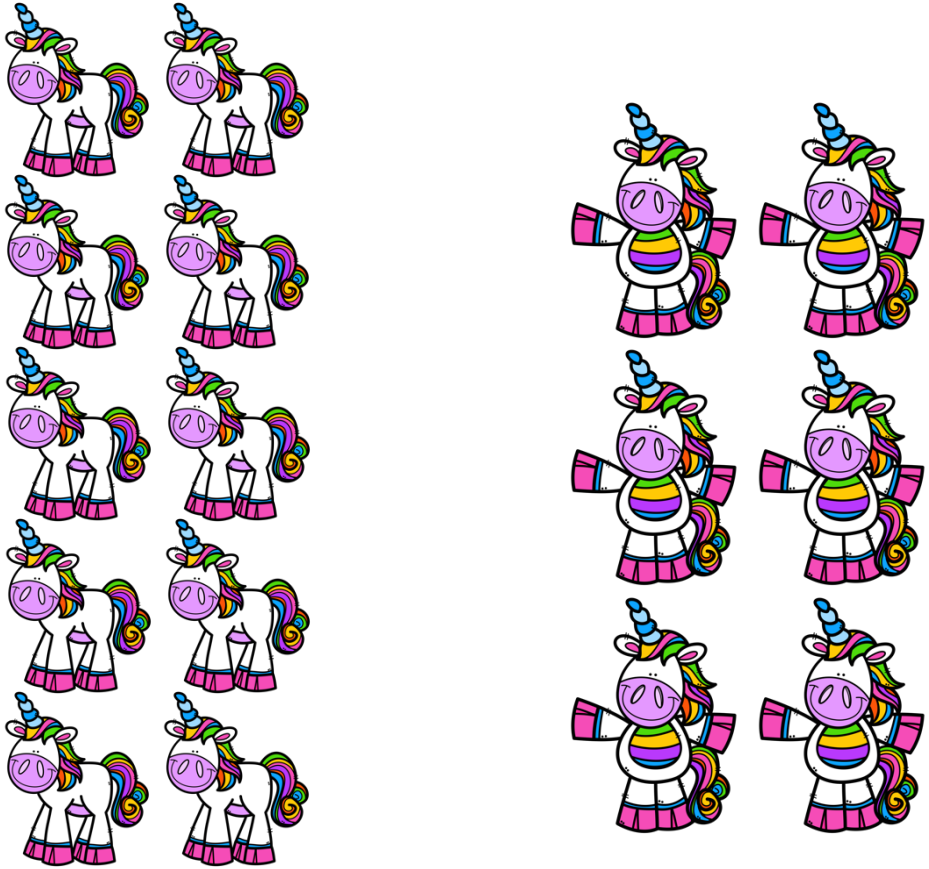

16 15 17

HOME

NEXT

YOU DID IT!

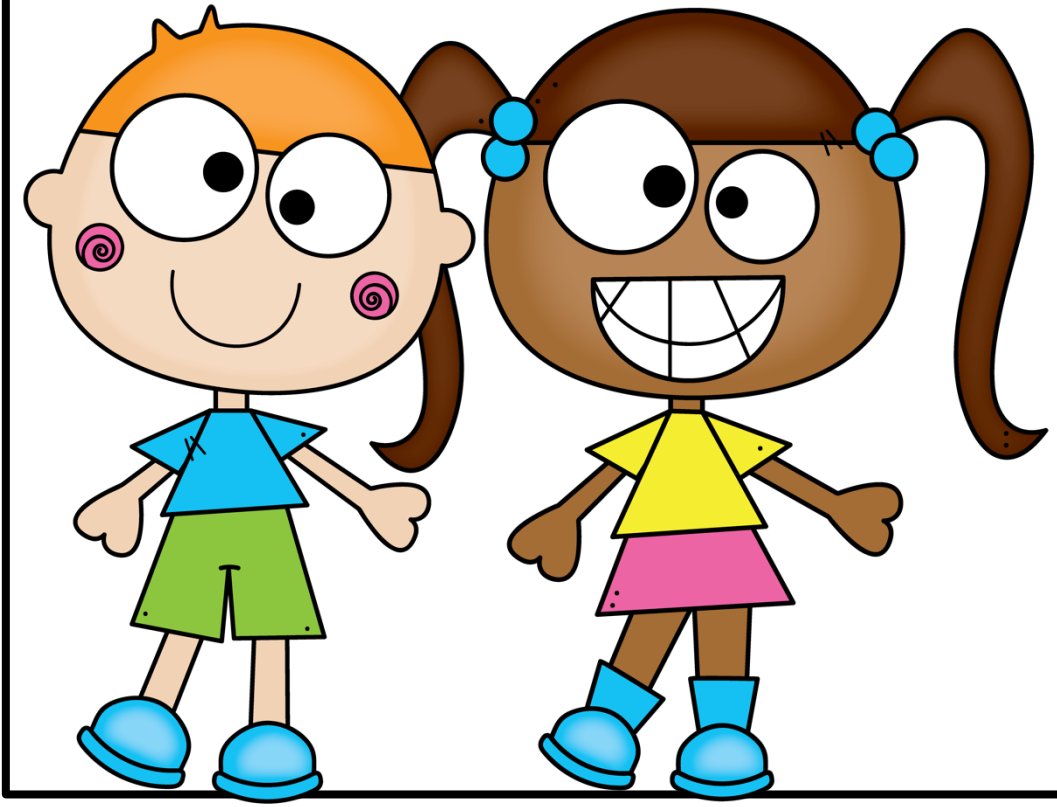

Want to play another game?

yes, please!

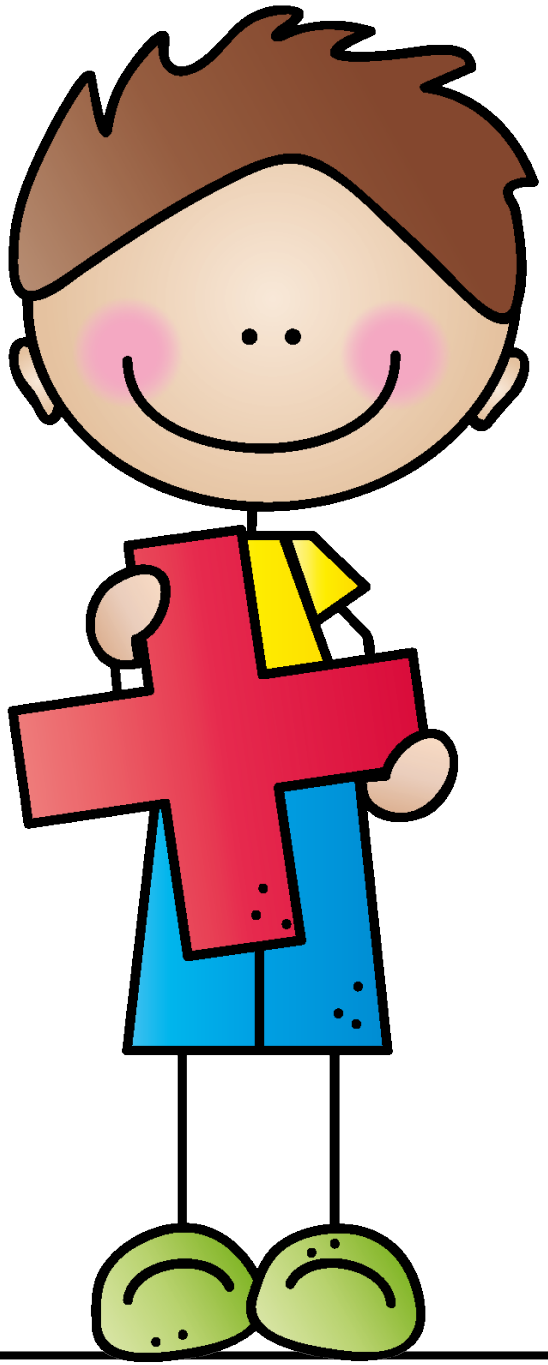

Adding NUMBERS

Ready to get started?

yes, please!

1

What is the sum?

2+1=

5 3 4

HOME

NEXT

1

What is the sum?

2+1=

Oops! Try again

HOME

NEXT

1

YES! The sum is 3.

2+1=

5 3 4

HOME

NEXT

2

What is the sum?

4+0=

4 5 6

HOME

NEXT

2

What is the sum?

4+0=

Oops! Try again

HOME

NEXT

2

YES! The sum is 4.

4+0=

4 5 6

HOME

NEXT

3

What is the sum?

3+2=

7 3 5

HOME

NEXT

3

What is the sum?

3+2=

Oops! Try again

HOME

NEXT

3

YES! The sum is 5.

3+2=

7 3 5

HOME

NEXT

4

What is the sum?

1+5=

7 4 6

HOME

NEXT

4

What is the sum?

1+5=

Oops! Try again

HOME

NEXT

4

YES! The sum is 6.

1+5=

7 4 6

HOME

NEXT

5

What is the sum?

2+6=

8 4 9

HOME

NEXT

5

What is the sum?

2+6=

Oops! Try again

HOME

NEXT

5

YES! The sum is 8.

2+6=

8 4 9

HOME

NEXT

6

What is the sum?

5+5=

10 | 9 | 11

HOME

NEXT

6

What is the sum?

5+5=

Oops! Try again

HOME

NEXT

6

YES! The sum is 10.

5+5=

10 9 11

HOME

NEXT

7

What is the sum?

10 + 8 =

9 | 18 | 13

HOME

NEXT

7

What is the sum?

10+8=

Oops! Try again

HOME

NEXT

7

YES! The sum is 18.

10 + 8 =

9

18

13

HOME

NEXT

8

What is the sum?

7+5=

10 12 9

HOME

NEXT

8

What is the sum?

7+5=

Oops! Try again

HOME

NEXT

8

YES! The sum is 12.

7+5=

10 12 9

HOME

NEXT

9

What is the sum?

$$6 + 9 =$$

15 16 17

HOME

NEXT

9

What is the sum?

$$6+9=$$

Oops! Try again

HOME

NEXT

9

YES! The sum is 15.

6+9=

15 16 17

HOME

NEXT

10

What is the sum?

12+1=

11 13 15

HOME

NEXT

10

What is the sum?

12+1=

Oops! Try again

HOME

NEXT

10

YES! The sum is 13.

12+1=

11 13 15

HOME

NEXT

YOU DID IT!

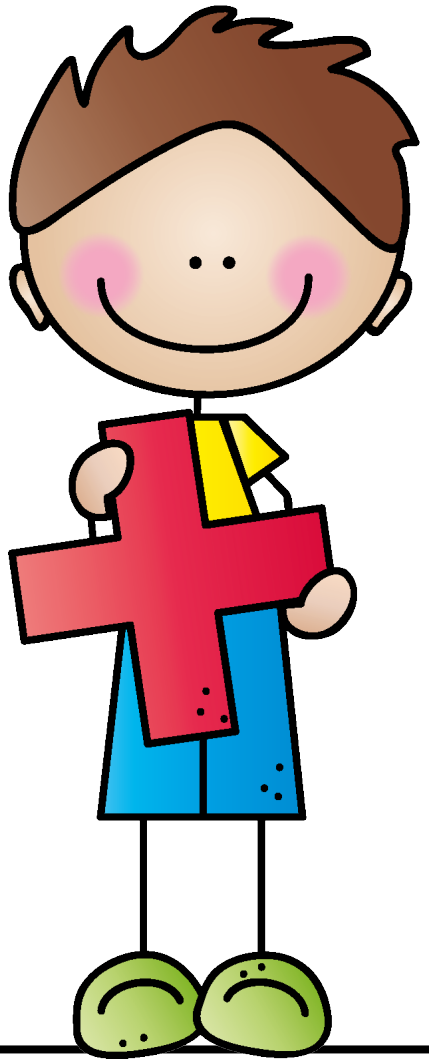

Want to play another game?

yes, please!

Number LINES

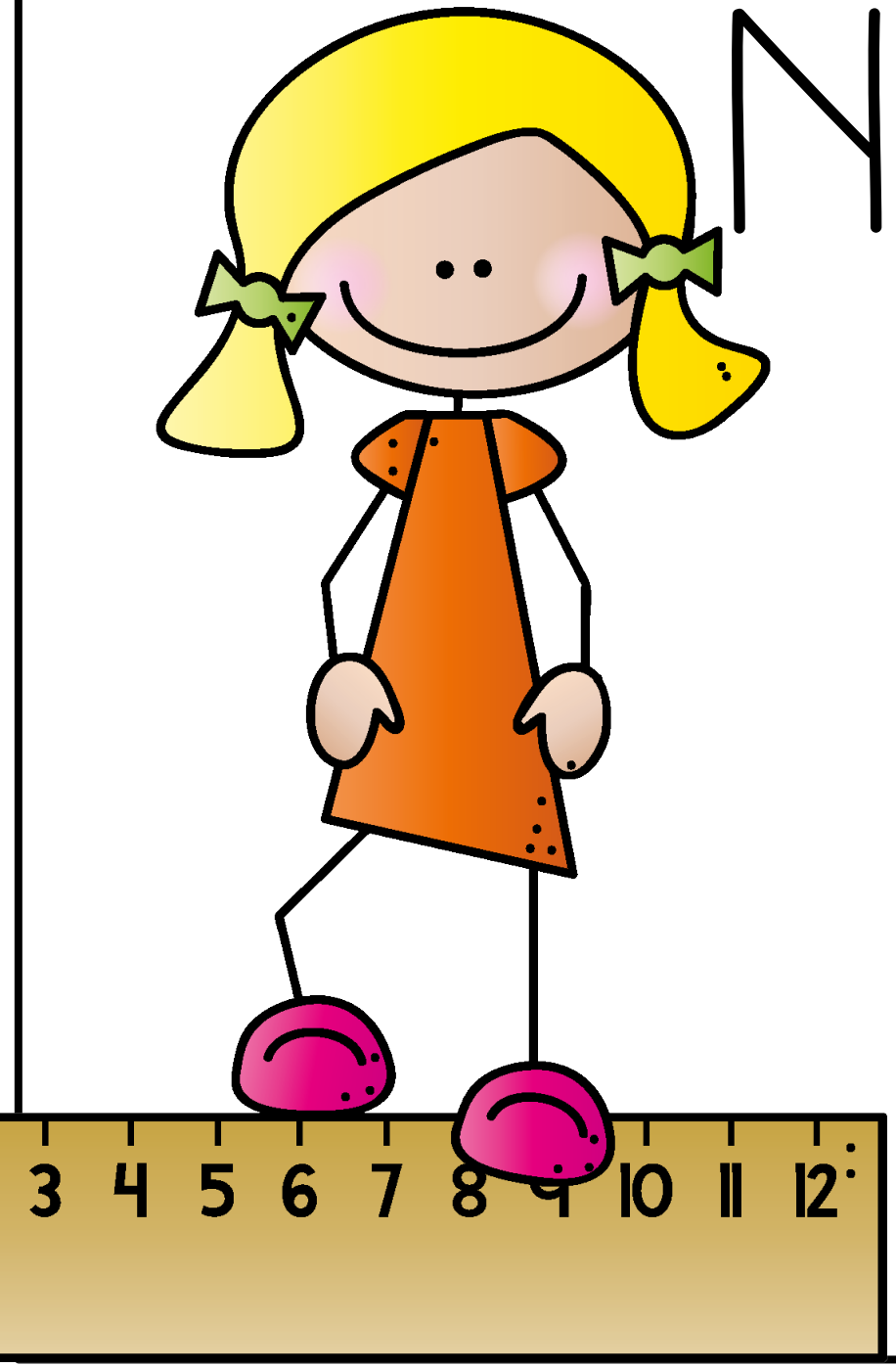

Ready to get started?

yes, please!

1

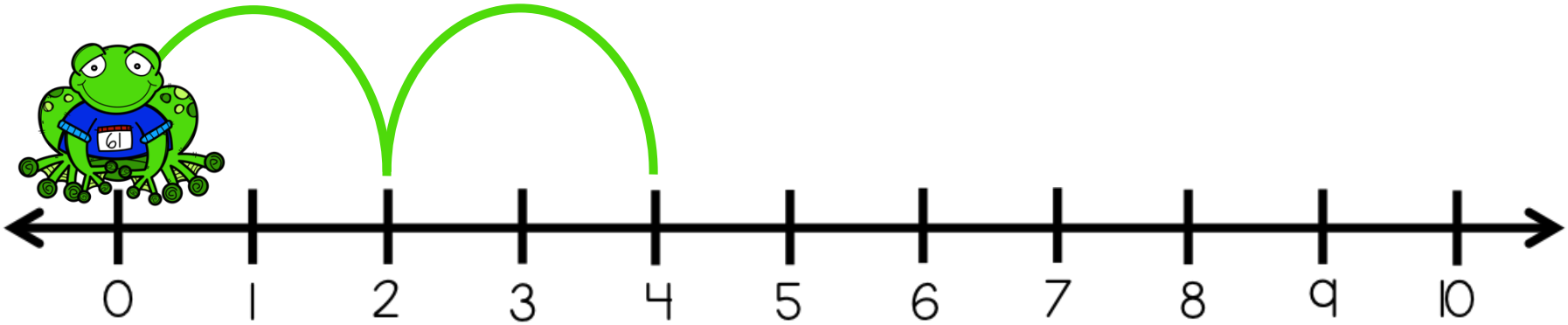

Choose the correct equation.

0+2=4

2+2=4

HOME

NEXT

1

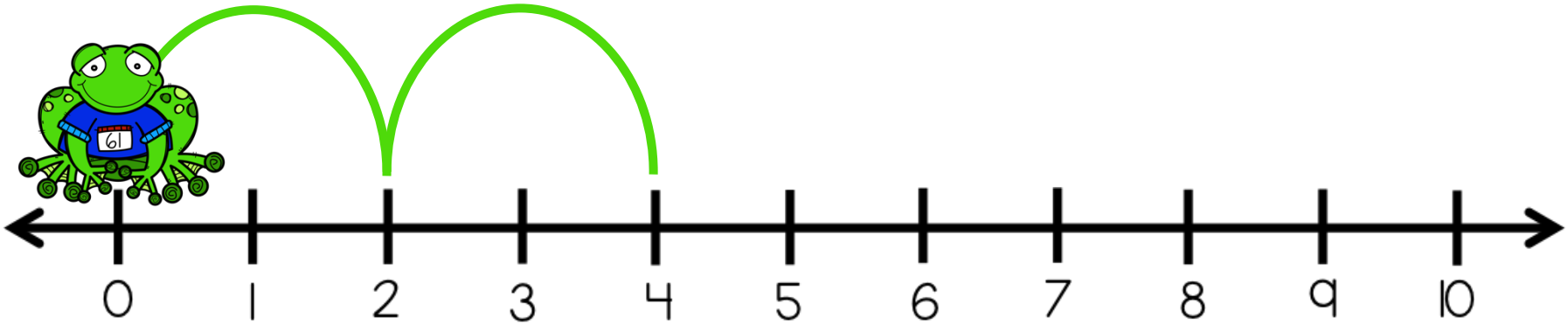

Choose the correct equation.

Oops! Try again

HOME

NEXT

1

YES! The equation is 2+2=4.

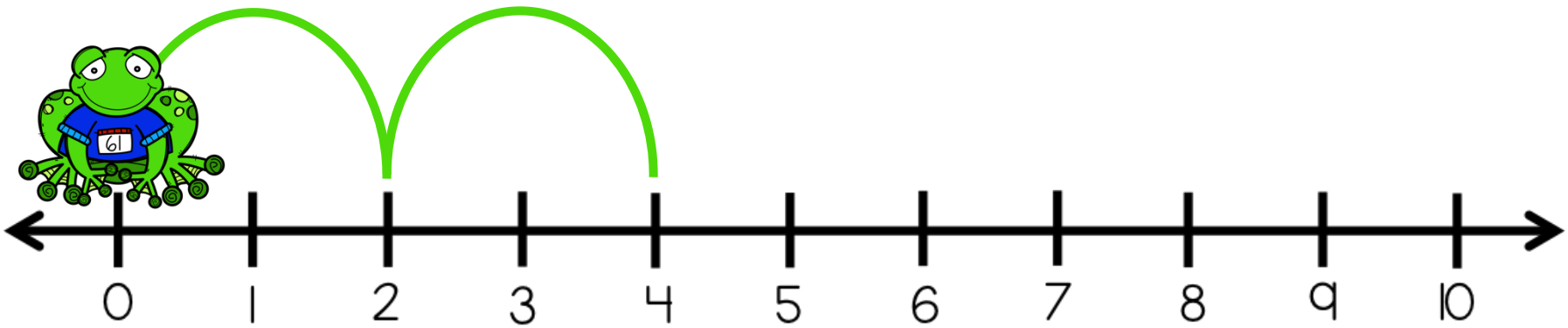

0+2=4

2+2=4

HOME

NEXT

2

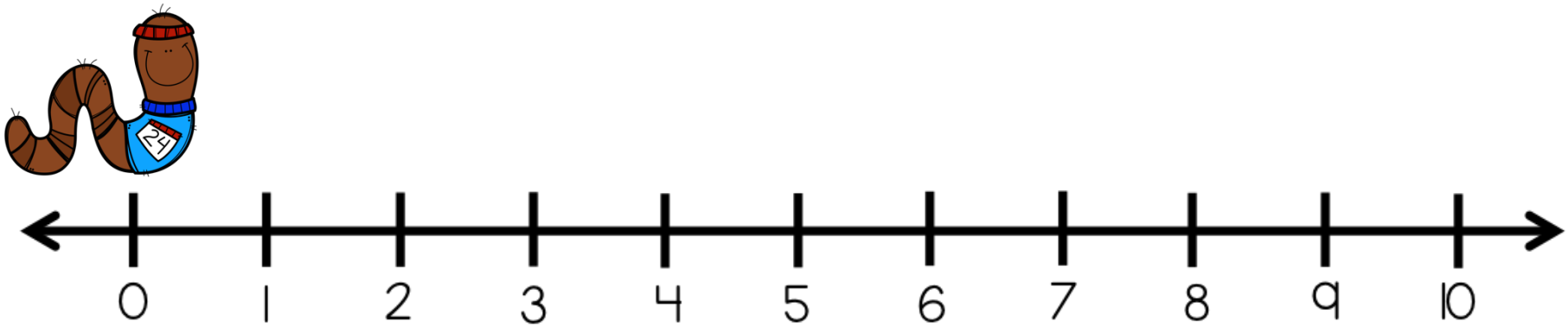

The worm wiggles 3 spaces and then 2 more. Which number does she land on?

4 5 6

HOME

NEXT

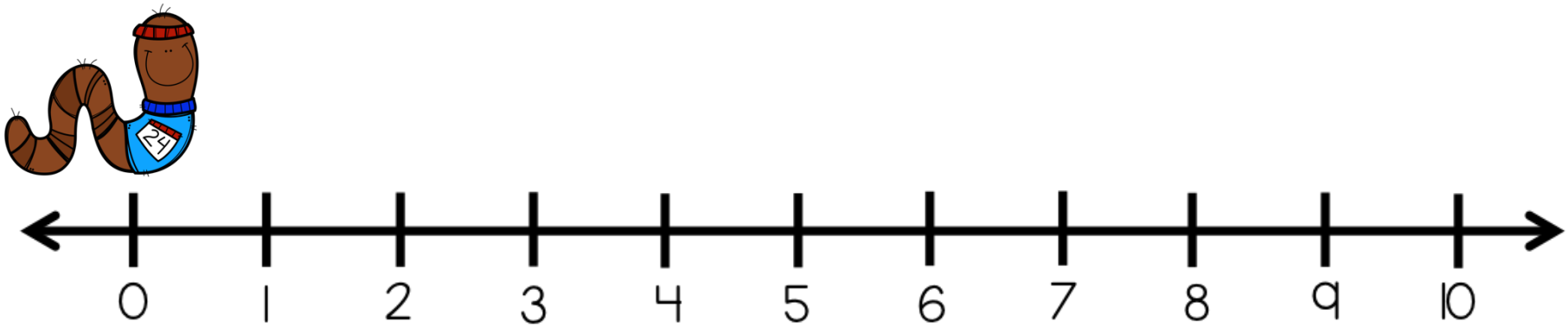

2

The worm wiggles 3 spaces and then 2 more. Which number does she land on?

Oops! Try again

HOME

NEXT

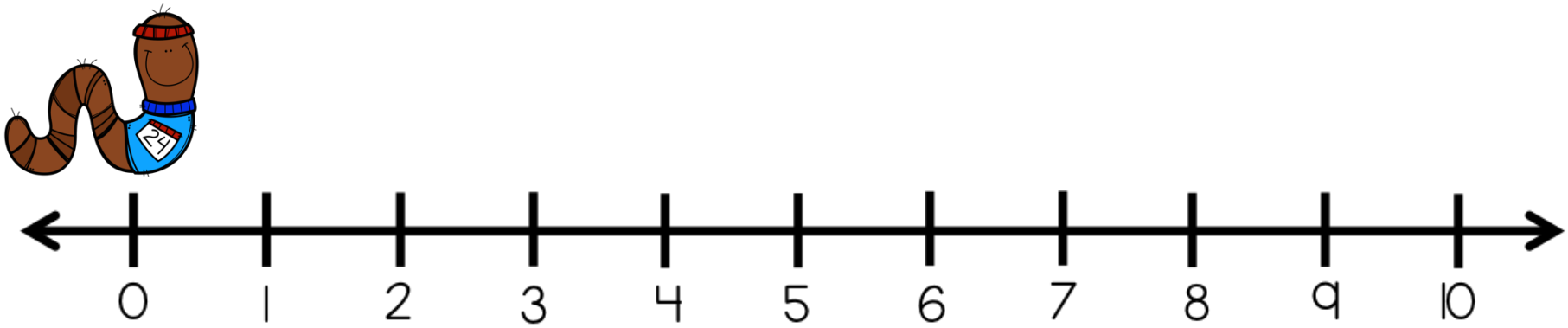

2

YES! The worm lands on 5.

4 5 6

HOME

NEXT

3

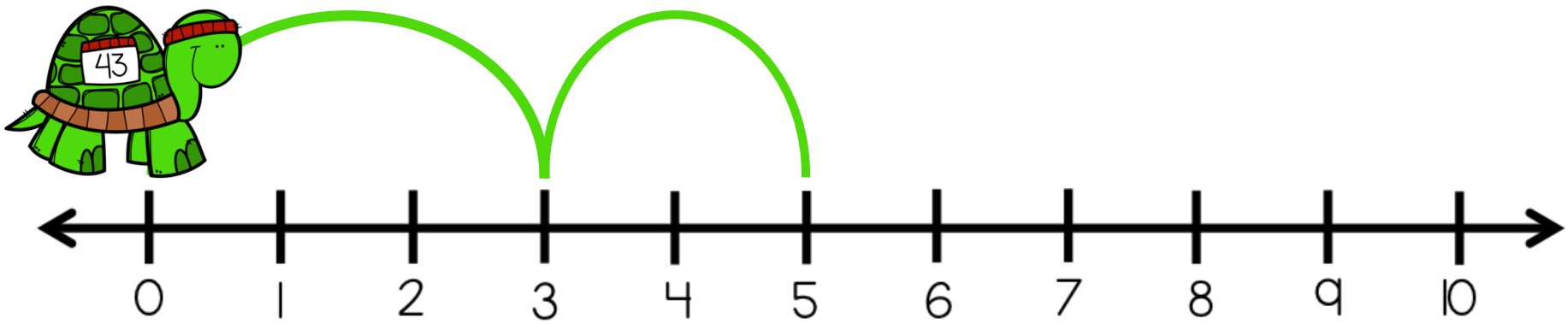

Choose the correct equation.

0+3=5

3+2=5

HOME

NEXT

3

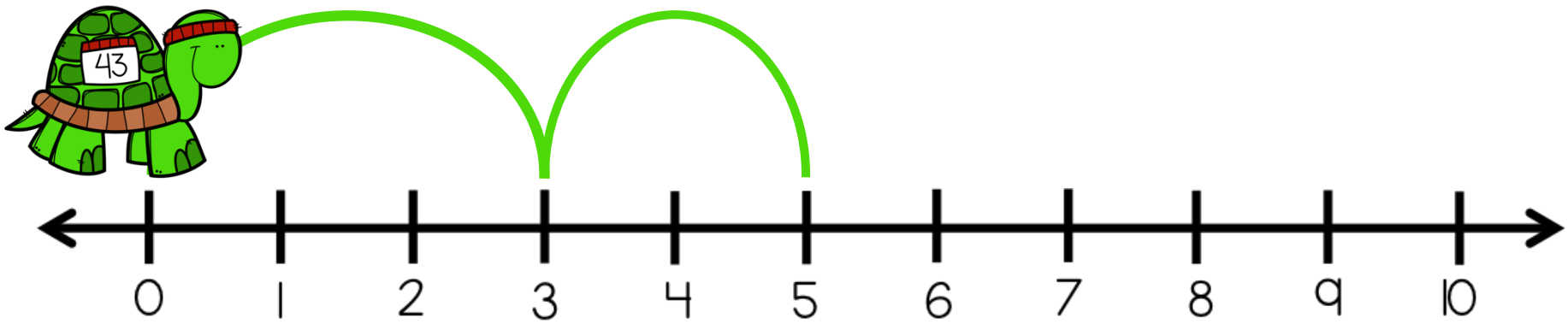

Choose the correct equation.

Oops! Try again

HOME

NEXT

3

YES! The equation is 3+2=5.

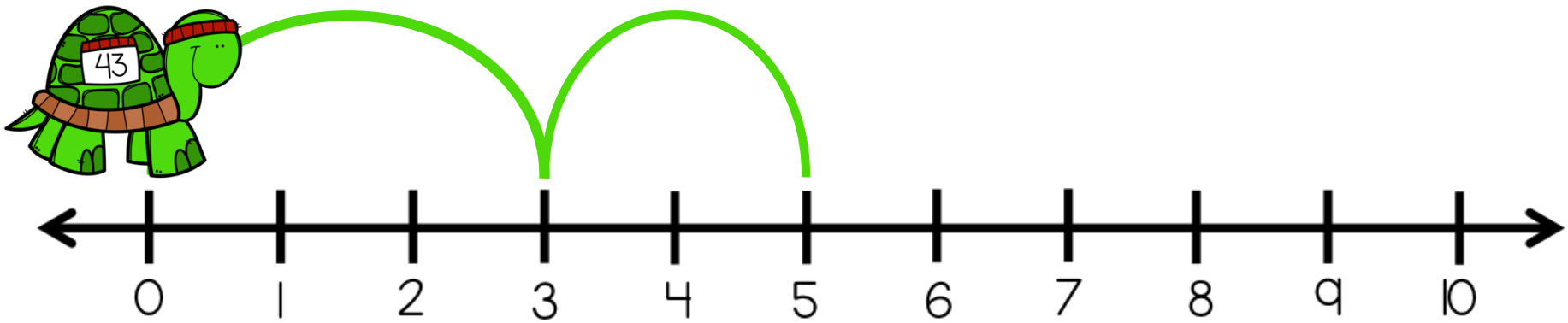

0+3=5

3+2=5

HOME

NEXT

4

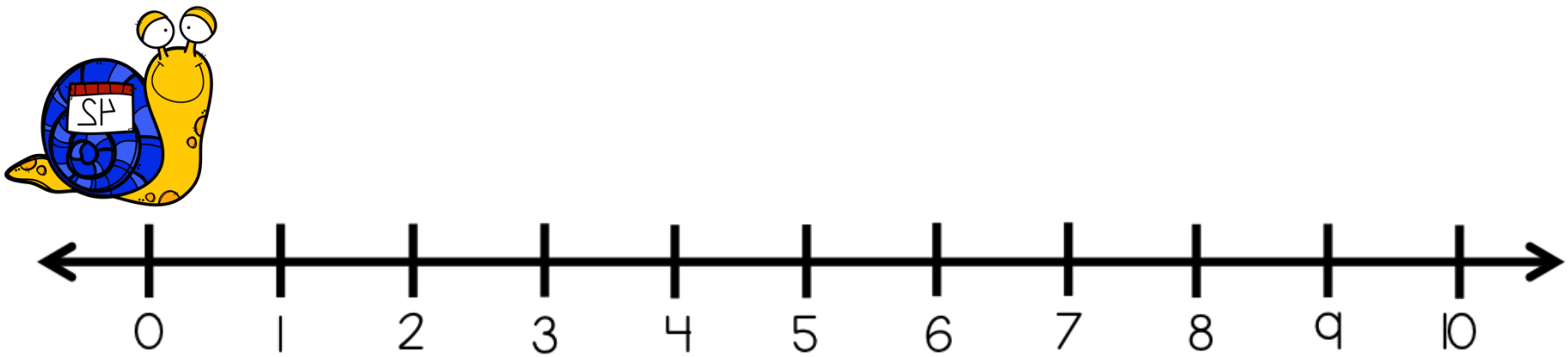

The snail slides 5 spaces and then 4 more. Which number does he land on?

7 9 8

HOME

NEXT

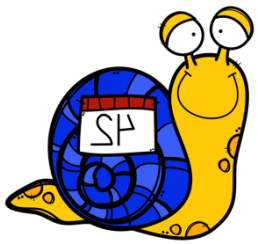

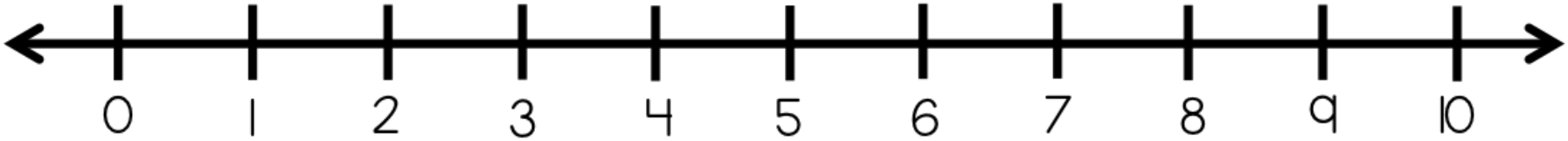

4

The snail slides 5 spaces and then 4 more. Which number does he land on?

Oops! Try again

HOME

NEXT

4

YES! The snail lands on 9.

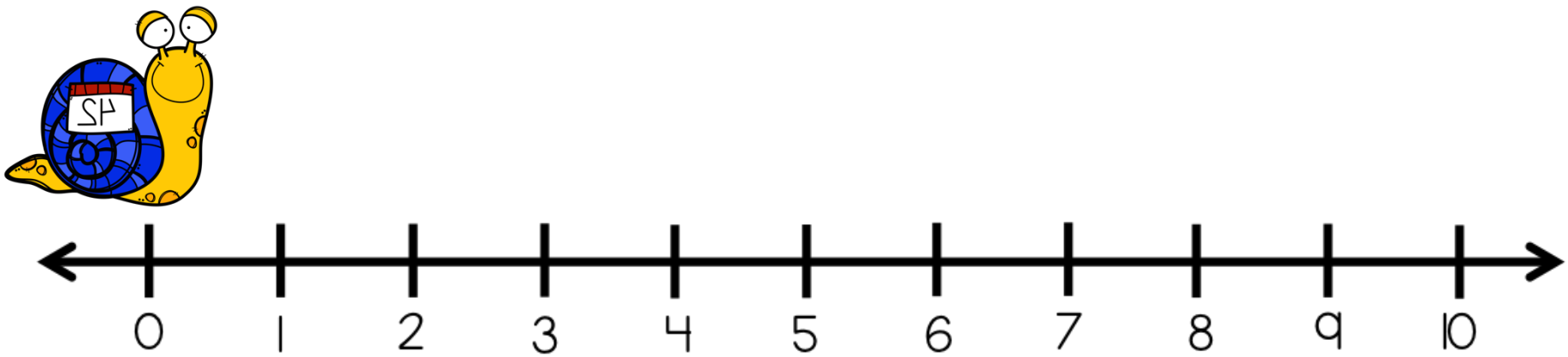

7 9 8

HOME

NEXT

5

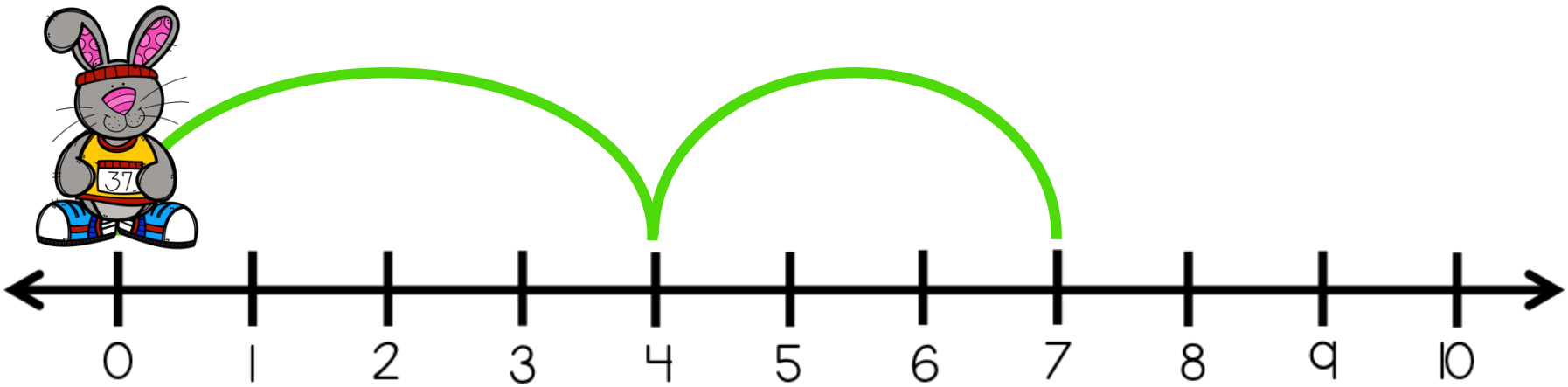

Choose the correct equation.

4+3=7

4+4=7

HOME

NEXT

5

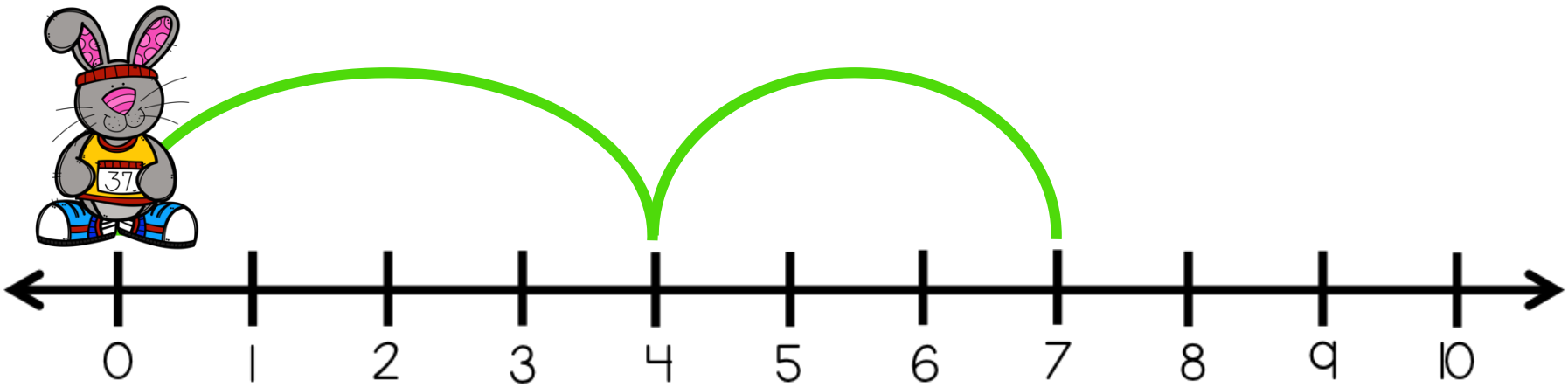

Choose the correct equation.

Oops! Try again

HOME

NEXT

5

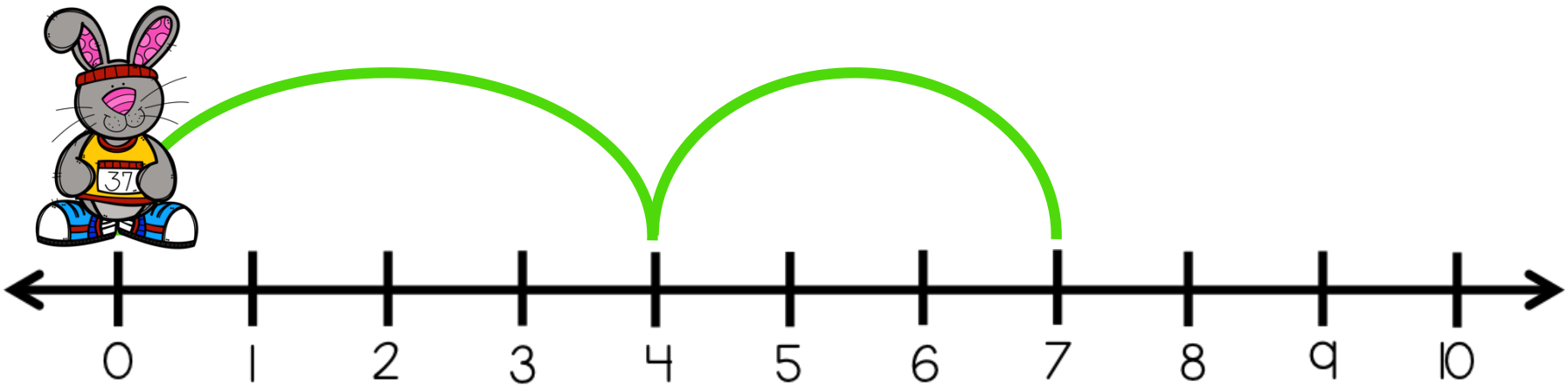

YES! The equation is 4+3=7.

4+3=7

4+4=7

HOME

NEXT

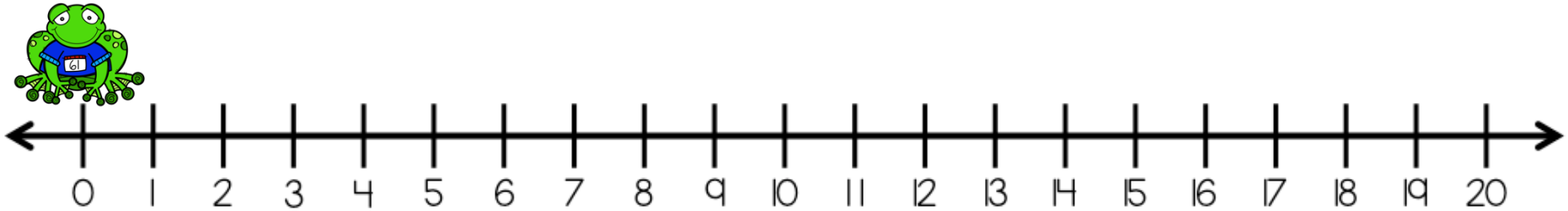

6

The frog jumps 10 spaces and then 6 more. Which number does she land on?

16 13 15

HOME NEXT

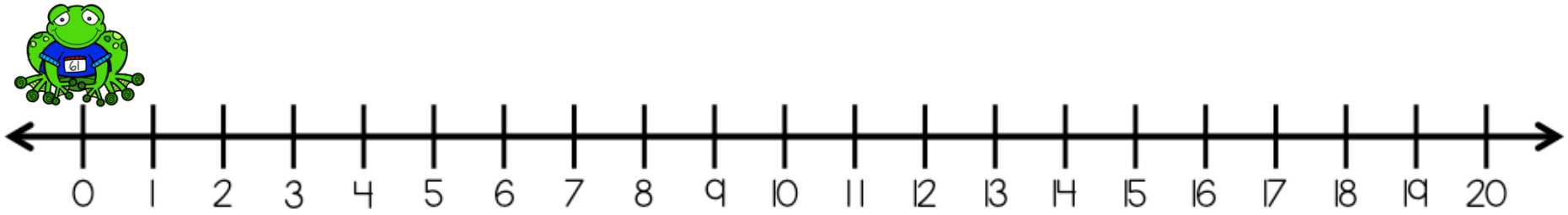

6

The frog jumps 10 spaces and then 6 more. Which number does she land on?

Oops! Try again

HOME

NEXT

6

YES! The frog lands on 16.

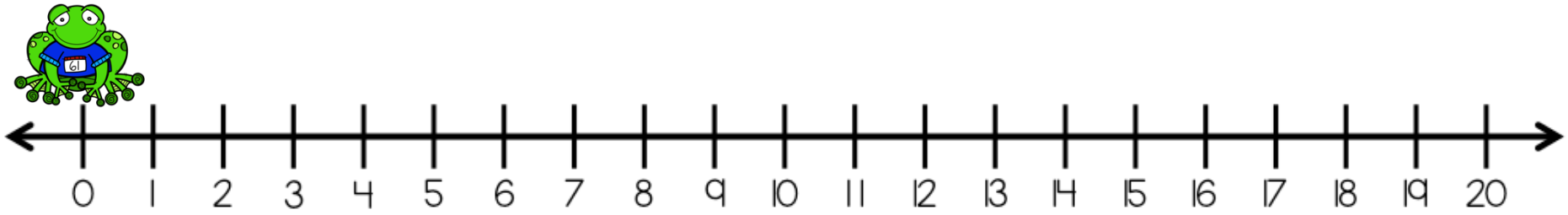

16 13 15

HOME

NEXT

7

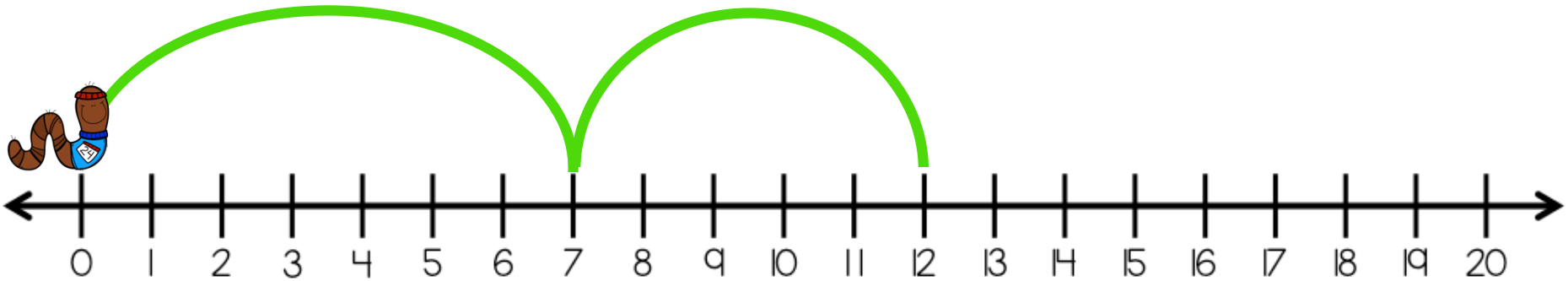

Choose the correct equation.

7+12=5

7+5=12

HOME

NEXT

7

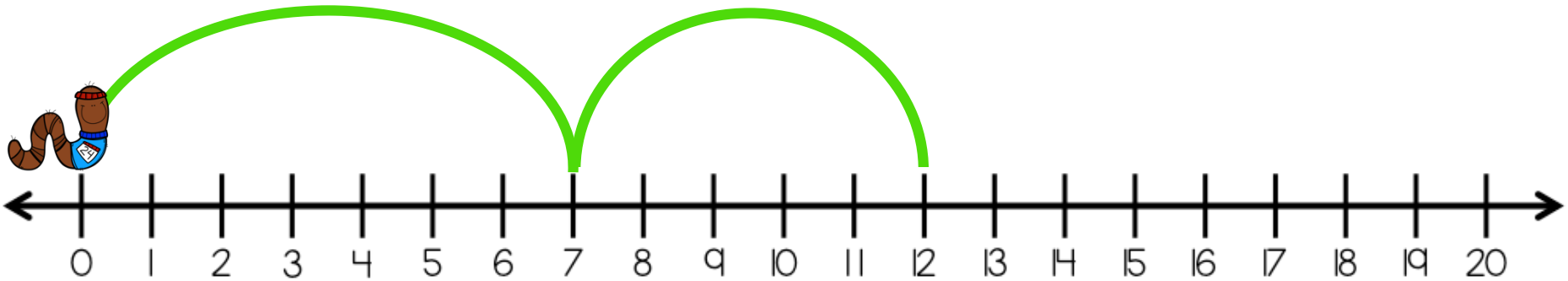

Choose the correct equation.

Oops! Try again

HOME

NEXT

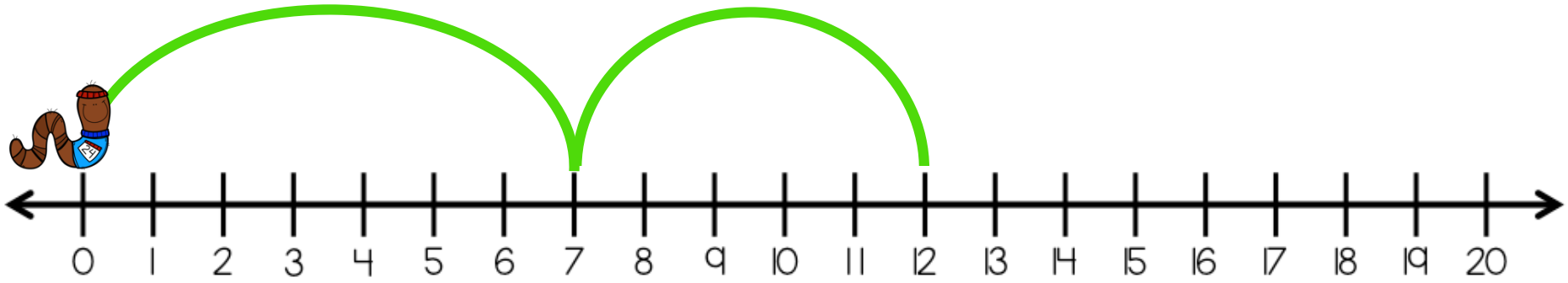

7

YES! The equation is 7+5=12.

7+12=5

7+5=12

HOME

NEXT

8

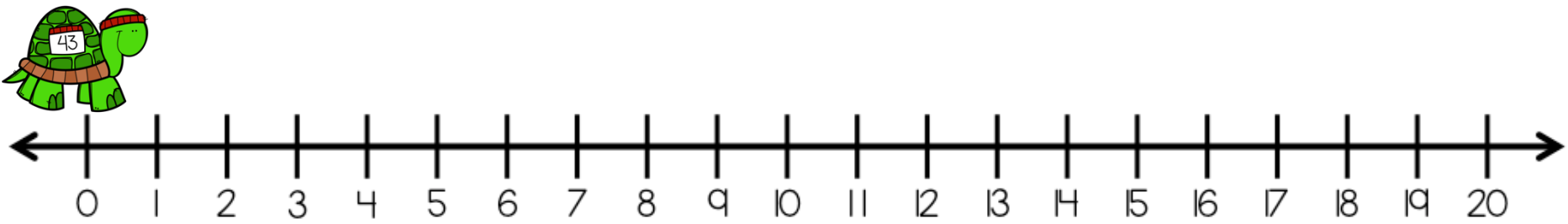

The turtle moves 12 spaces and then 5 more. Which number does he land on?

14 17 20

HOME NEXT

8

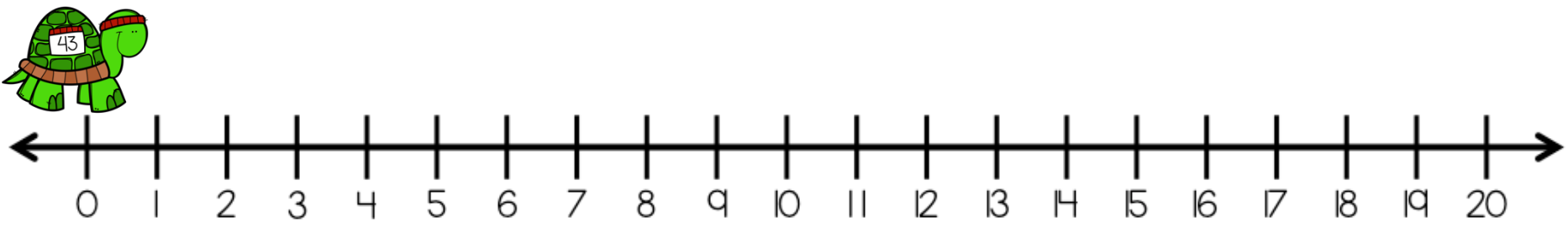

The turtle moves 12 spaces and then 5 more. Which number does he land on?

Oops! Try again

HOME

NEXT

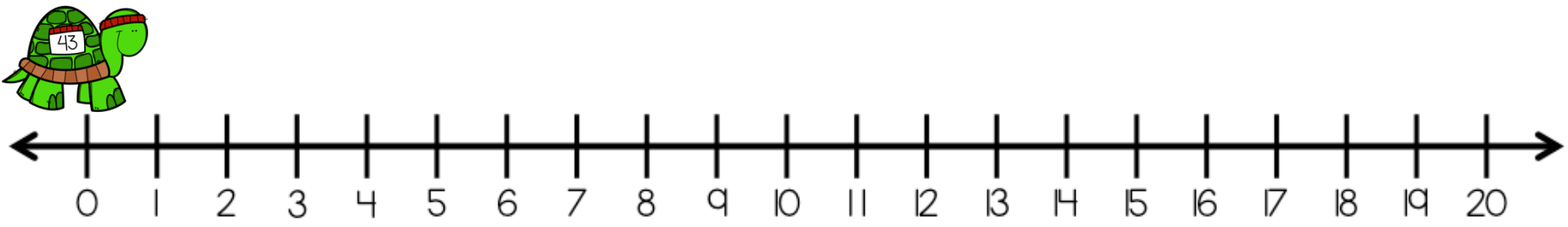

8

YES! The turtle lands on 17.

14 17 20

HOME

NEXT

q

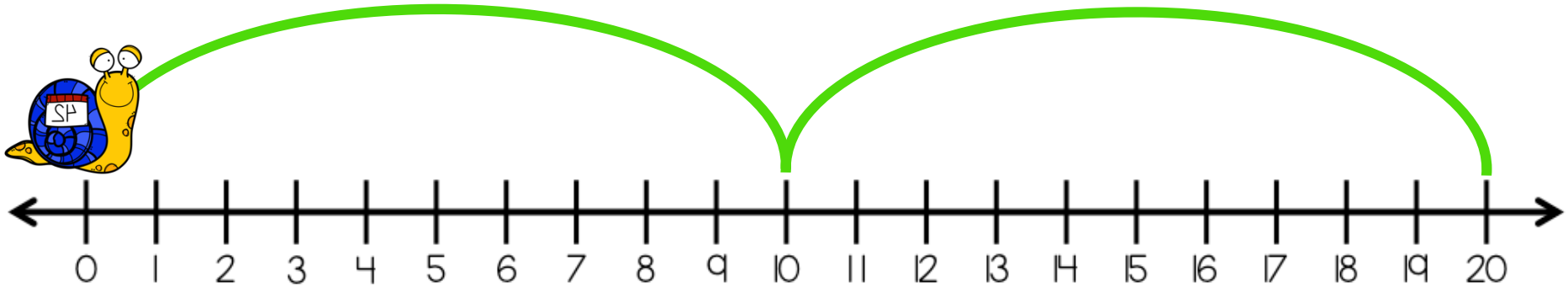

Choose the correct equation.

10+10=20

10+20=20

HOME

NEXT

Choose the correct equation.

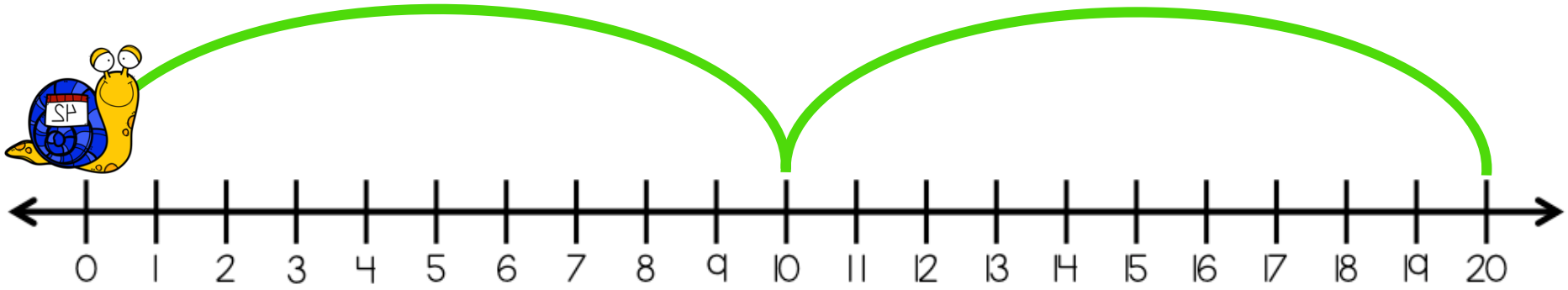

Oops! Try again

HOME

NEXT

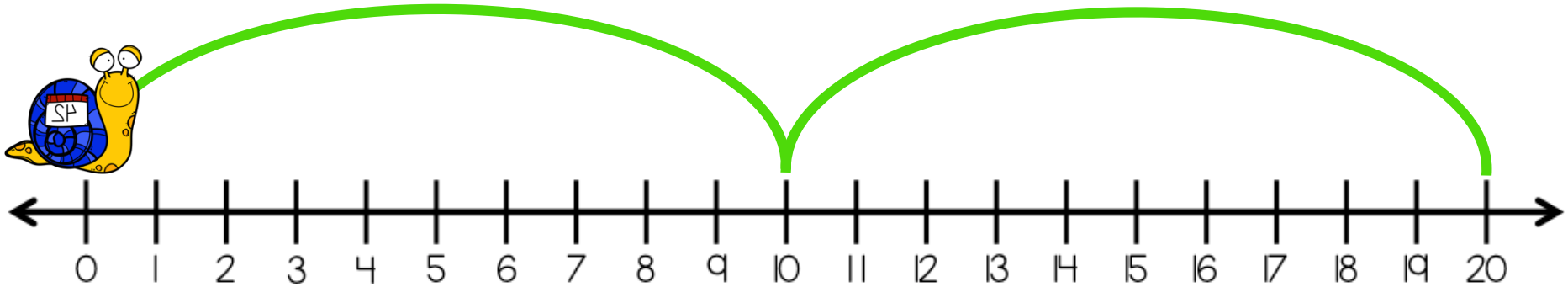

9

YES! The equation is 10+10=20.

10+10=20

10+20=20

HOME

NEXT

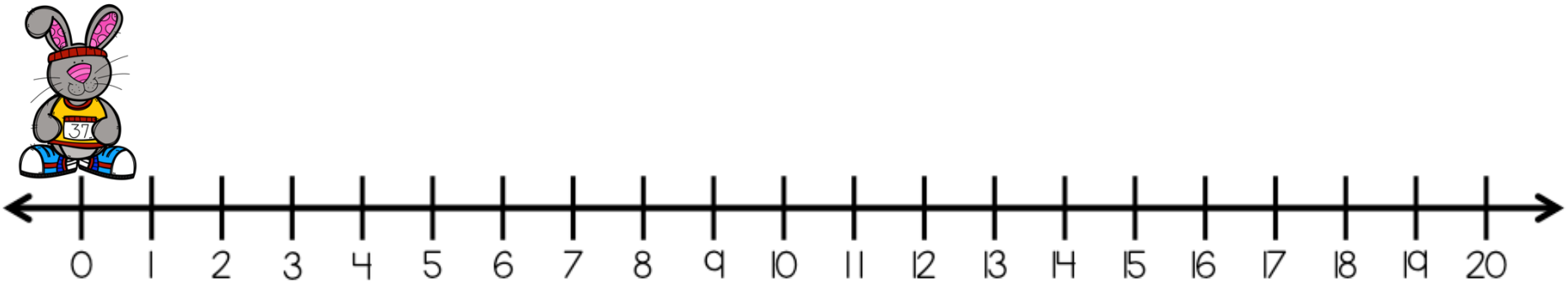

10

The bunny hops 12 spaces and then 1 more. Which number does she land on?

12 13 16

HOME

NEXT

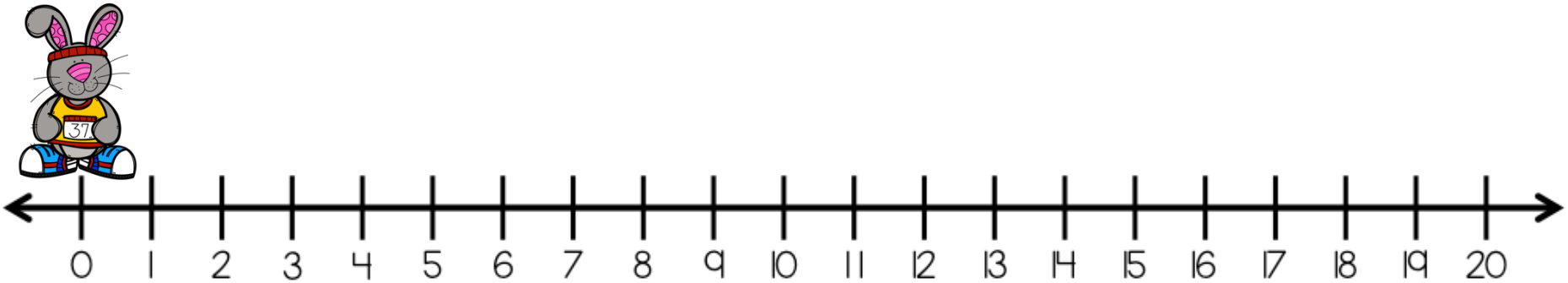

10

The bunny hops 12 spaces and then 1 more. Which number does she land on?

Oops! Try again

HOME

NEXT

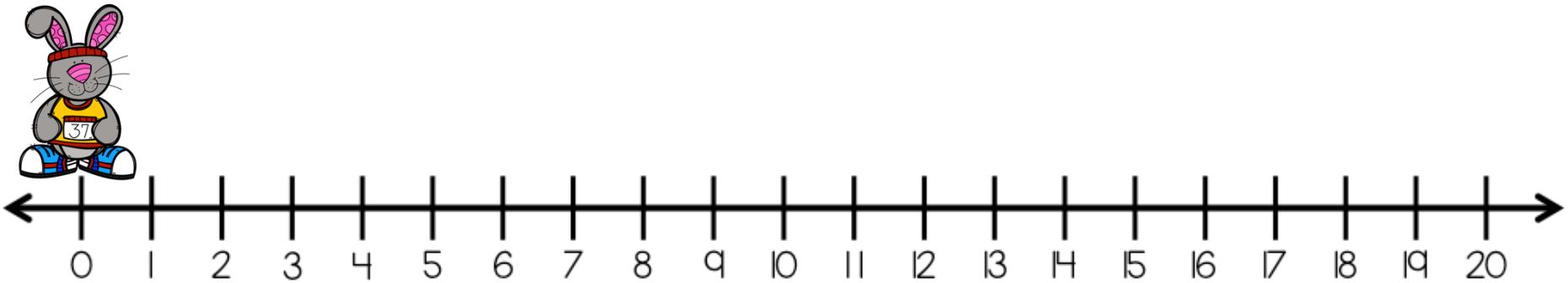

10

YES! The bunny lands on 13.

12 13 16

HOME

NEXT

YOU DID IT!

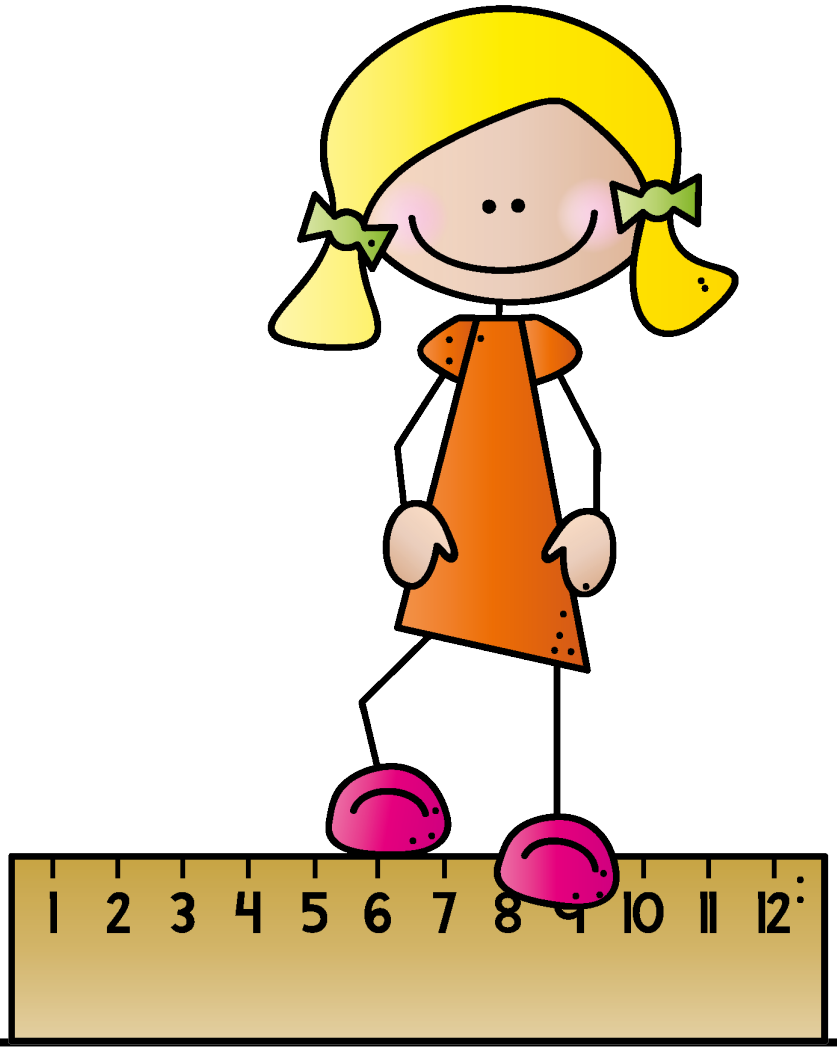

want to play another game?

yes, please!

Word PROBLEMS

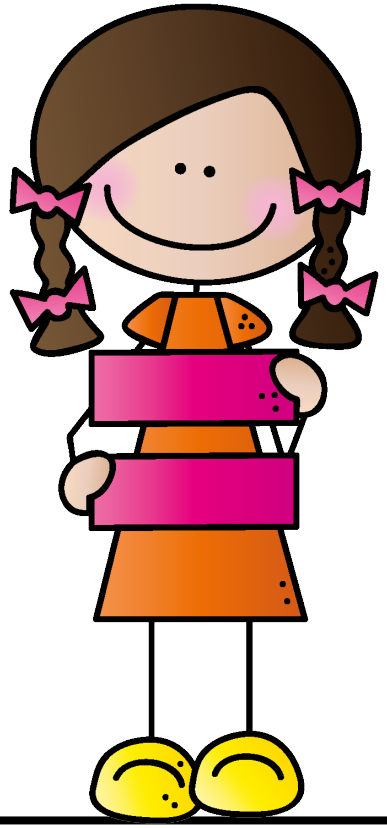

Which game would you like to play?

Picture help	No pictures

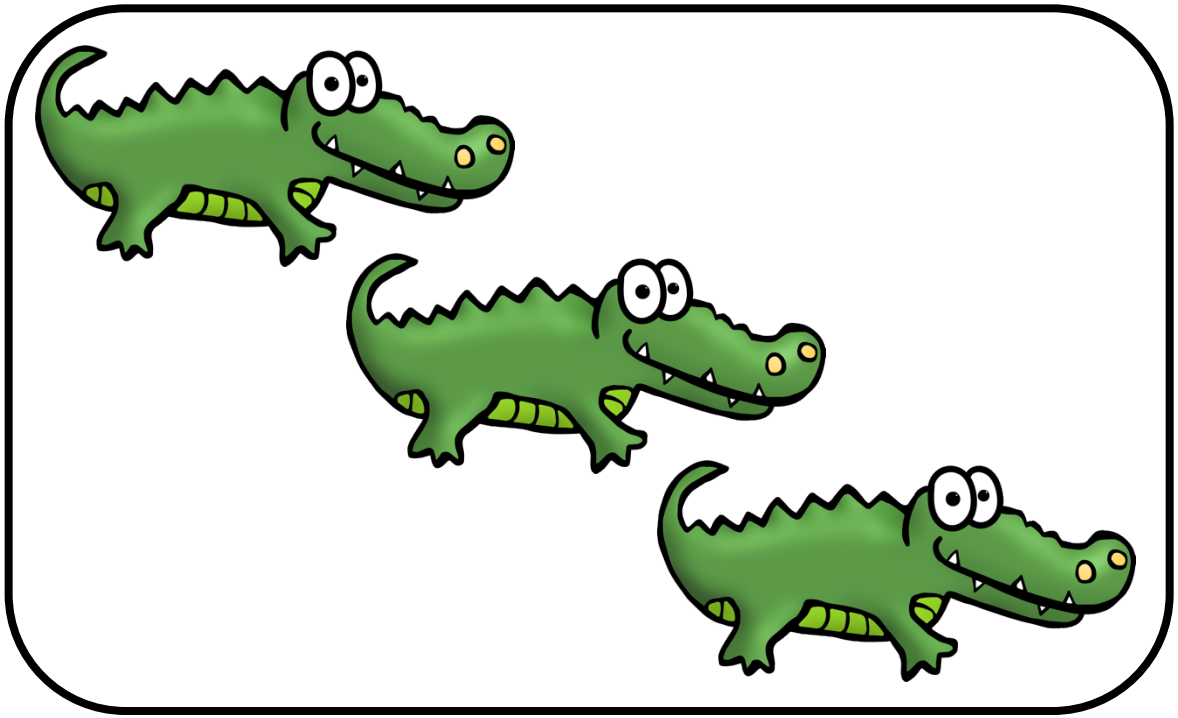

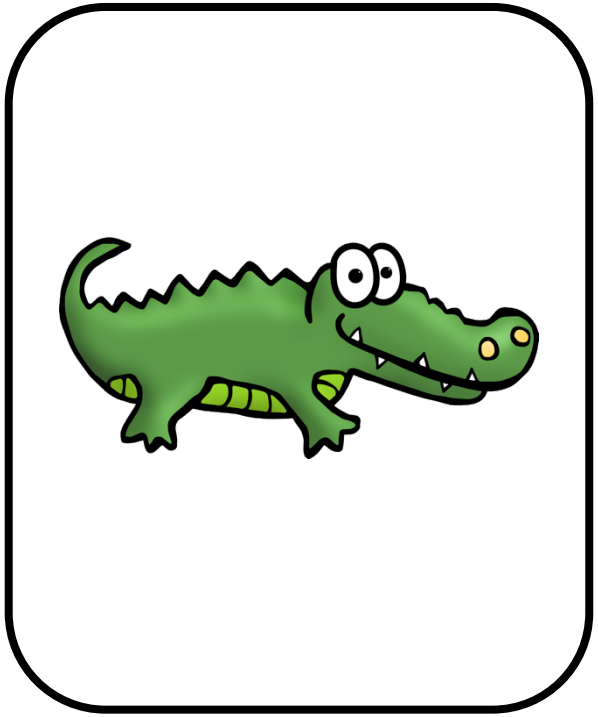

1

Pat had 3 baby alligators. Her brother gave her 1 more. How many did she have in all?

2 4 1

HOME

NEXT

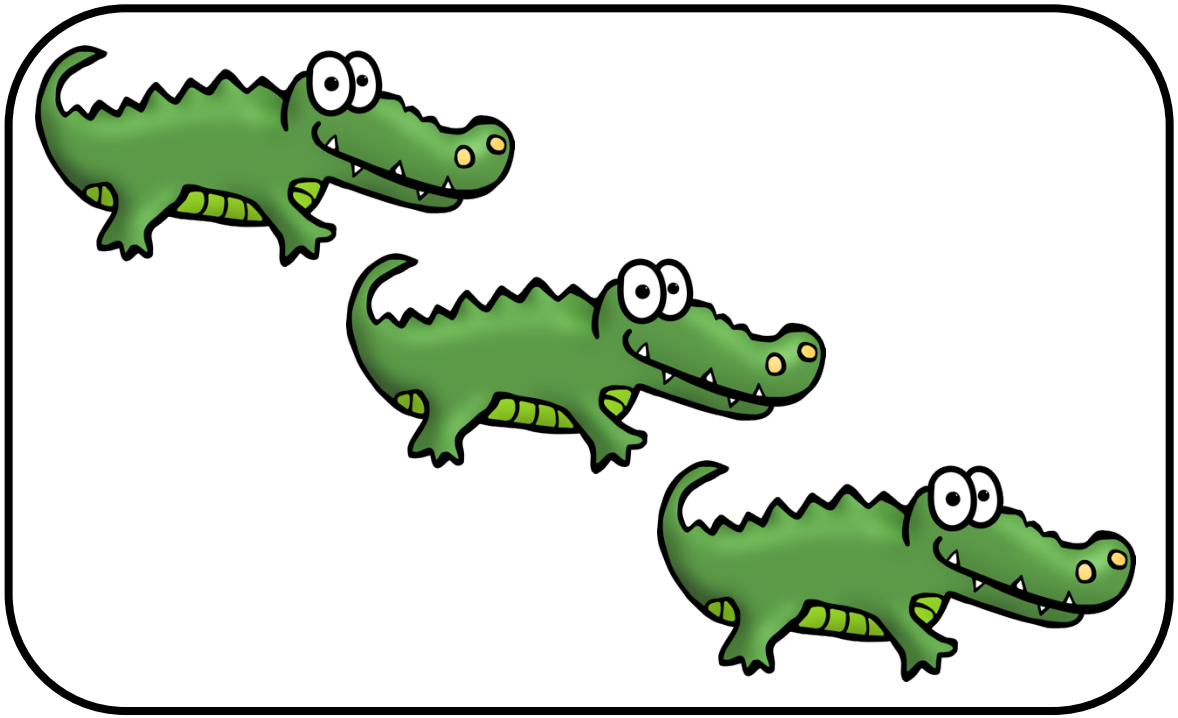

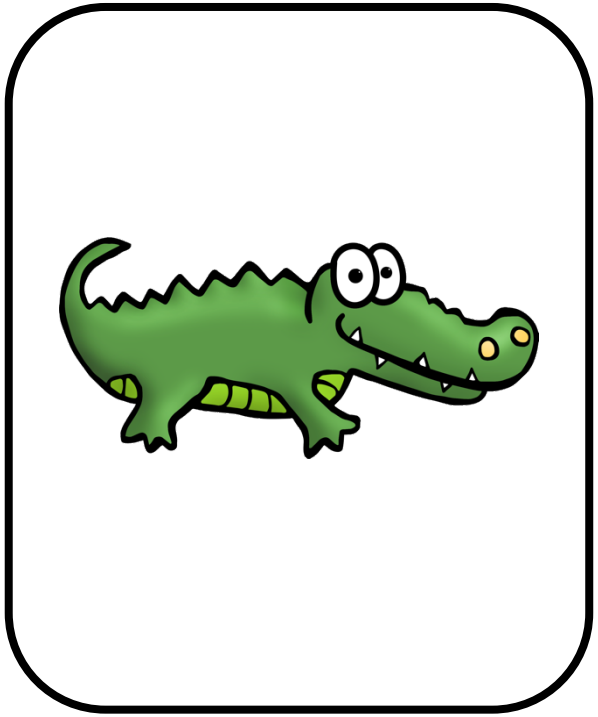

1

Pat had 3 baby alligators. Her brother gave her 1 more. How many did she have in all?

Oops! Try again

HOME

NEXT

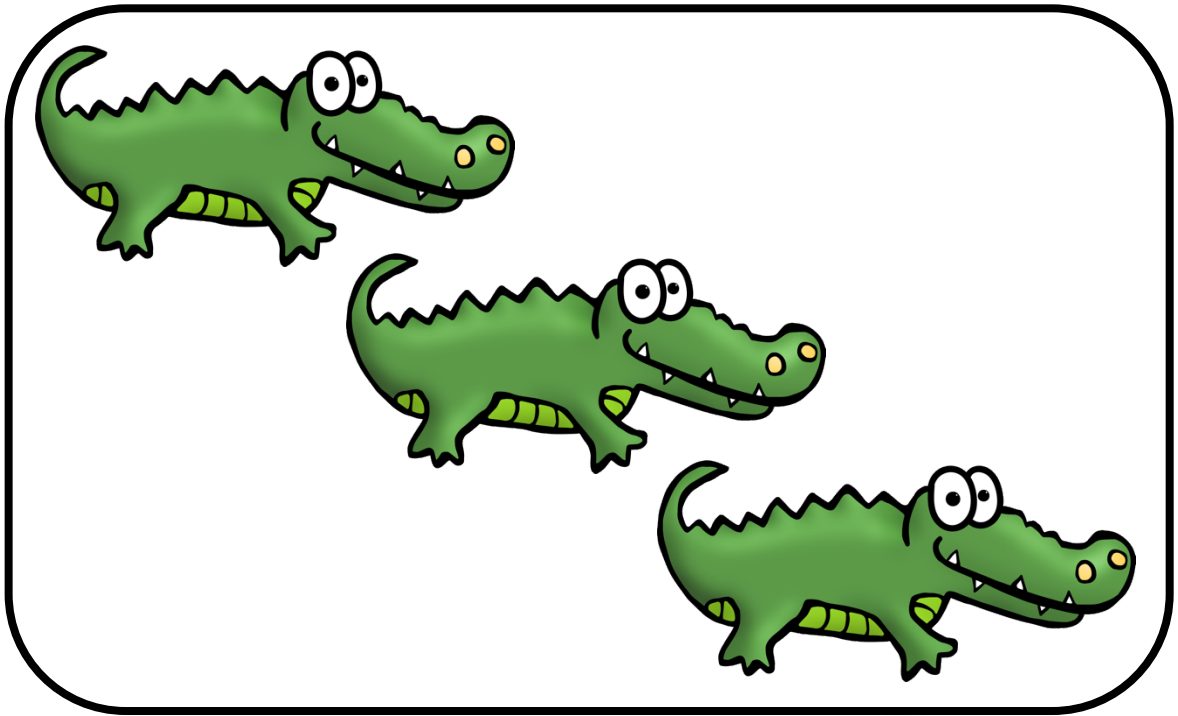

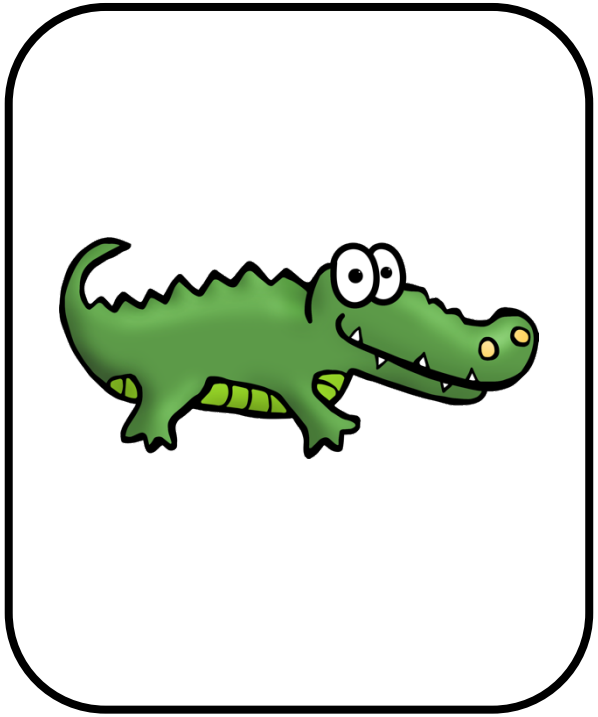

1

YES! She had 4 alligators in all.

2 4 1

HOME

NEXT

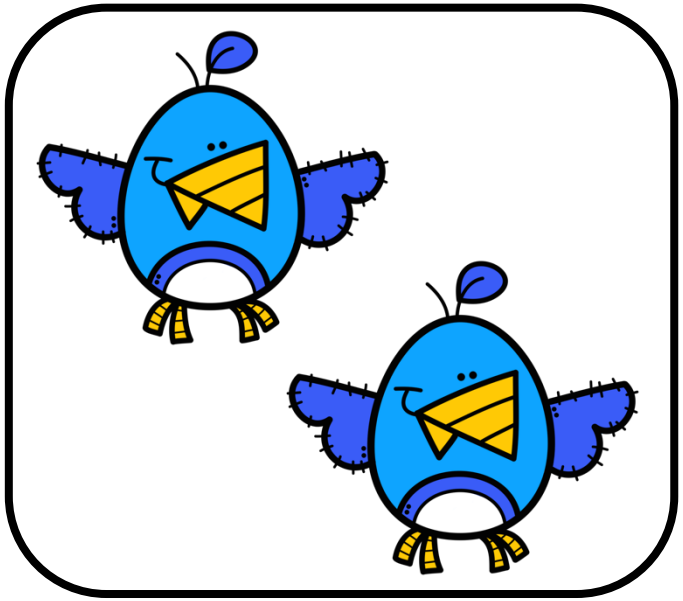

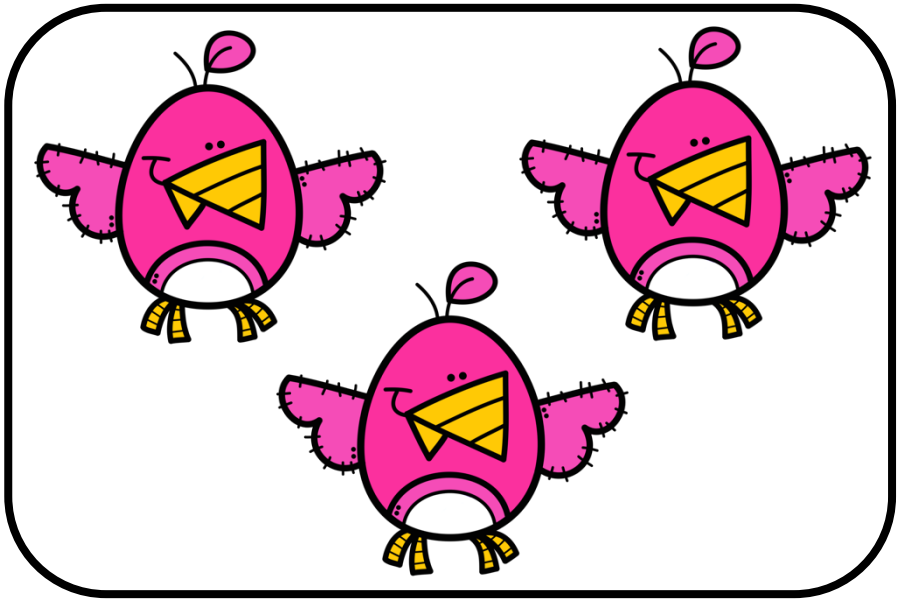

2

Julia saw 2 birds sitting on a branch. The next day, there were 3 more birds. How many birds did she see in all?

3 4 5

HOME

NEXT

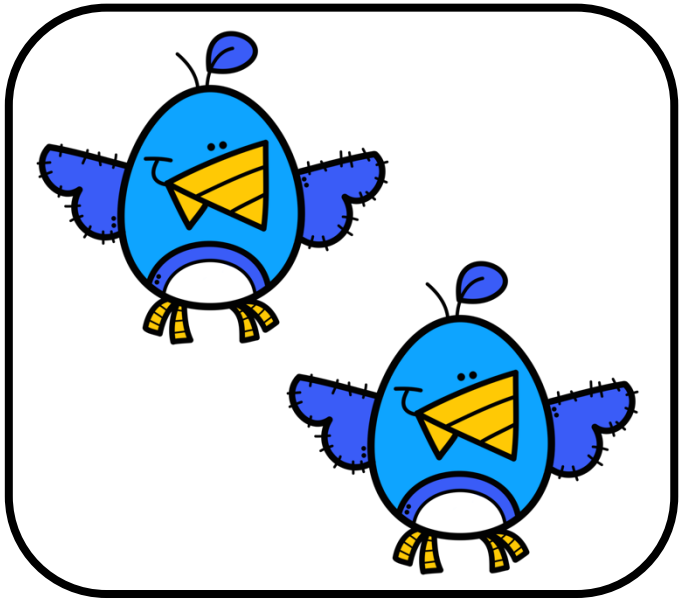

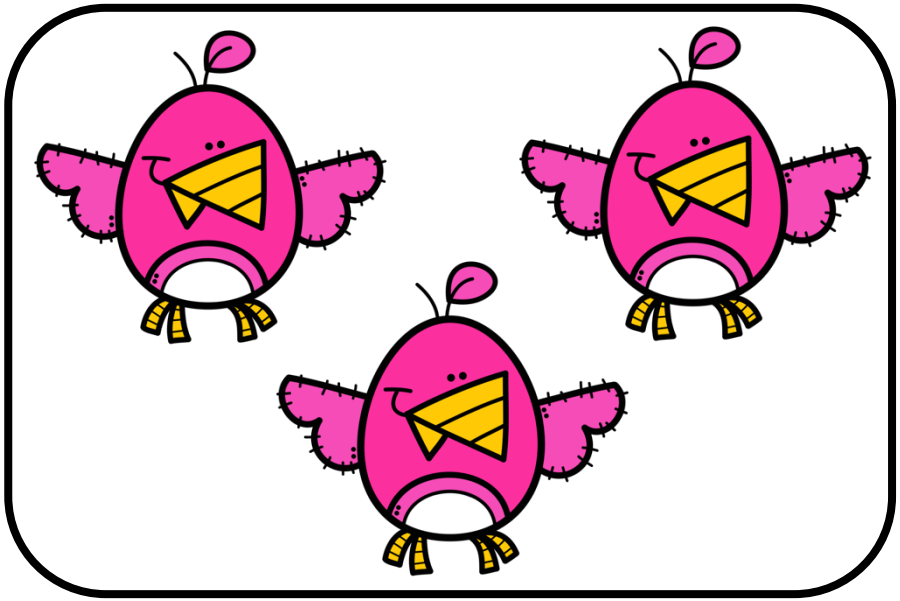

2

Julia saw 2 birds sitting on a branch. The next day, there were 3 more birds. How many birds did she see in all?

Oops! Try again

HOME

NEXT

2

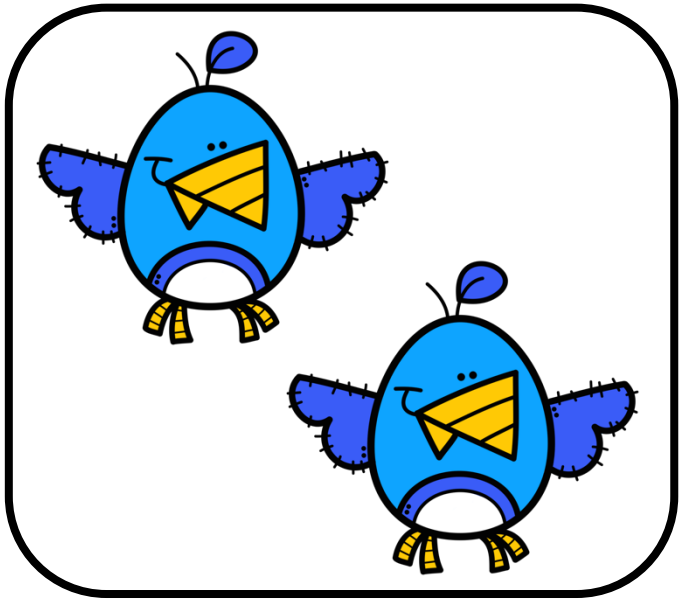

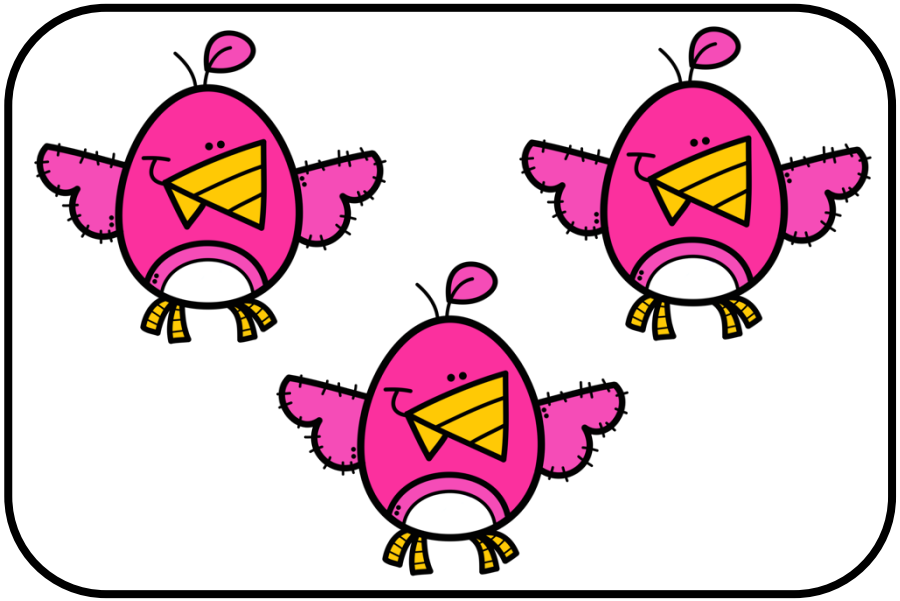

YES! She saw 5 birds in all.

3 4 5

HOME

NEXT

3

There were 6 monkeys jumping in the pool. Their 3 friends came, too. How many monkeys were there in the pool?

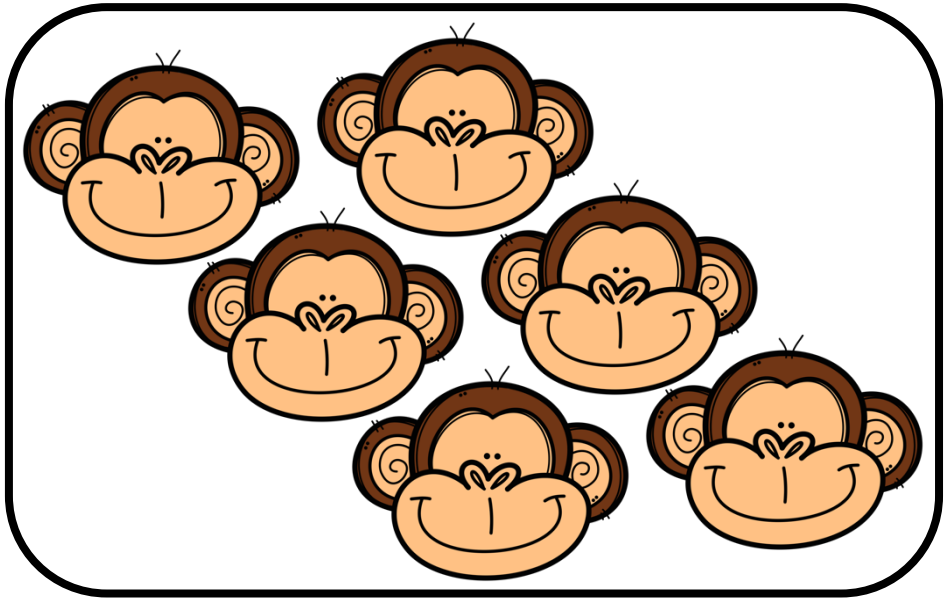

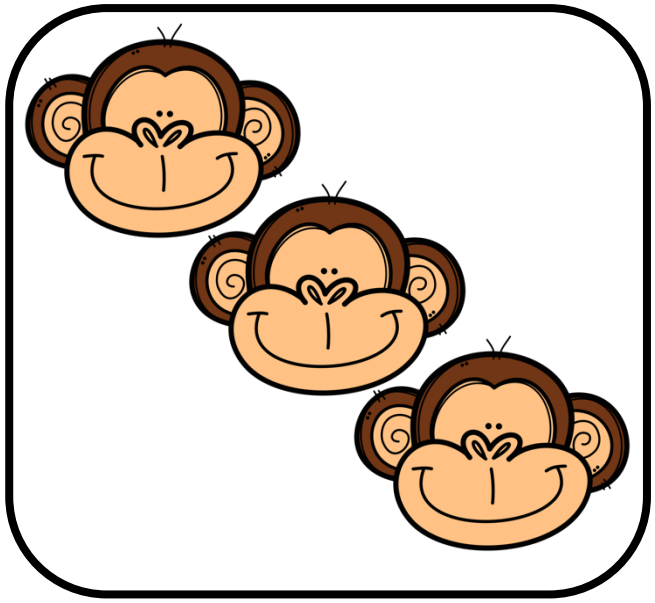

9

5

10

HOME

NEXT

3

There were 6 monkeys jumping in the pool. Their 3 friends came, too. How many monkeys were there in the pool?

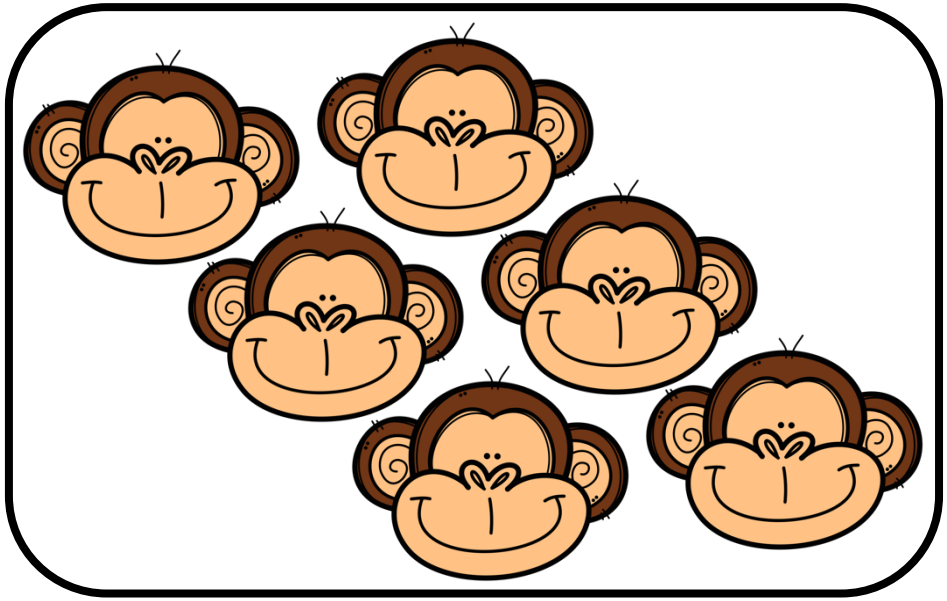

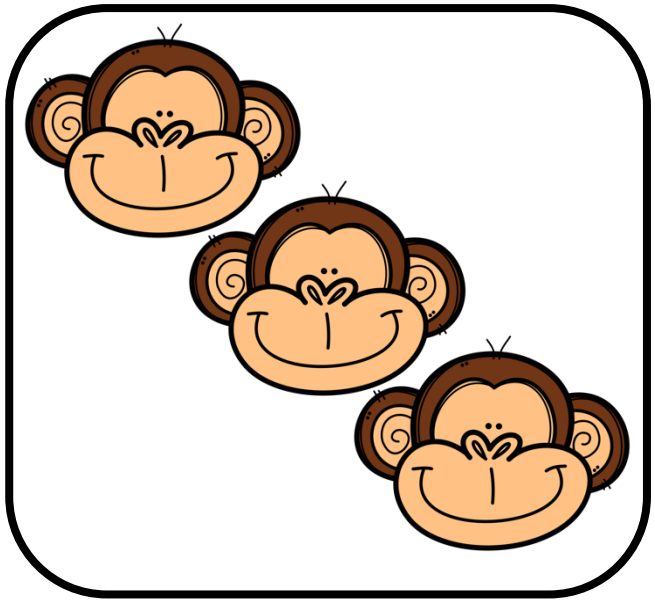

Oops! Try again

HOME

NEXT

3

YES! There were 9 monkeys in all.

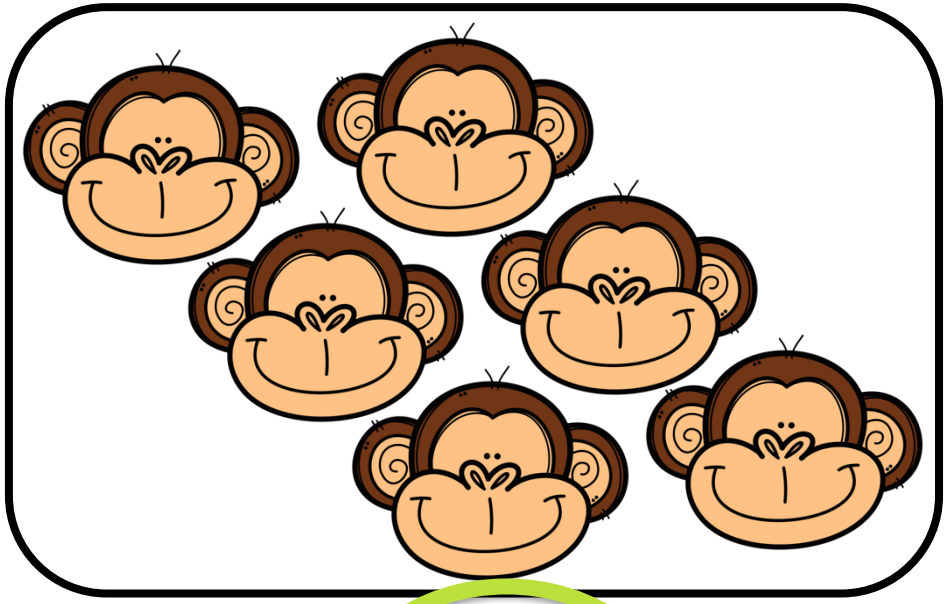

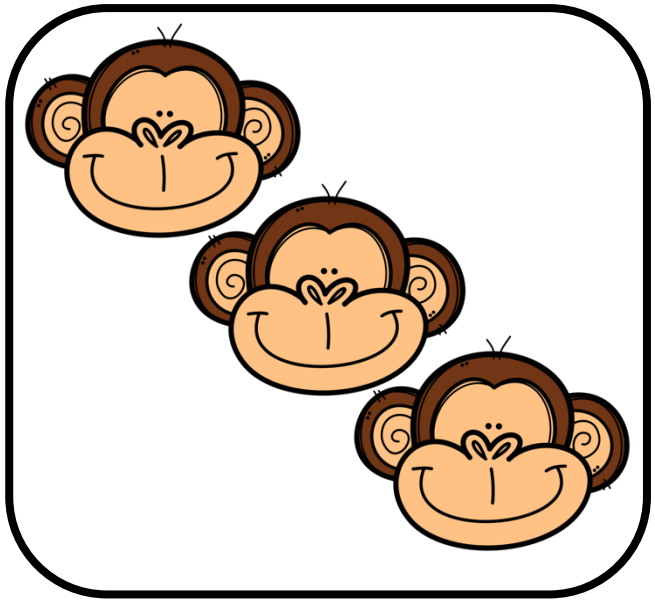

9

5

10

HOME

NEXT

4

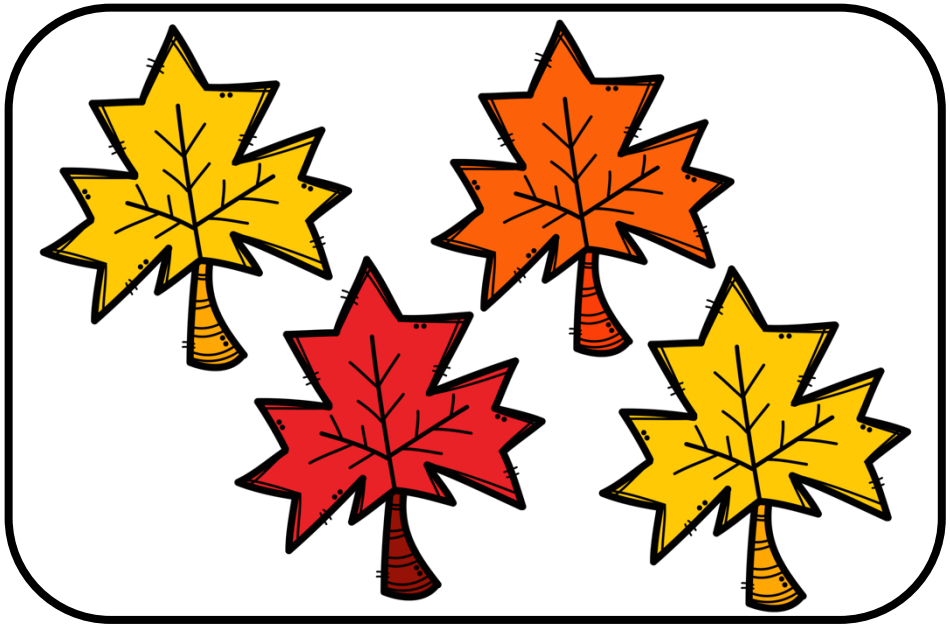

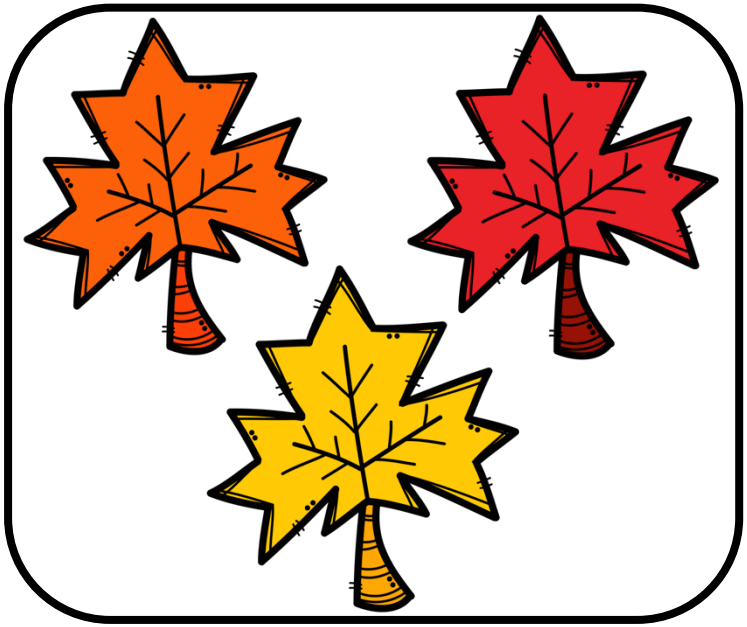

Harry picked up 4 leaves from the ground. His brother picked up 3 more. How many leaves did they pick up in all?

8

4

7

HOME

NEXT

4

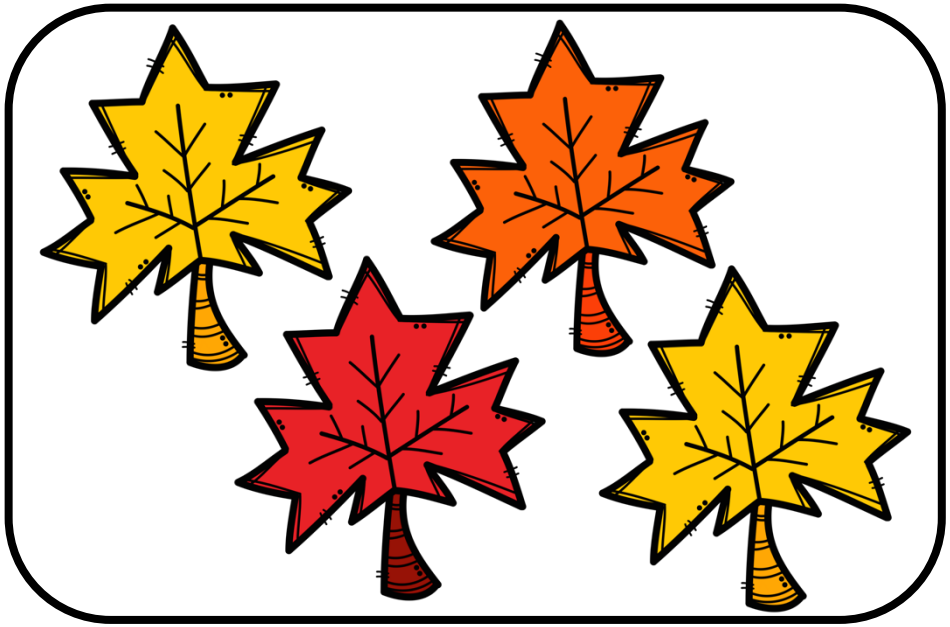

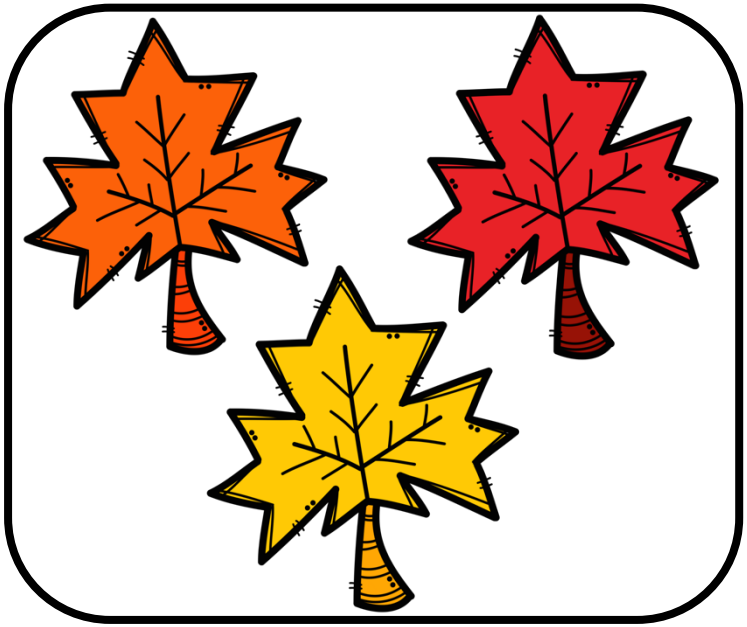

Harry picked up 4 leaves from the ground. His brother picked up 3 more. How many leaves did they pick up in all?

Oops! Try again

HOME

NEXT

4

YES! They picked up 7 leaves in all.

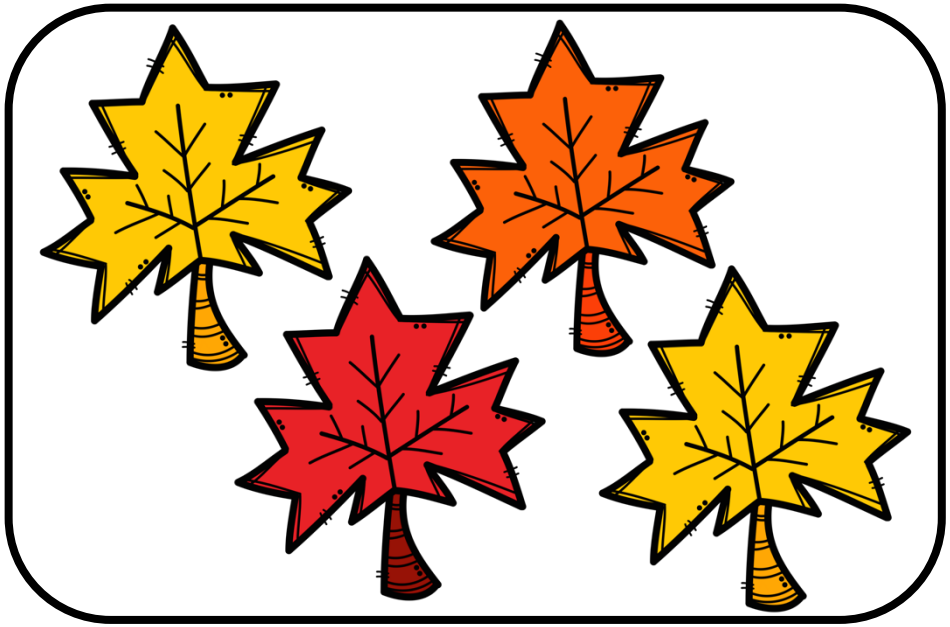

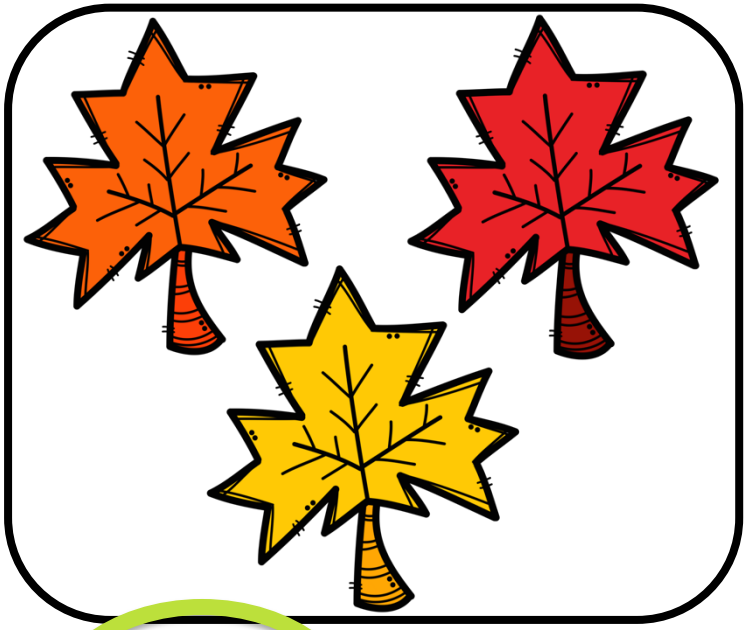

8

4

7

HOME

NEXT

5

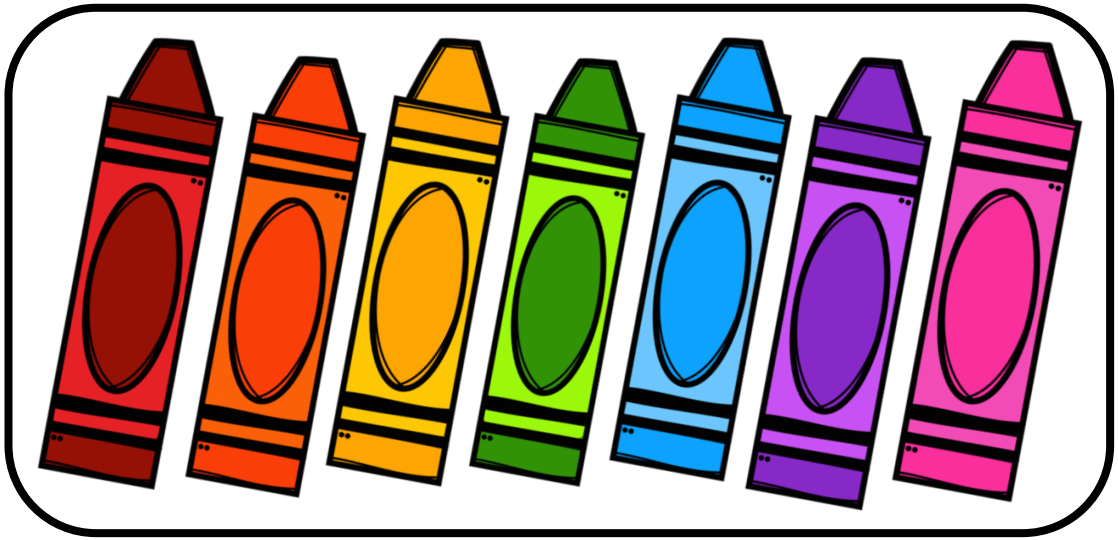

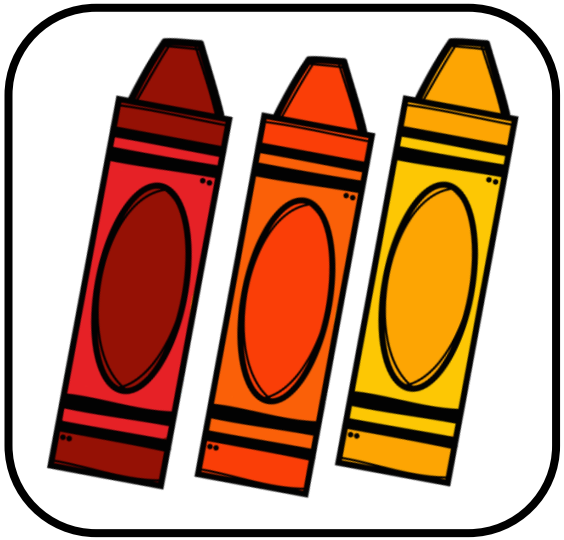

I have 7 crayons in my pencil case. You have 3 crayons in your desk. How many crayons do we have in all?

10

12

13

HOME

NEXT

5

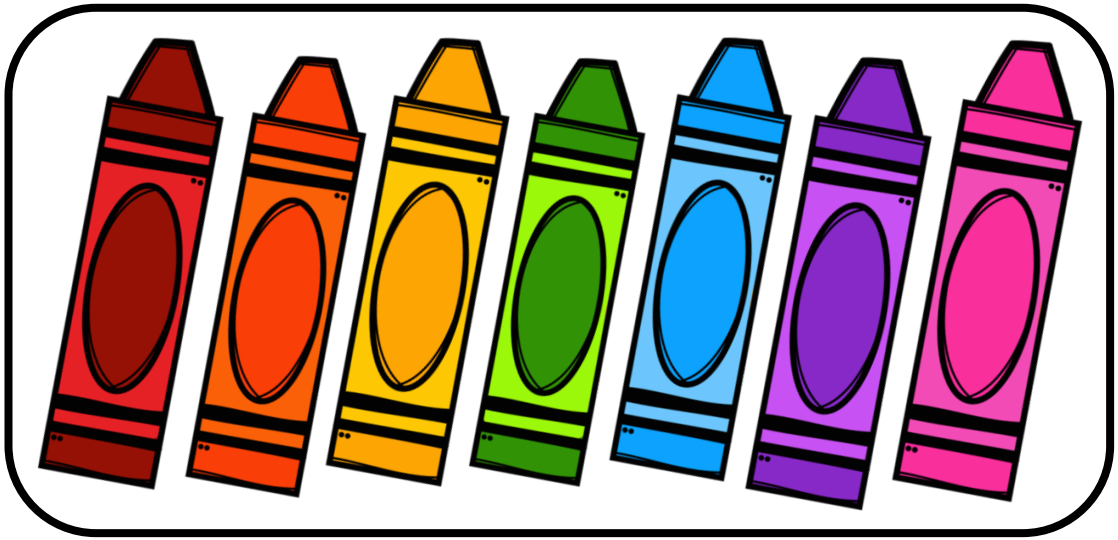

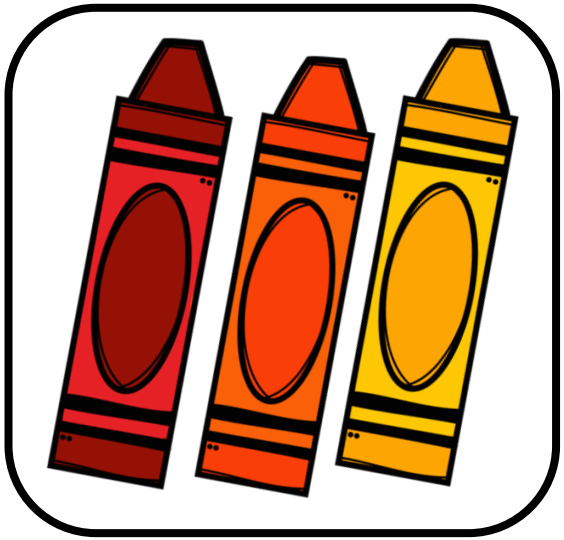

I have 7 crayons in my pencil case. You have 3 crayons in your desk. How many crayons do we have in all?

Oops! Try again

HOME

NEXT

5

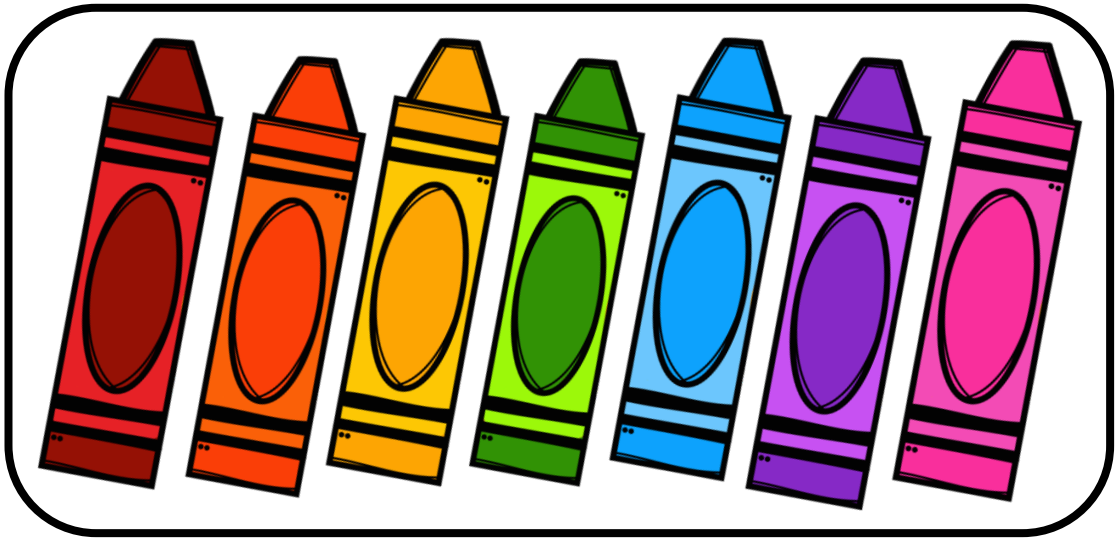

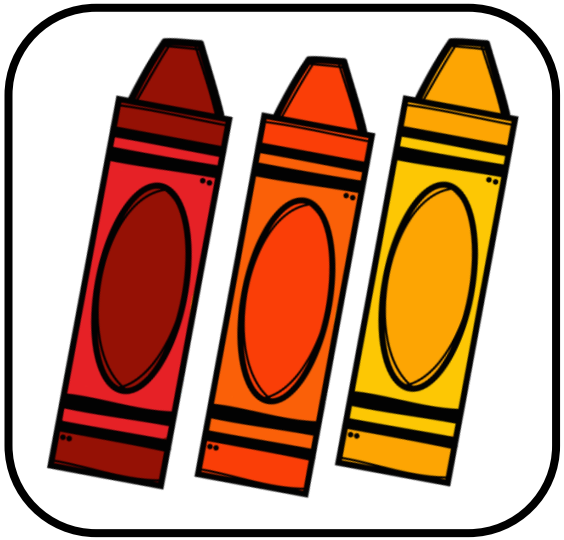

YES! We have 10 crayons in all.

10 12 13

HOME

NEXT

6

Jake spotted 10 fish in his tank. His sister spotted 6 fish in her tank. How many fish do they have in all?

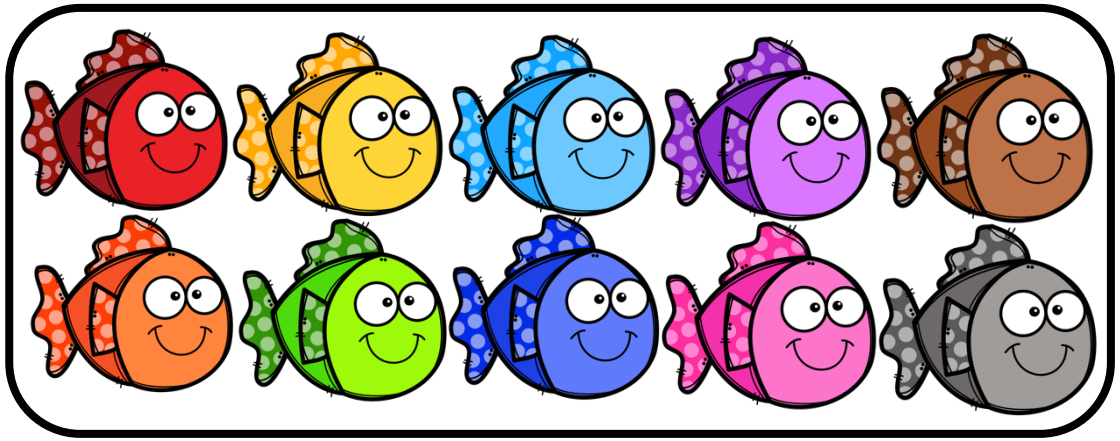

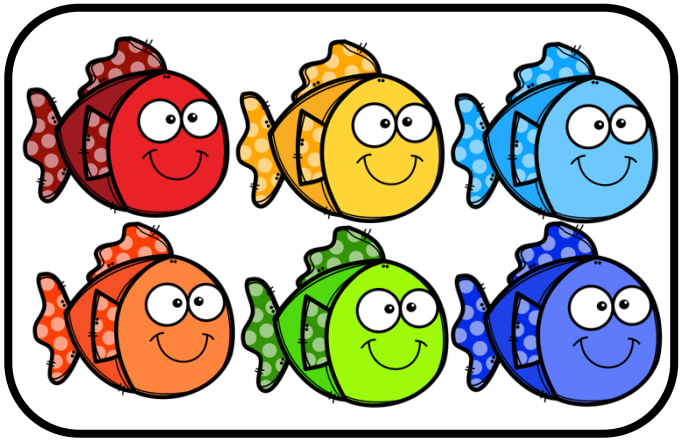

6

16

10

HOME

NEXT

6

Jake spotted 10 fish in his tank. His sister spotted 6 fish in her tank. How many fish do they have in all?

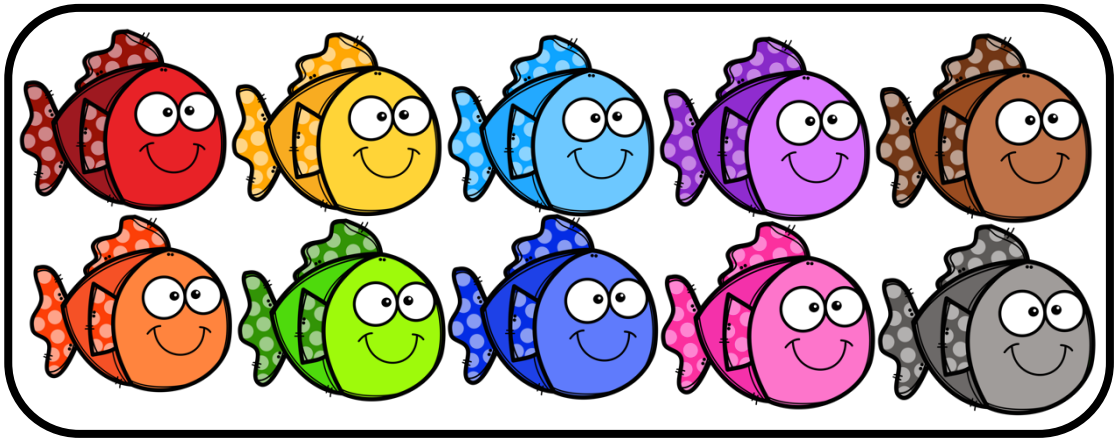

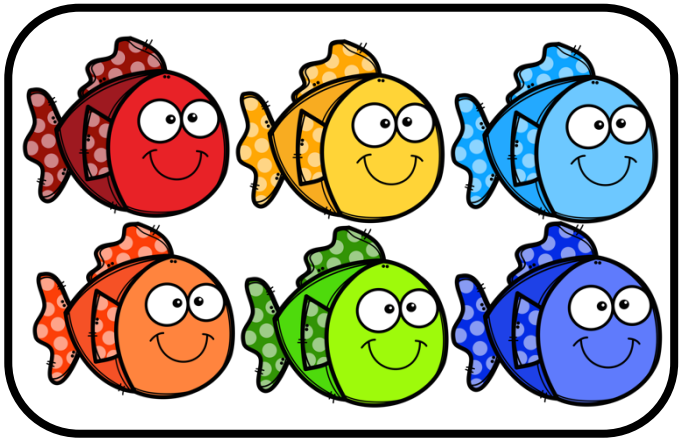

Oops! Try again

HOME

NEXT

6

YES! They have 16 fish in all.

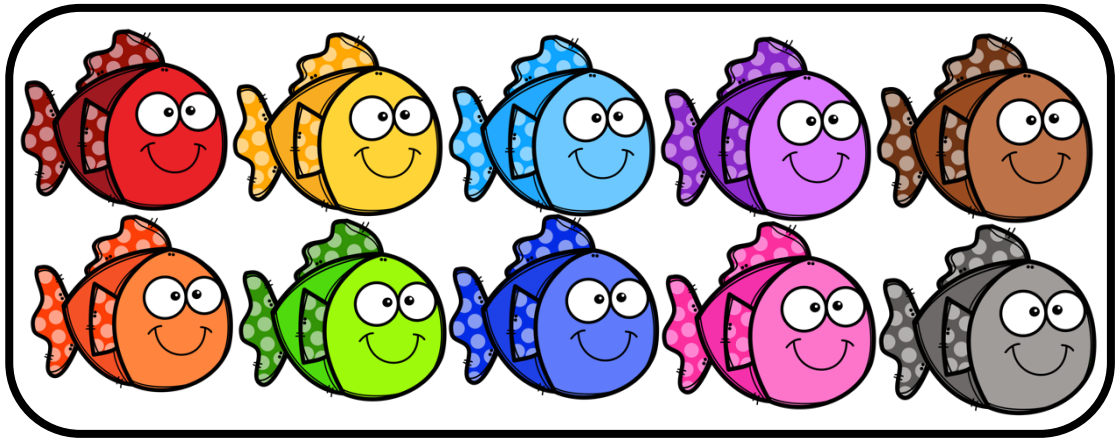

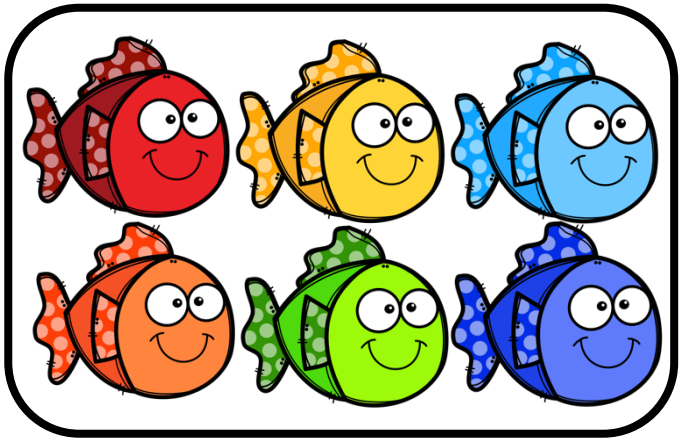

6

16

10

HOME

NEXT

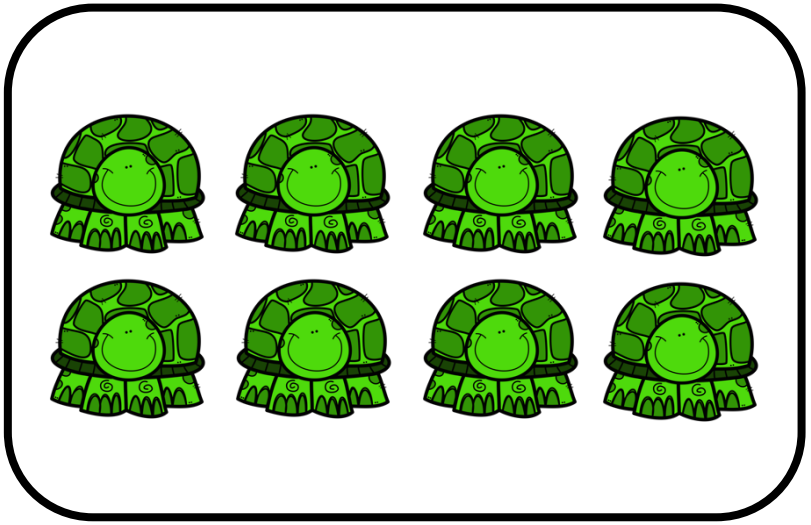

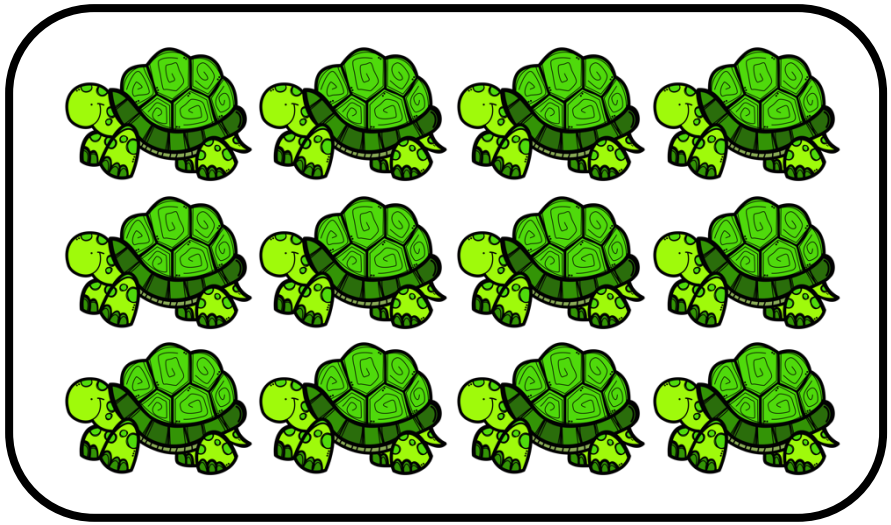

7

Sandy can jump over 8 turtles. Fred can jump over 12 turtles. How many turtles can they jump over all together?

12

8

20

HOME

NEXT

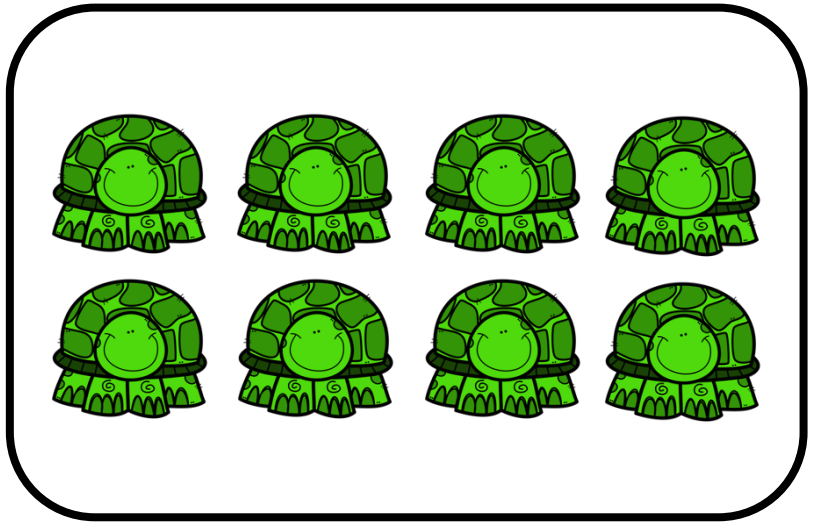

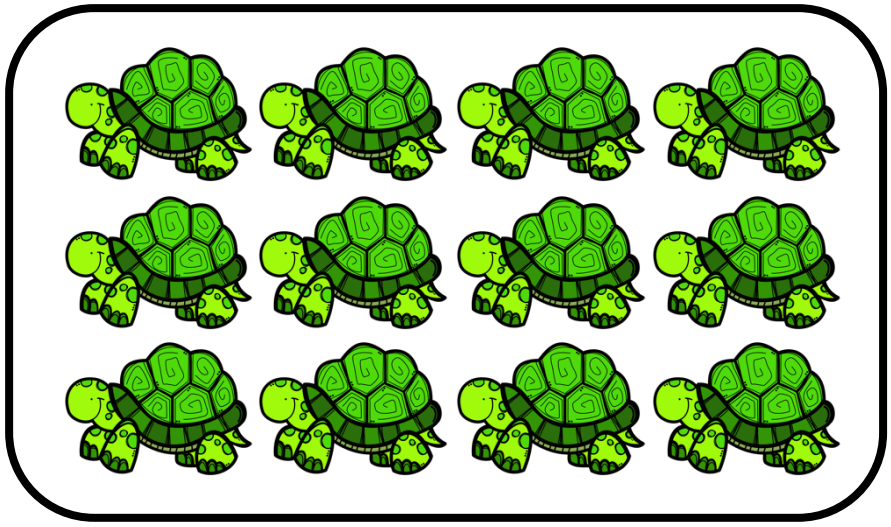

7

Sandy can jump over 8 turtles. Fred can jump over 12 turtles. How many turtles can they jump over all together?

Oops! Try again

HOME

NEXT

7

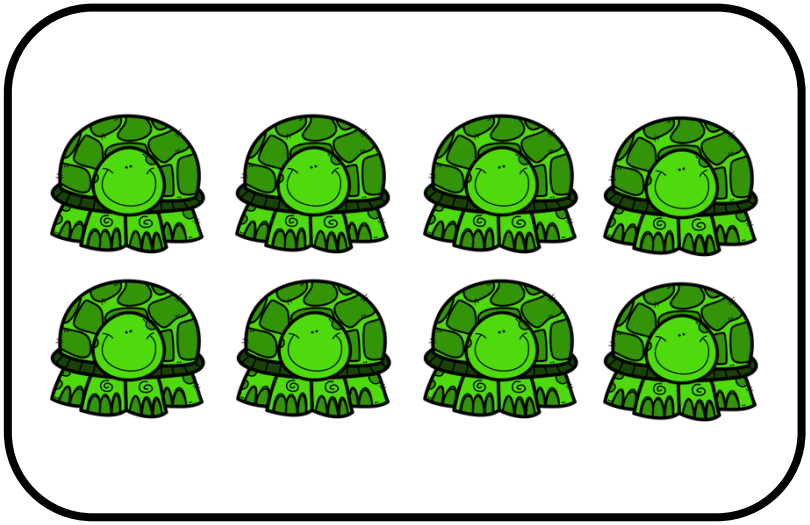

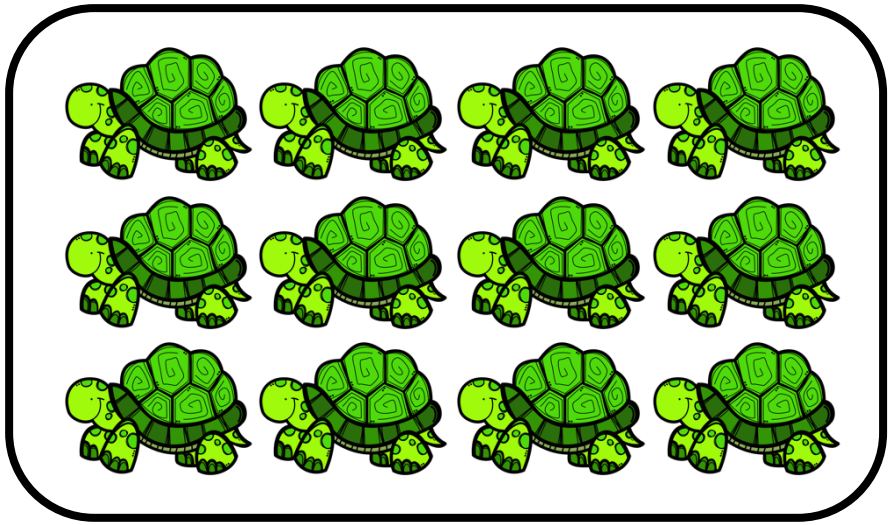

YES! They can jump over 20 turtles all together.

12 8 20

HOME

NEXT

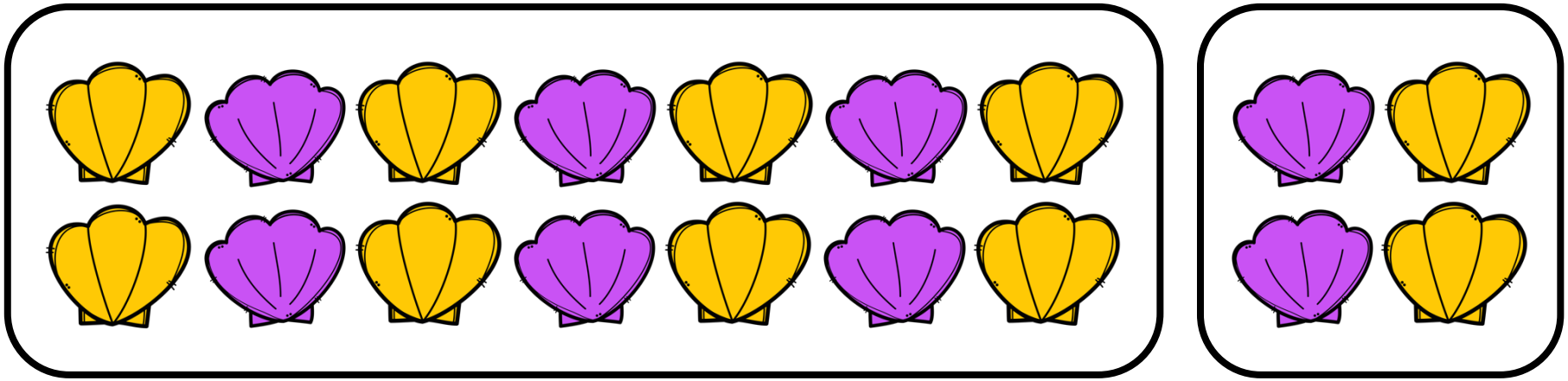

8

Kim and Jim found 14 seashells in the sand. They found 4 more in the water. How many seashells did they find in all?

18 14 19

HOME NEXT

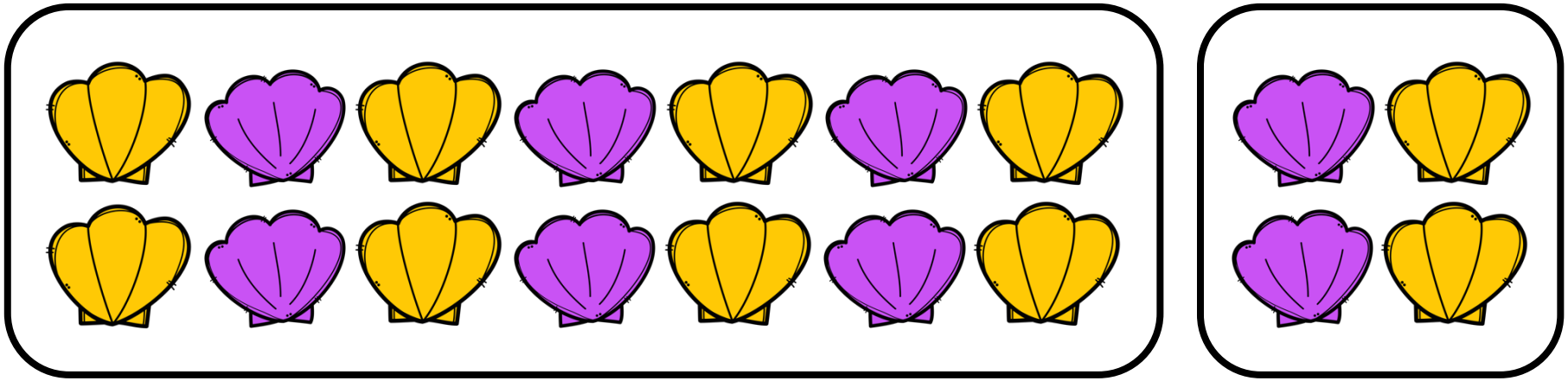

8

Kim and Jim found 14 seashells in the sand. They found 4 more in the water. How many seashells did they find in all?

Oops! Try again

HOME

NEXT

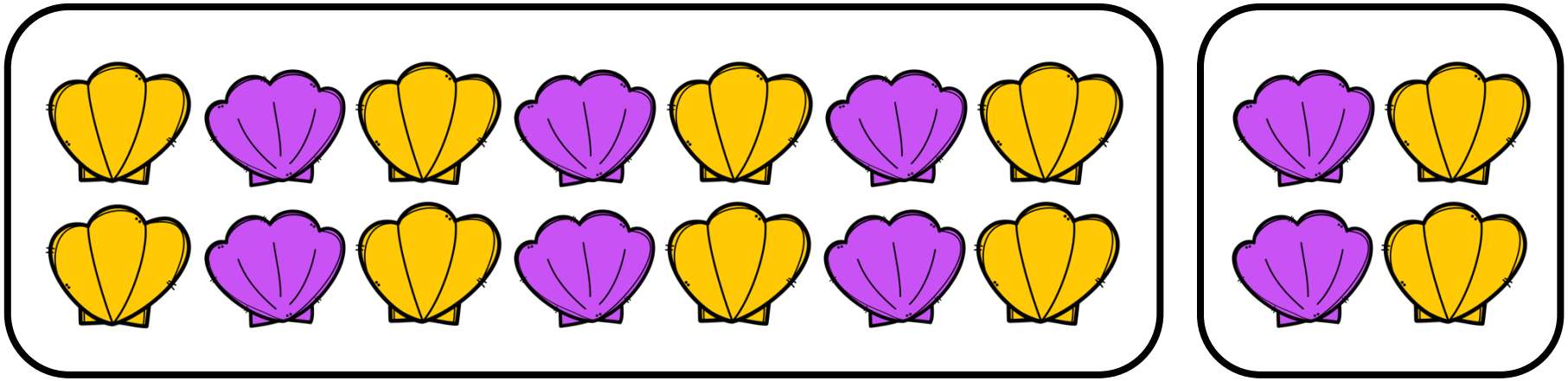

8

YES! They found 18 seashells in all.

18 14 19

HOME

NEXT

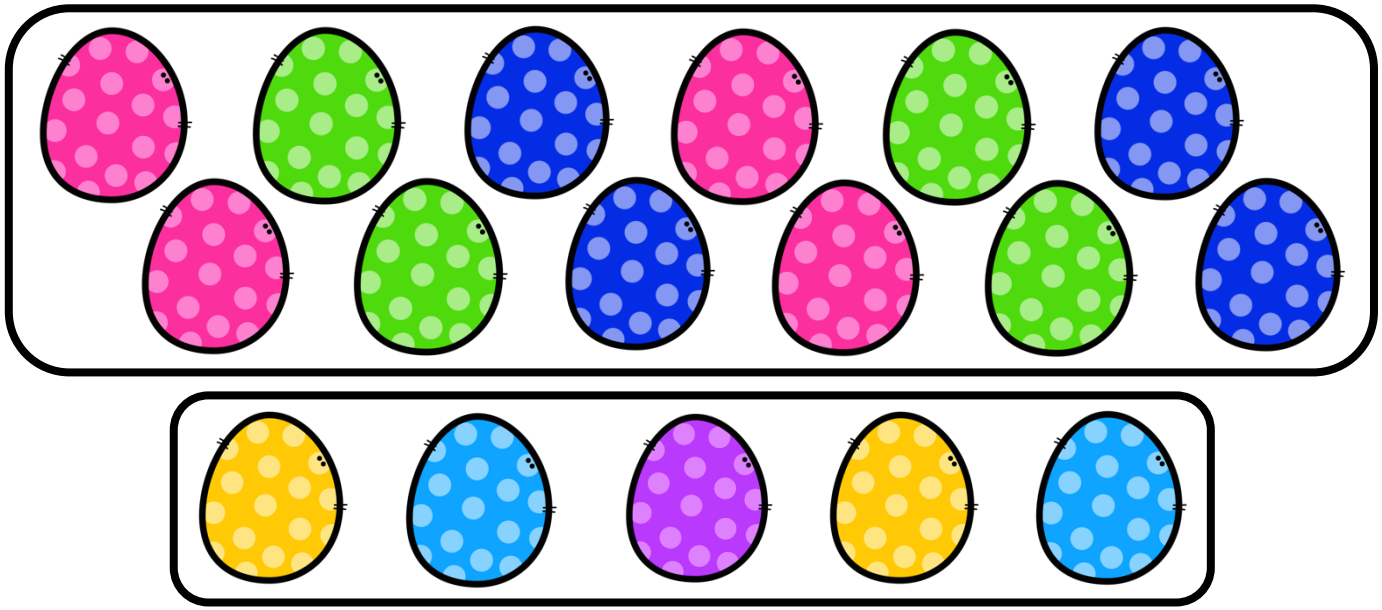

9

The red bird has 12 eggs in her nest. The blue bird has 5 eggs in his nest. How many eggs do they have in all?

13 17 15

HOME NEXT

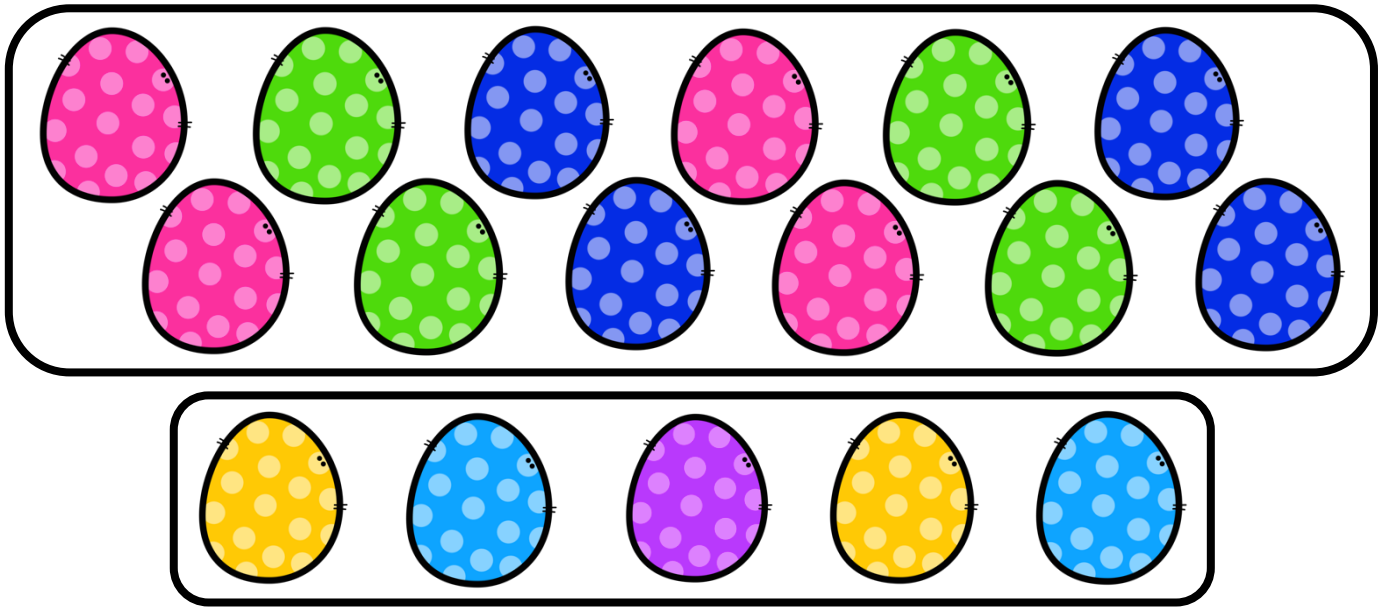

9

The red bird has 12 eggs in her nest. The blue bird has 5 eggs in his nest. How many eggs do they have in all?

Oops! Try again

HOME

NEXT

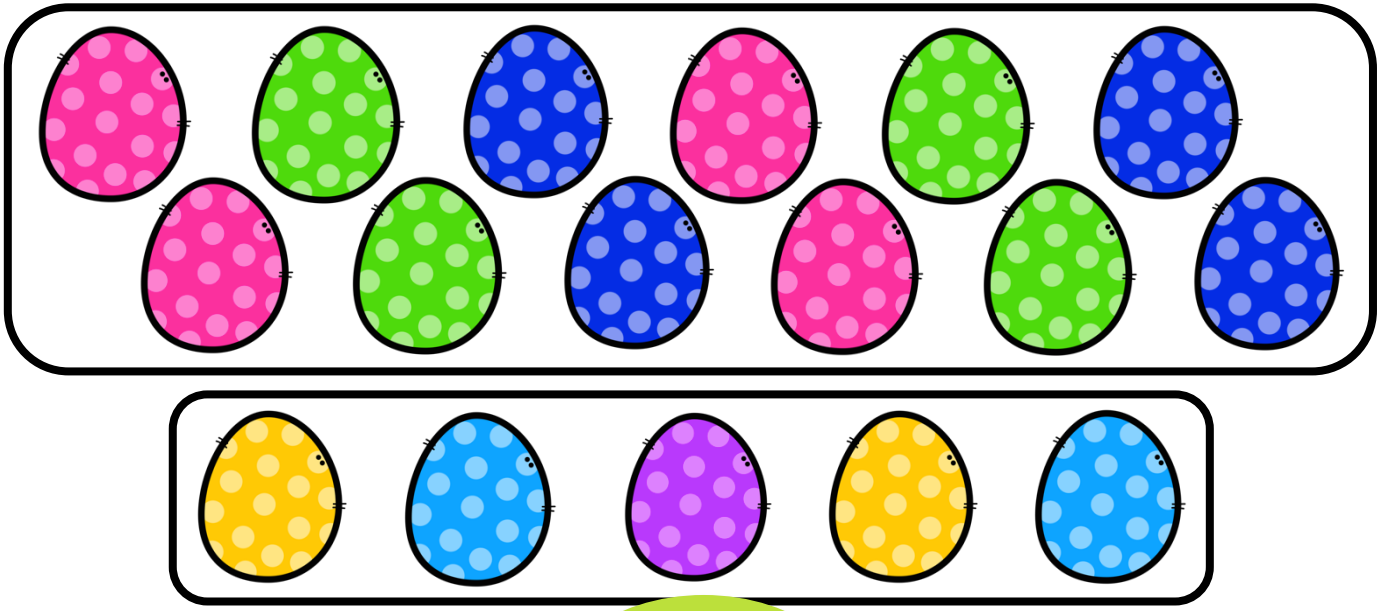

9

YES! They have 17 eggs in all.

13 17 15

HOME

NEXT

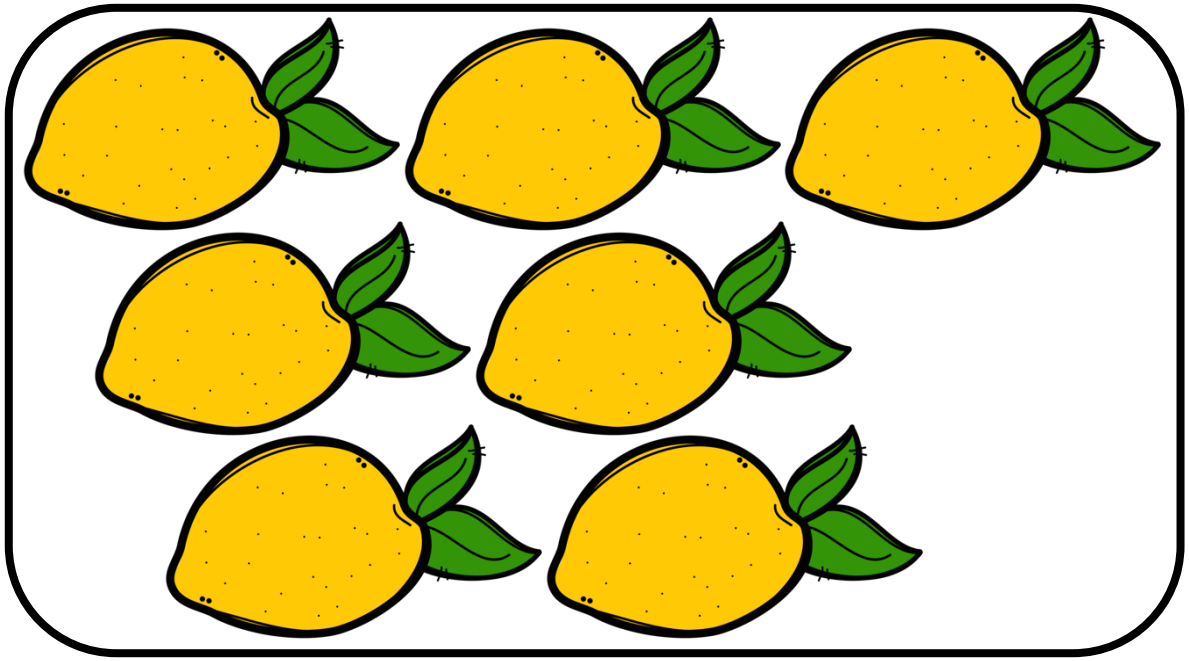

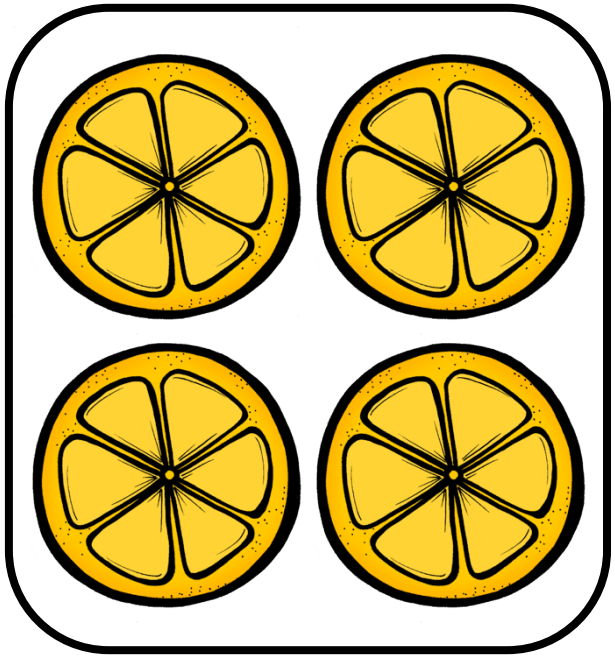

10

There are 7 lemons in the tree and 4 in the basket. How many lemons are there all together?

10

13

11

HOME

NEXT

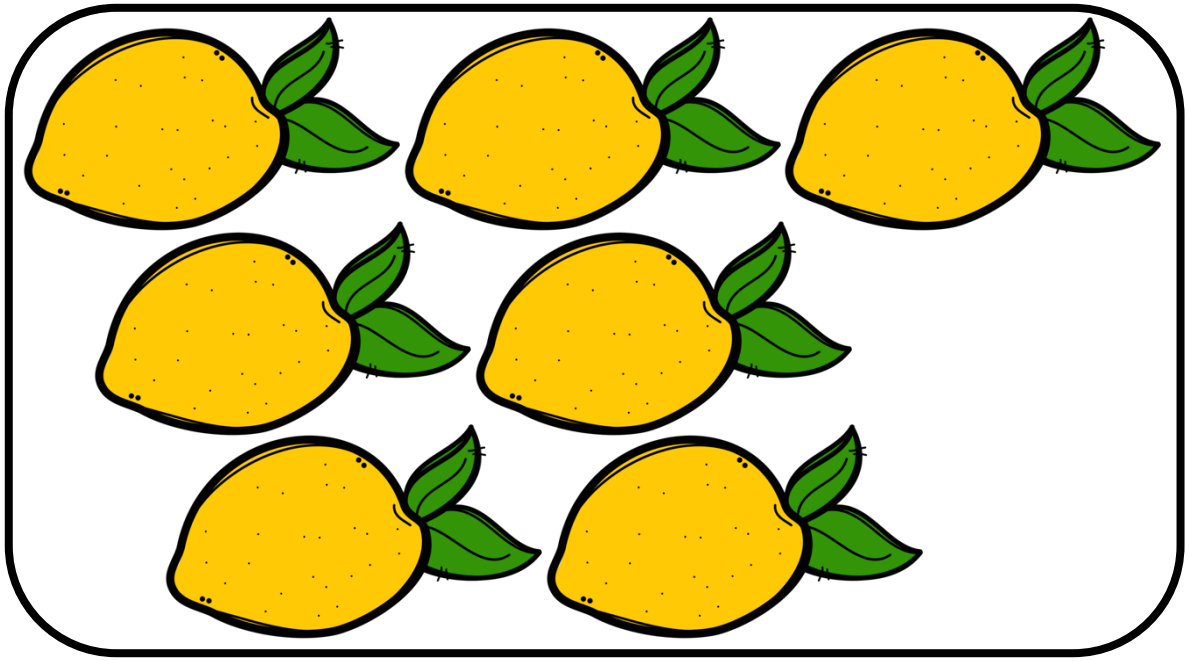

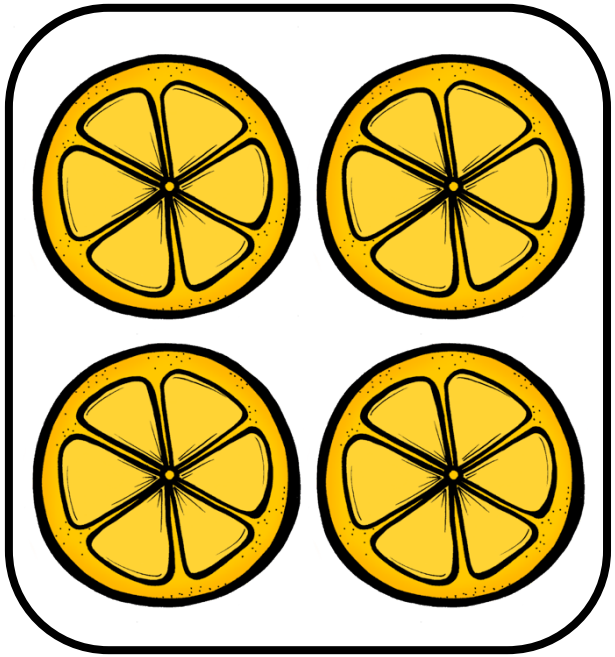

10

There are 7 lemons in the tree and 4 in the basket. How many lemons are there all together?

Oops! Try again

HOME

NEXT

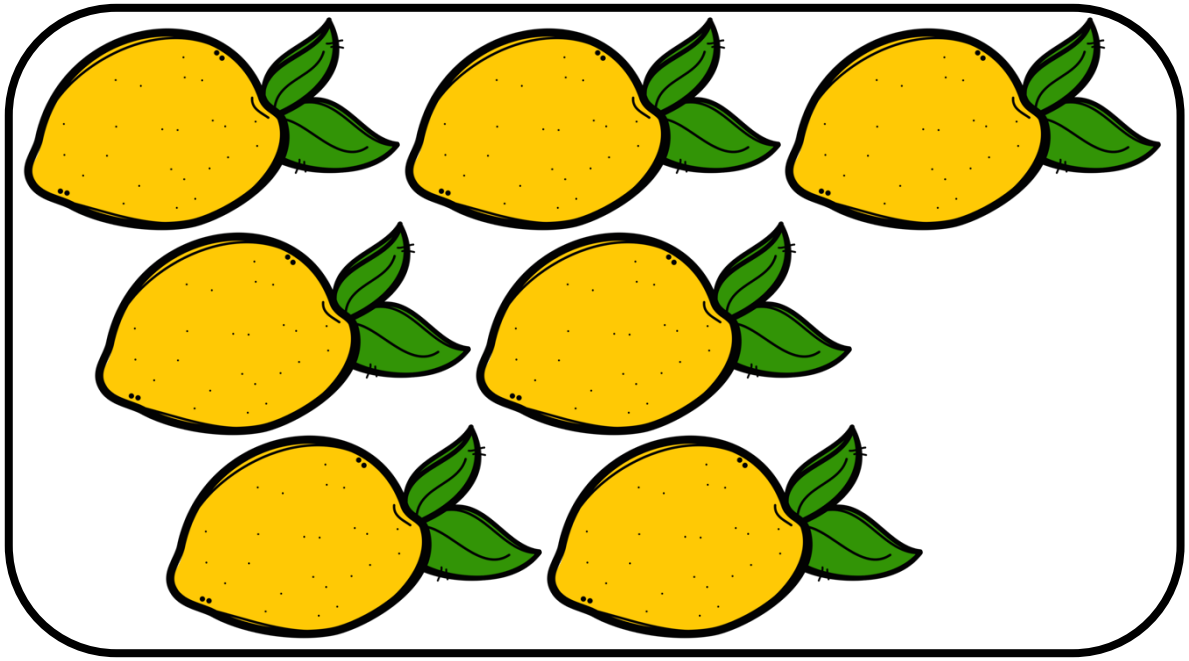

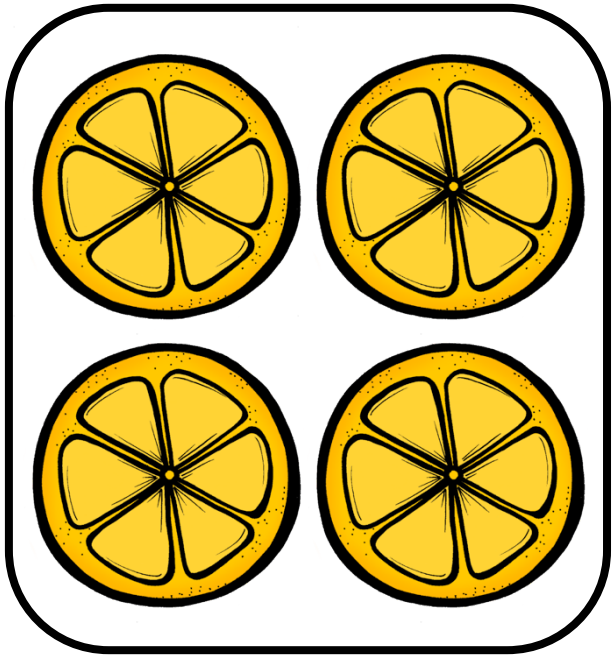

10

YES! There are 11 lemons all together.

10 13 11

HOME

NEXT

YOU DID IT!

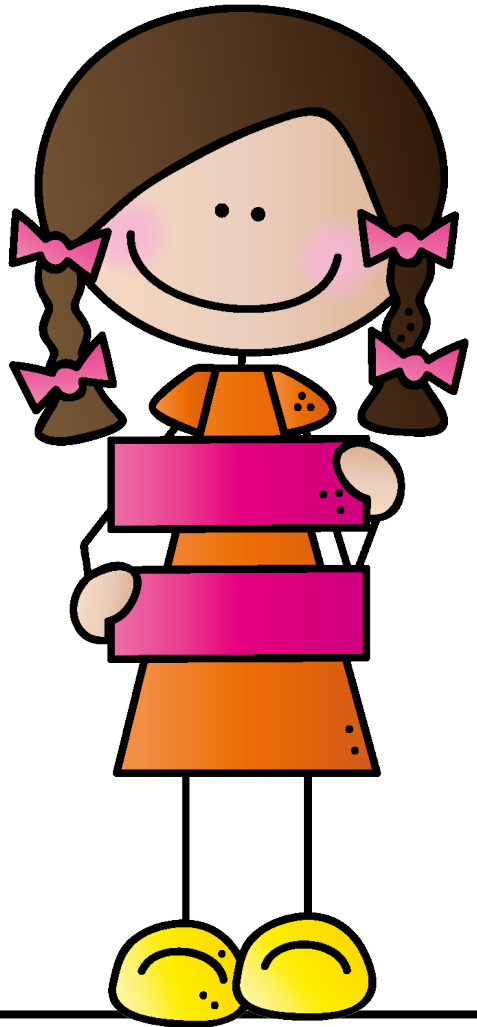

want to play another game?

yes, please!

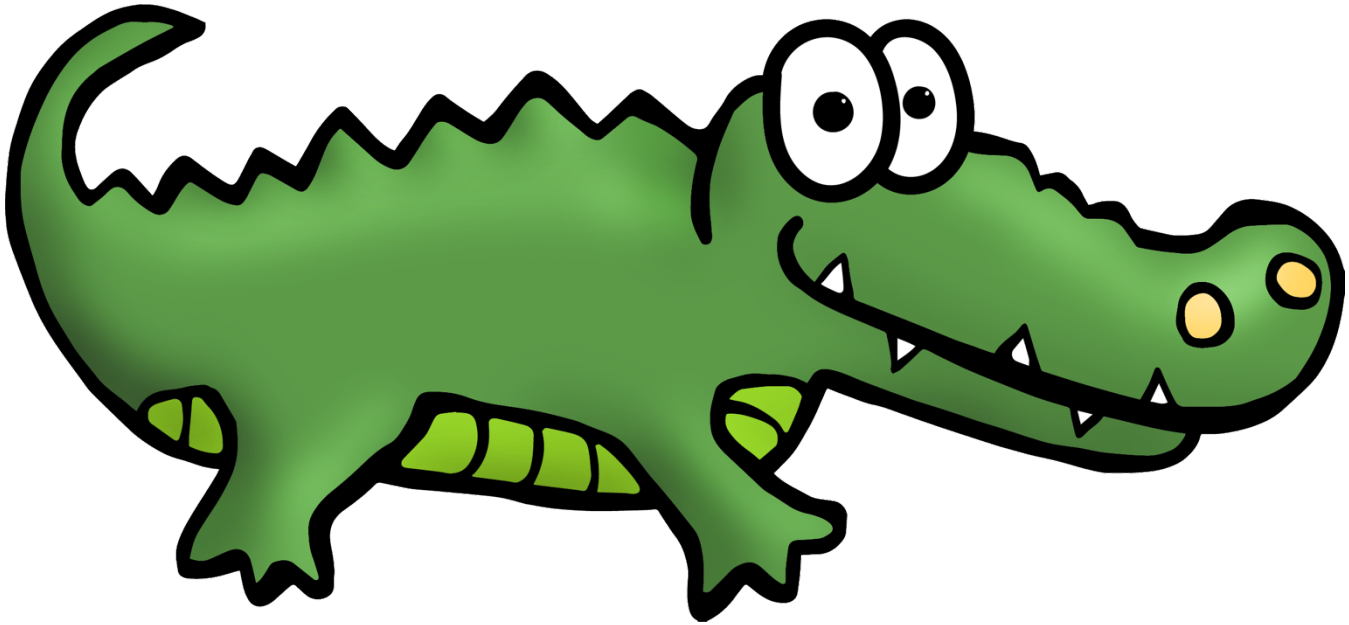

1

Pat had 3 baby alligators. Her brother gave her 1 more. How many does she have in all?

2 4 1

HOME

NEXT

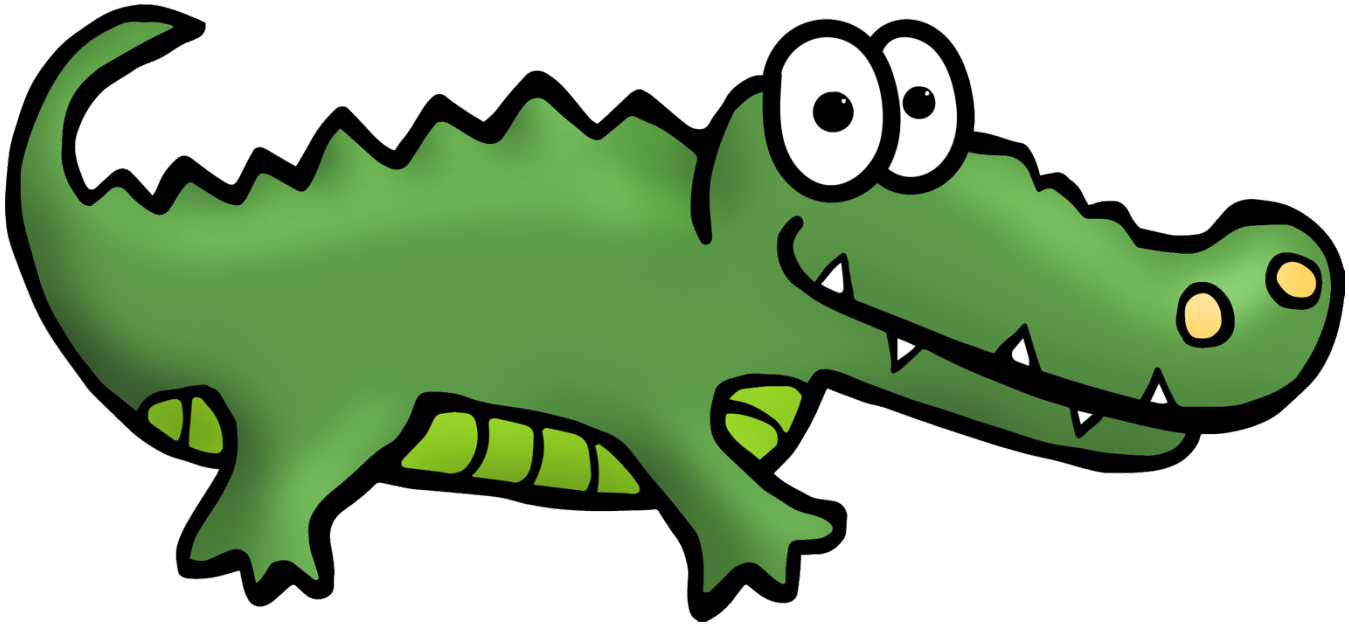

1

Pat had 3 baby alligators. Her brother gave her 1 more. How many does she have in all?

Oops! Try again

HOME

NEXT

1

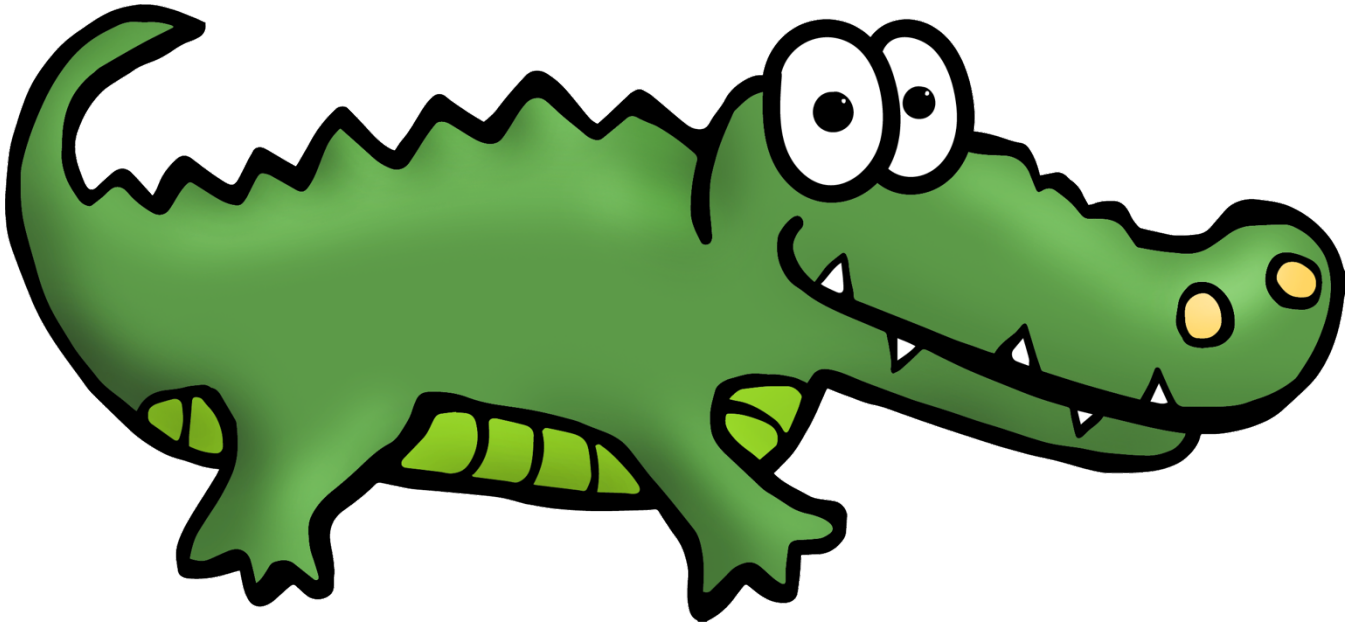

YES! She had 4 alligators in all.

2 4 1

HOME

NEXT

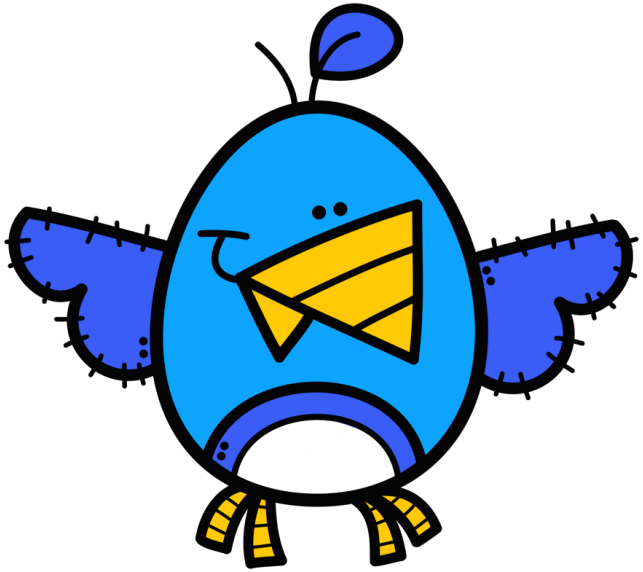

2

Julia saw 2 birds sitting on a branch. The next day, there were 3 more birds. How many birds did she see in all?

3 4 5

HOME

NEXT

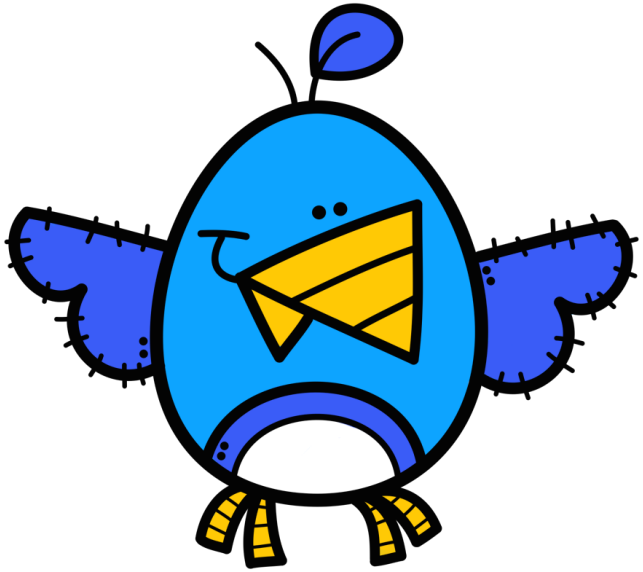

2

Julia saw 2 birds sitting on a branch. The next day, there were 3 more birds. How many birds did she see in all?

Oops! Try again

HOME

NEXT

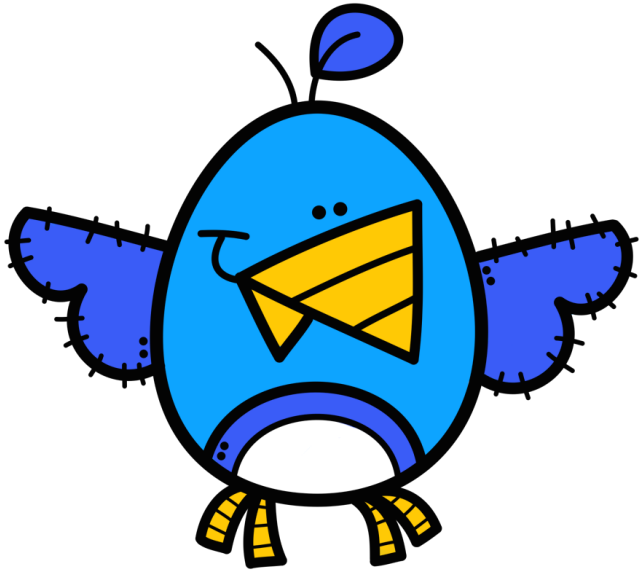

2

YES! She saw 5 birds in all.

3 4 5

HOME

NEXT

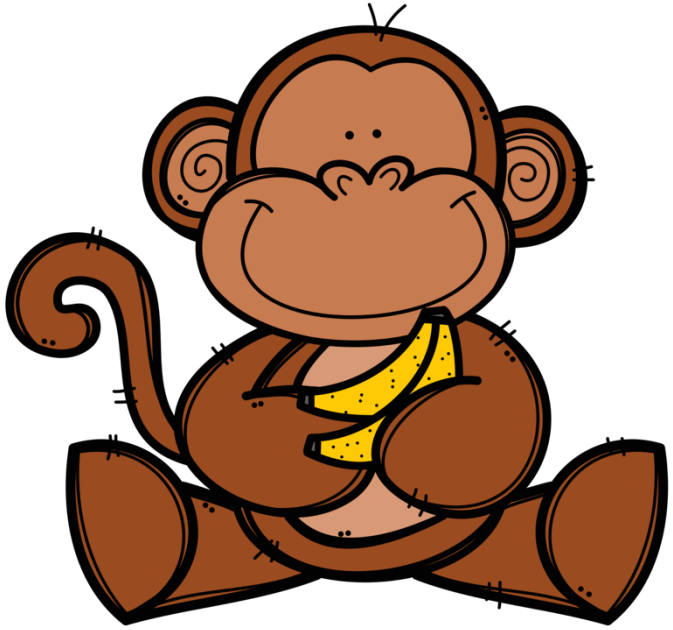

3

There were 6 monkeys jumping in the pool. Their 3 friends came, too. How many monkeys were there in the pool?

9 | 5 | 10

HOME

NEXT

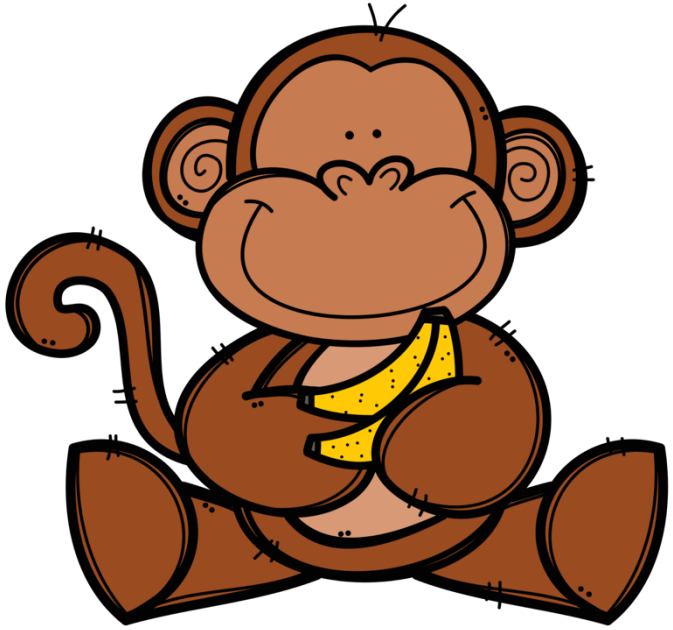

3

There were 6 monkeys jumping in the pool. Their 3 friends came, too. How many monkeys were there in the pool?

Oops! Try again

HOME

NEXT

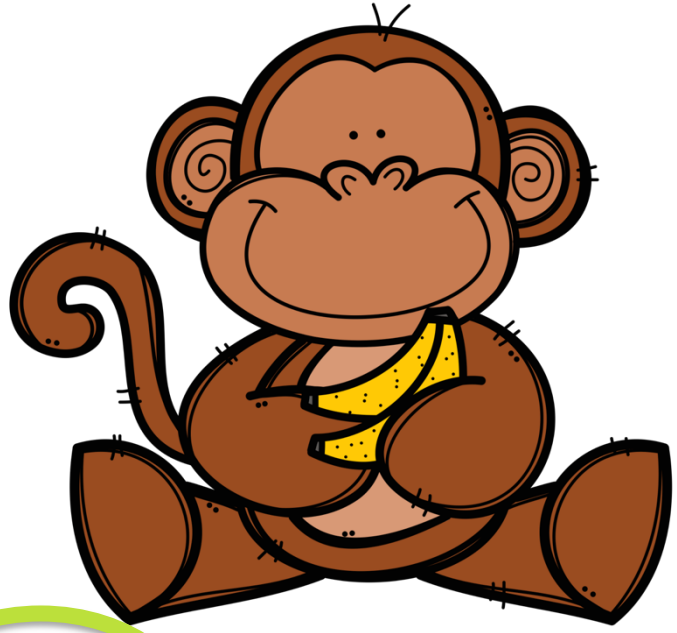

3

YES! There were 9 monkeys in all.

9 5 10

HOME

NEXT

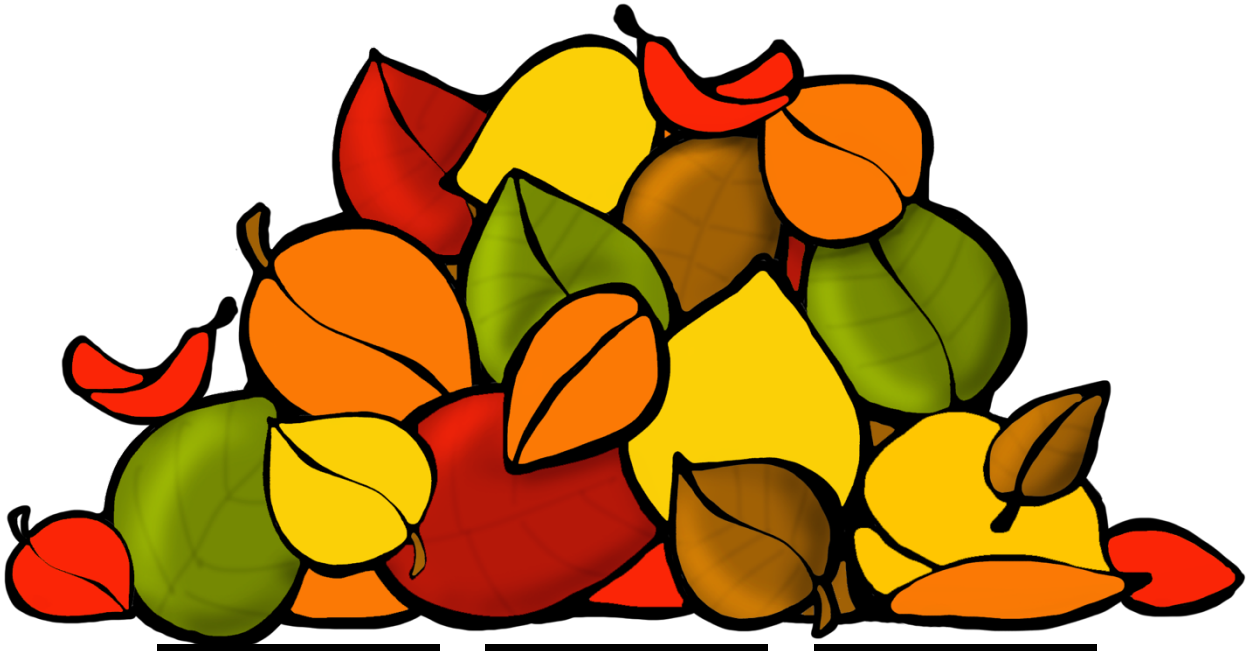

4

Harry picked up 4 leaves from the ground. His brother picked up 3 more. How many leaves did they pick up in all?

8 4 7

HOME

NEXT

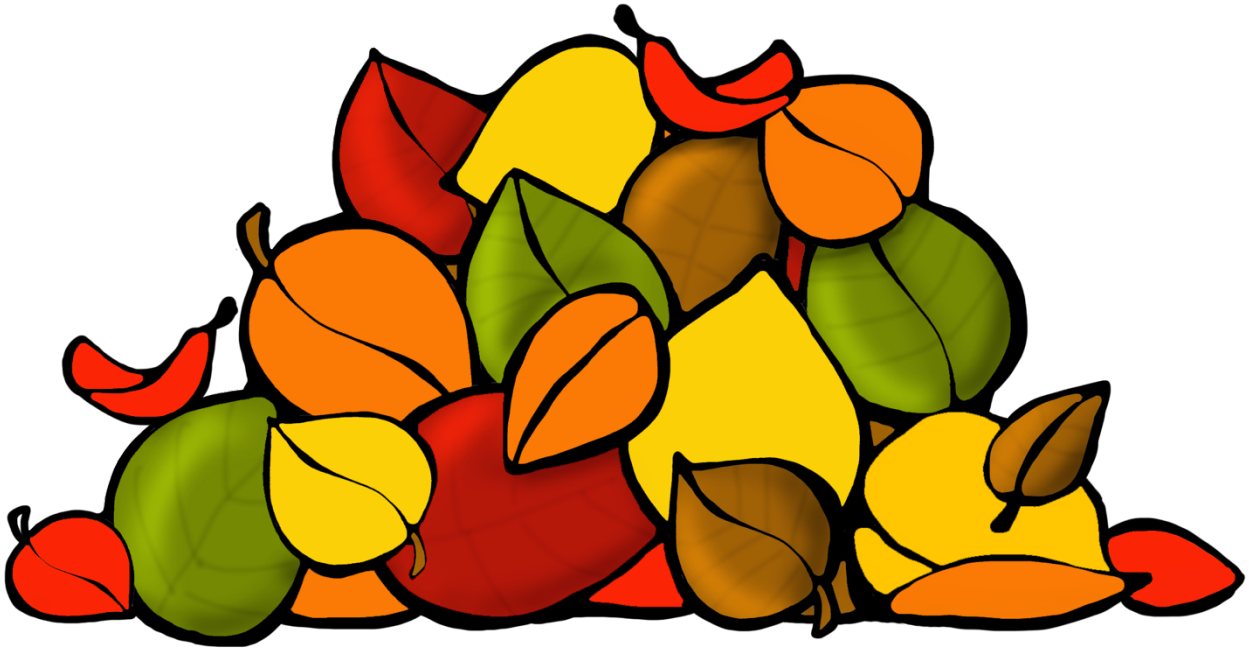

4

Harry picked up 4 leaves from the ground. His brother picked up 3 more. How many leaves did they pick up in all?

Oops! Try again

HOME

NEXT

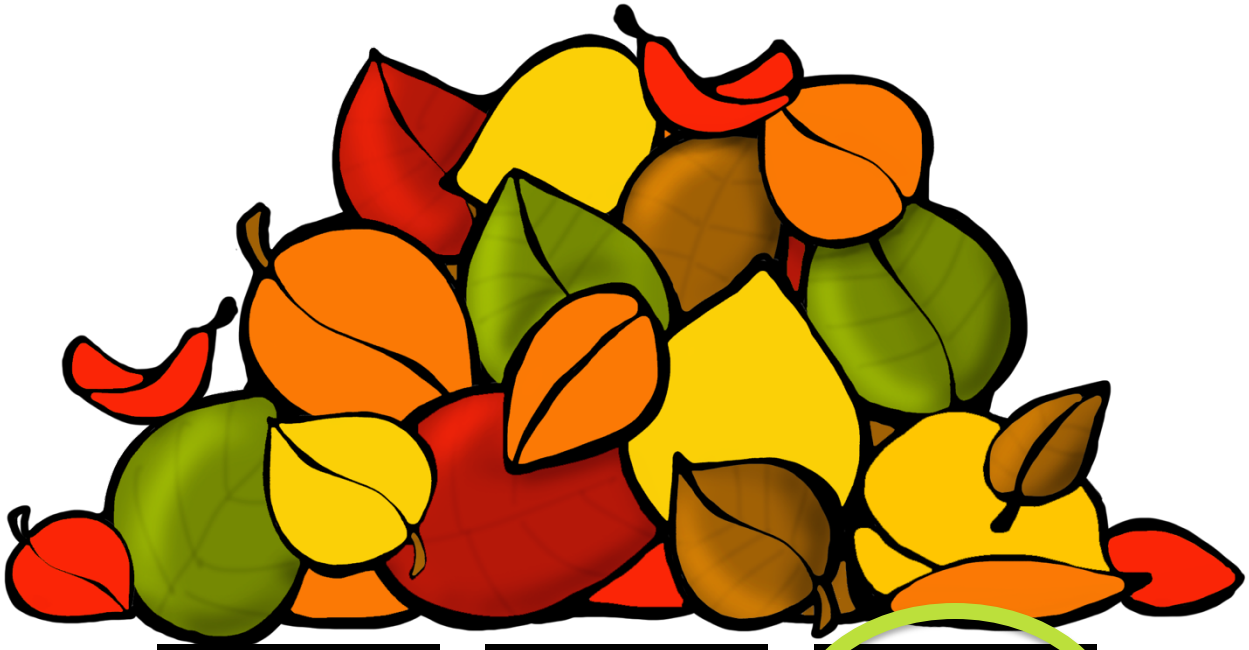

4

YES! They picked up 7 leaves in all.

8 4 7

HOME

NEXT

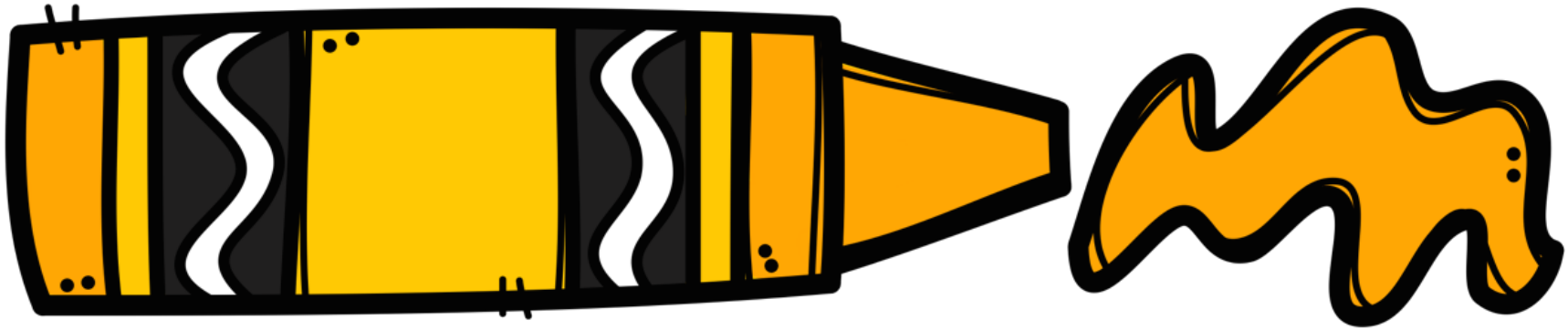

5

I have 7 crayons in my pencil case. You have 3 crayons in your desk. How many crayons do we have in all?

10 12 13

HOME

NEXT

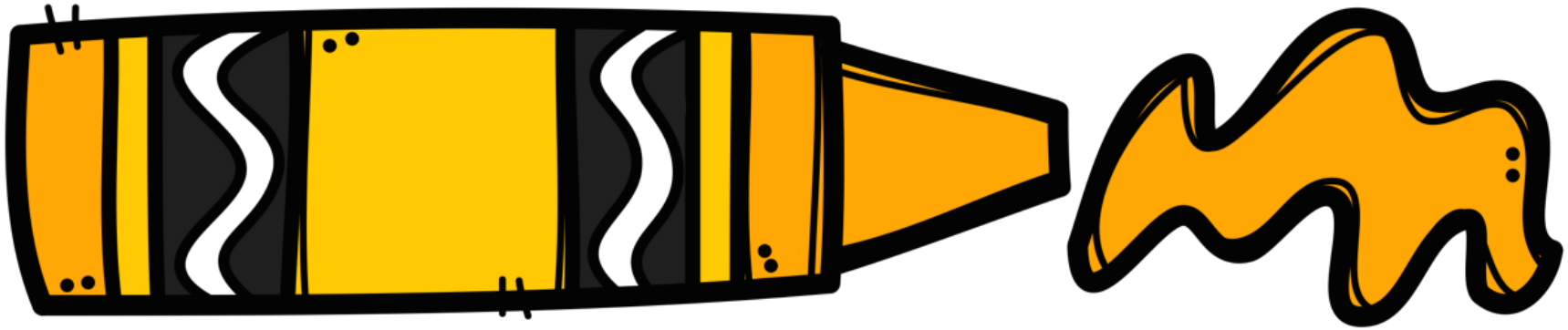

5

I have 7 crayons in my pencil case. You have 3 crayons in your desk. How many crayons do we have in all?

Oops! Try again

HOME

NEXT

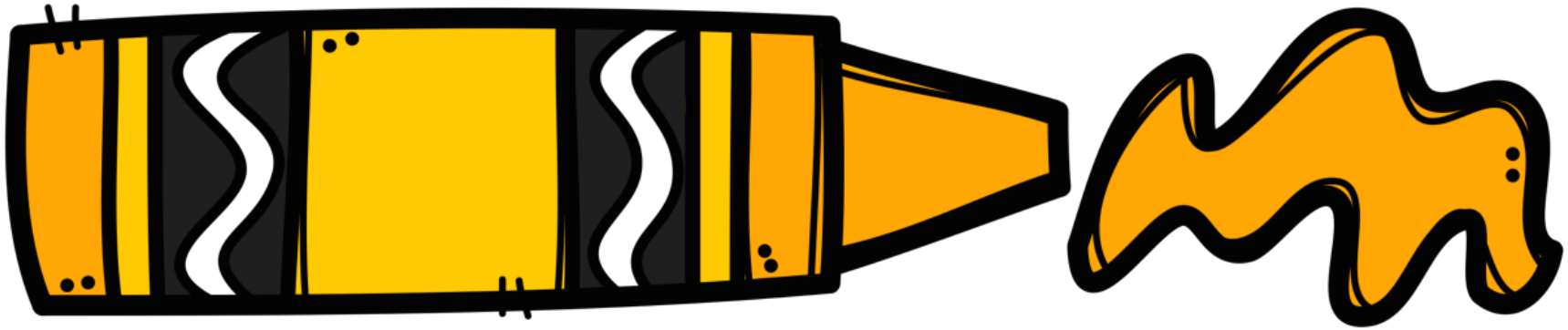

5

YES! We have 10 crayons in all.

10 12 13

HOME

NEXT

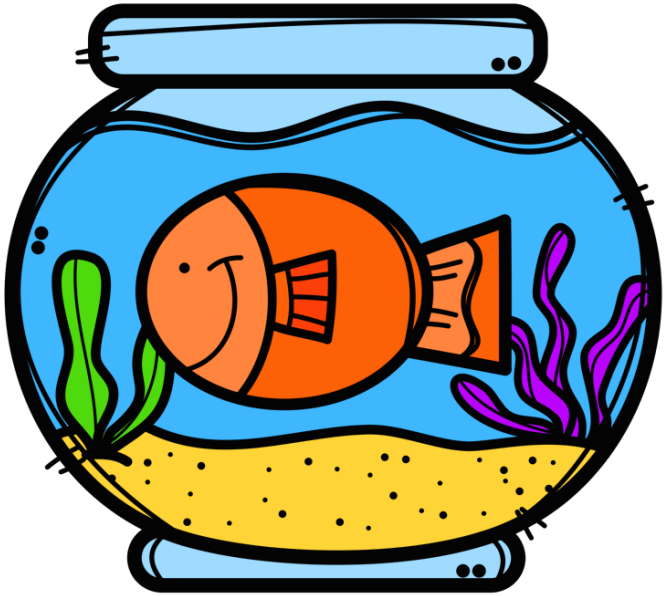

6

Jake spotted 10 fish in his tank. His sister spotted 6 fish in her tank. How many fish do they have in all?

6 | 16 | 10

HOME

NEXT

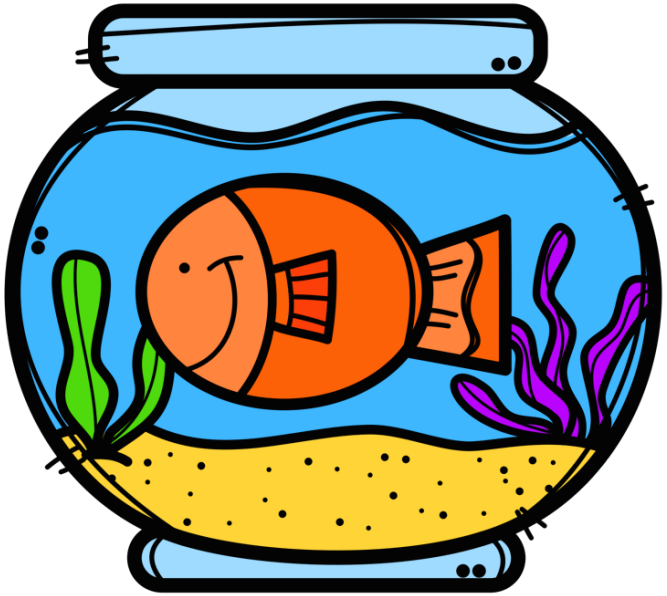

6

Jake spotted 10 fish in his tank. His sister spotted 6 fish in her tank. How many fish do they have in all?

Oops! Try again

HOME

NEXT

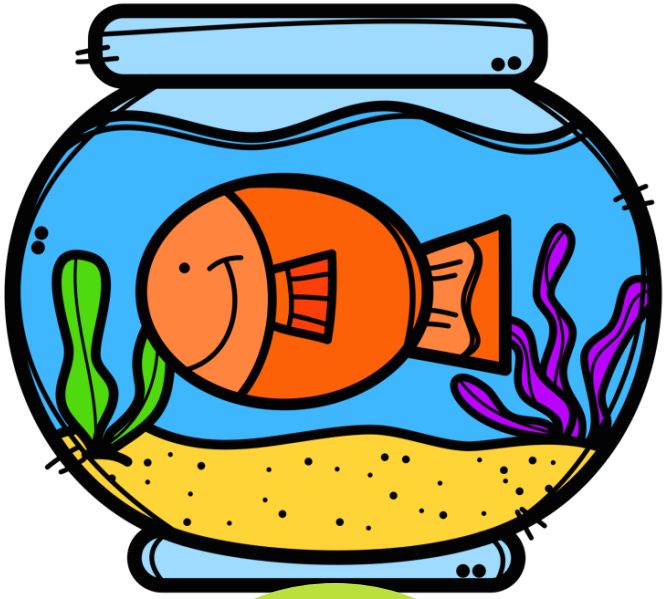

6

YES! There are 16 fish in all.

6 16 10

HOME

NEXT

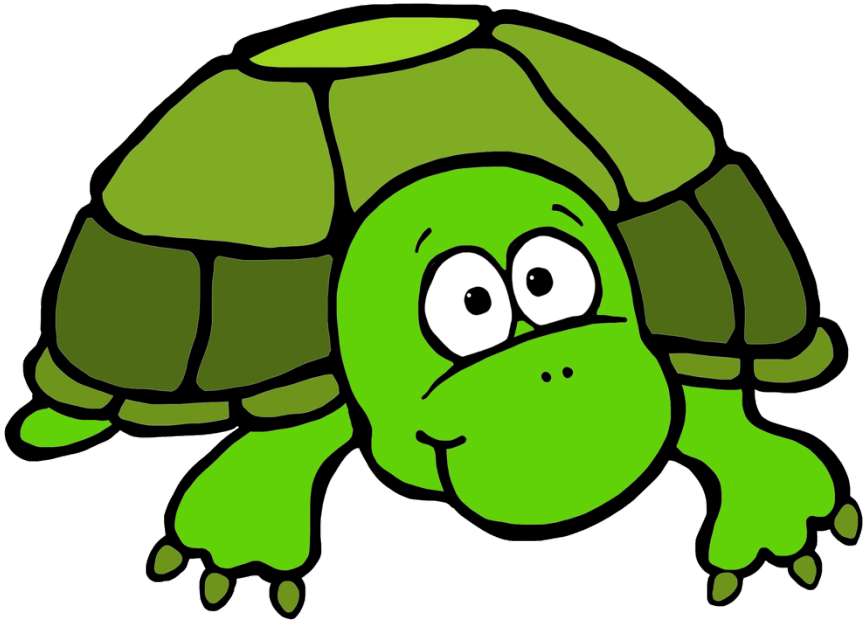

7

Sandy can jump over 8 turtles. Fred can jump over 12 turtles. How many turtles can they jump over all together?

12 8 20

HOME

NEXT

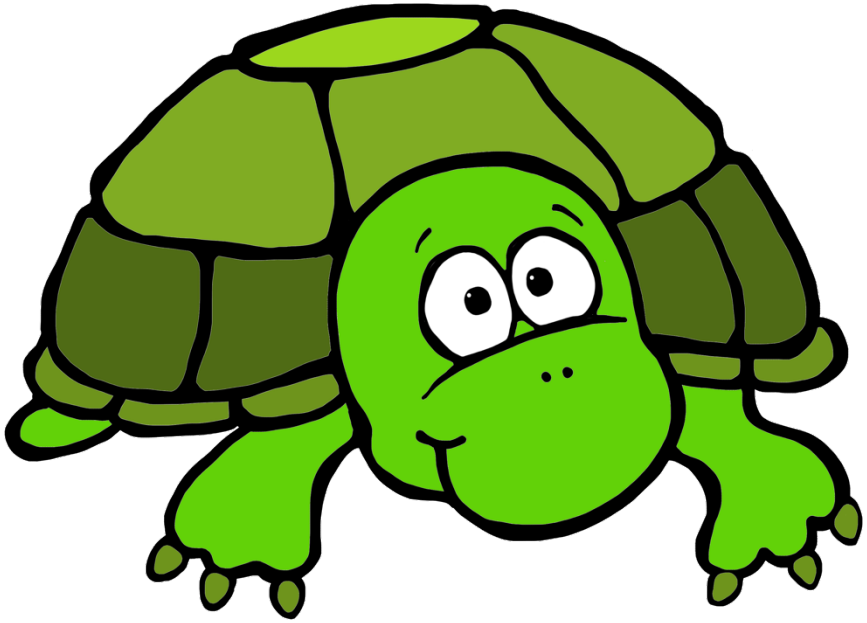

7

Sandy can jump over 8 turtles. Fred can jump over 12 turtles. How many turtles can they jump over all together?

Oops! Try again

HOME

NEXT

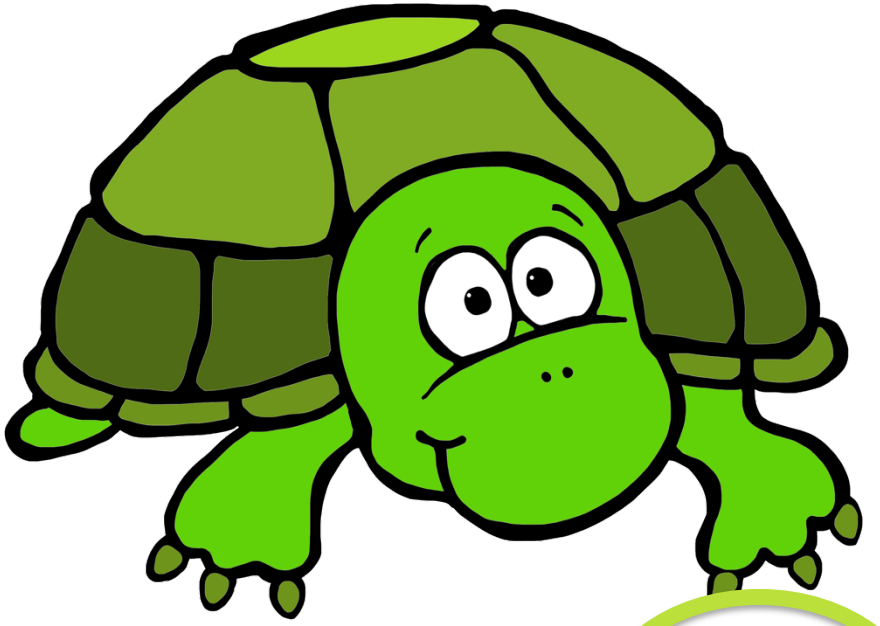

7

YES! They can jump over 20 turtles all together.

12 8 20

HOME

NEXT

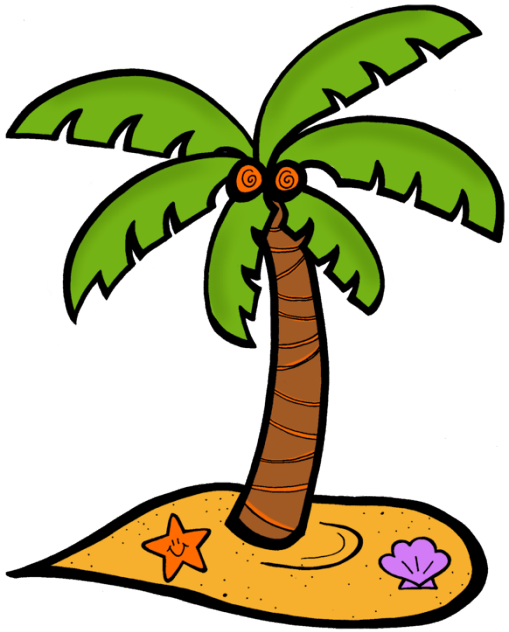

8

Kim and Jim found 14 seashells in the sand. They found 4 more in the water. How many seashells did they find in all?

18 14 19

HOME

NEXT

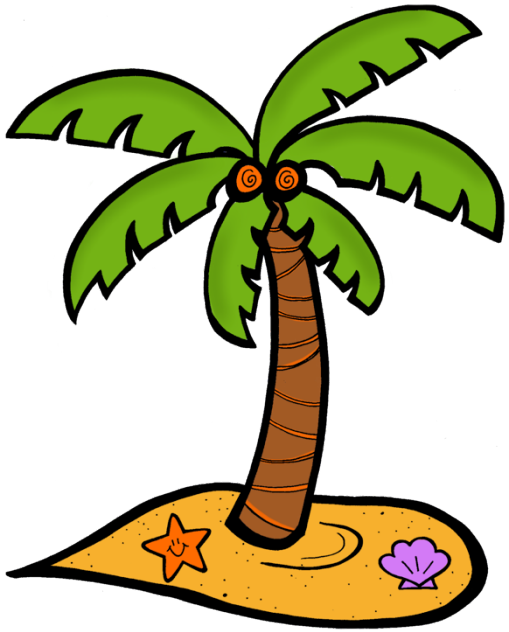

8

Kim and Jim found 14 seashells in the sand. They found 4 more in the water. How many seashells did they find in all?

Oops! Try again

HOME

NEXT

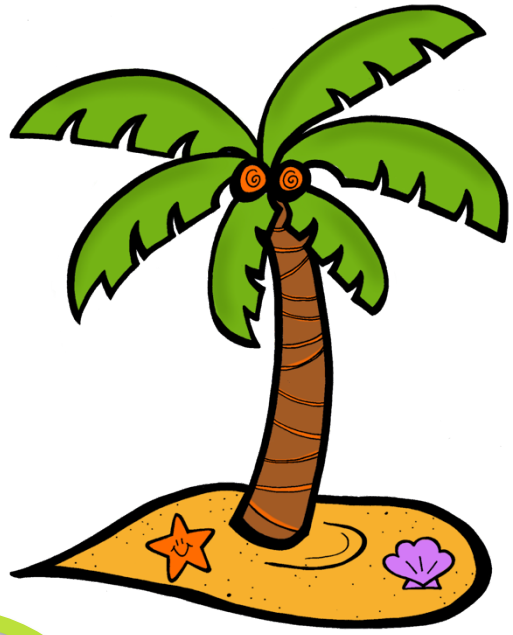

8

YES! They found 18 seashells in all.

18 14 19

HOME

NEXT

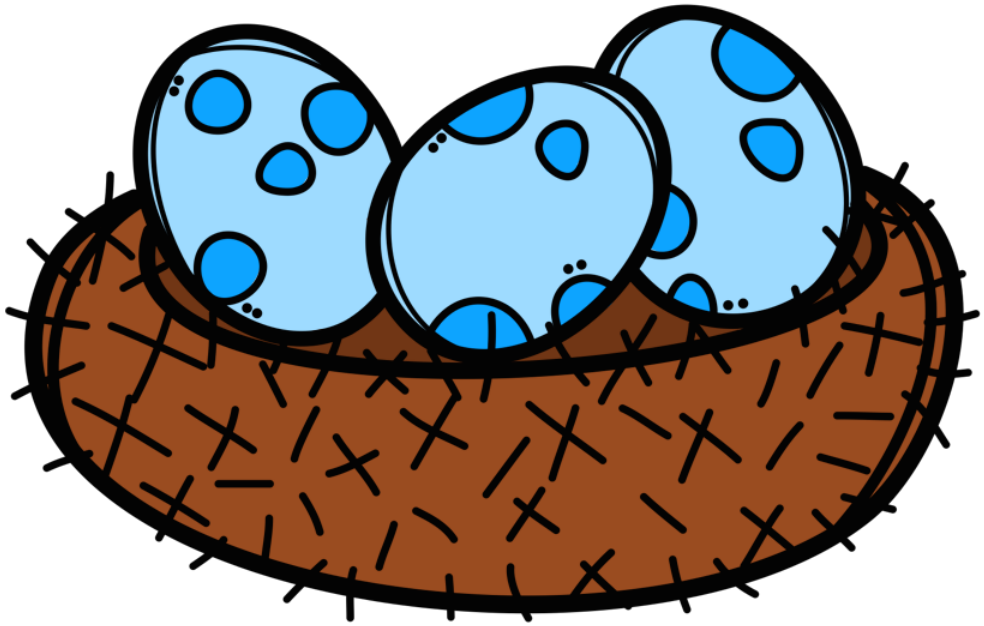

9

The red bird has 12 eggs in her nest. The blue bird has 5 eggs in his nest. How many eggs do they have in all?

13 17 15

HOME

NEXT

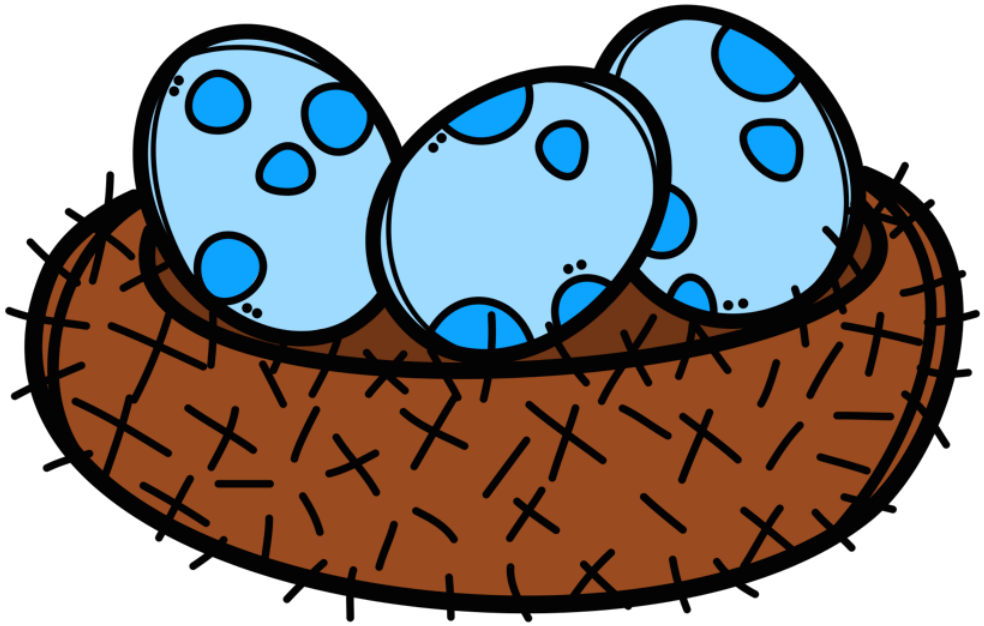

9

The red bird has 12 eggs in her nest. The blue bird has 5 eggs in his nest. How many eggs do they have in all?

Oops! Try again

HOME

NEXT

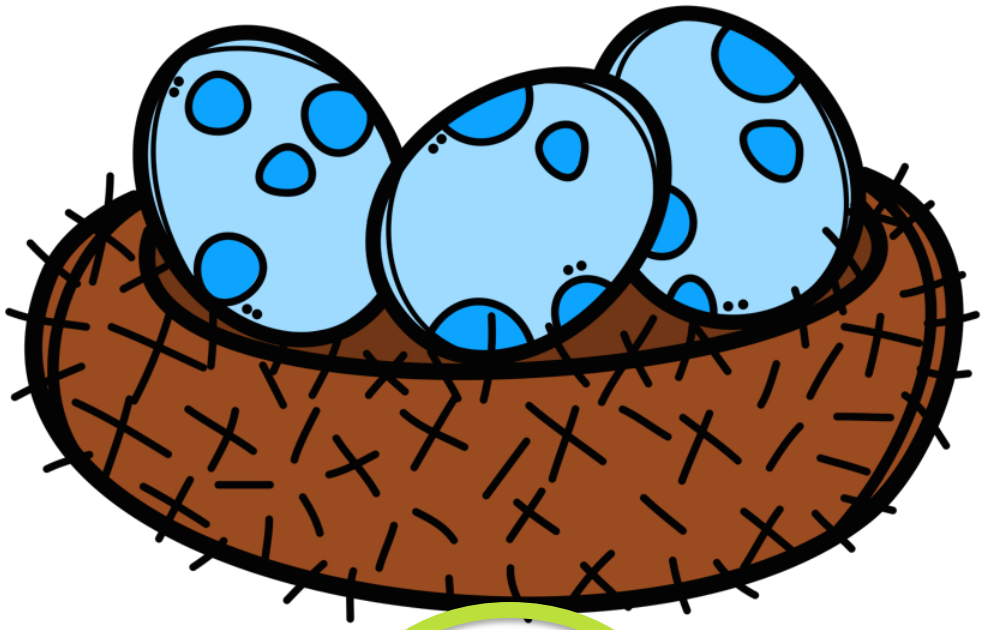

9

YES! They have 17 eggs in all.

13 17 15

HOME

NEXT

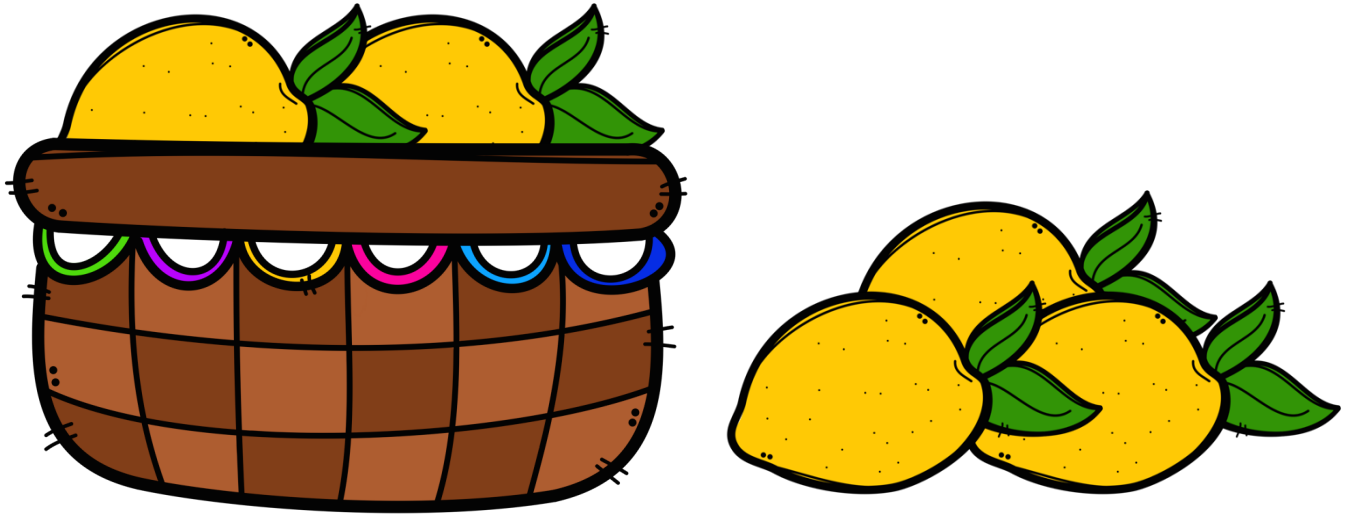

10

There are 7 lemons in the tree and 4 in the basket. How many lemons are there all together?

10 13 11

HOME

NEXT

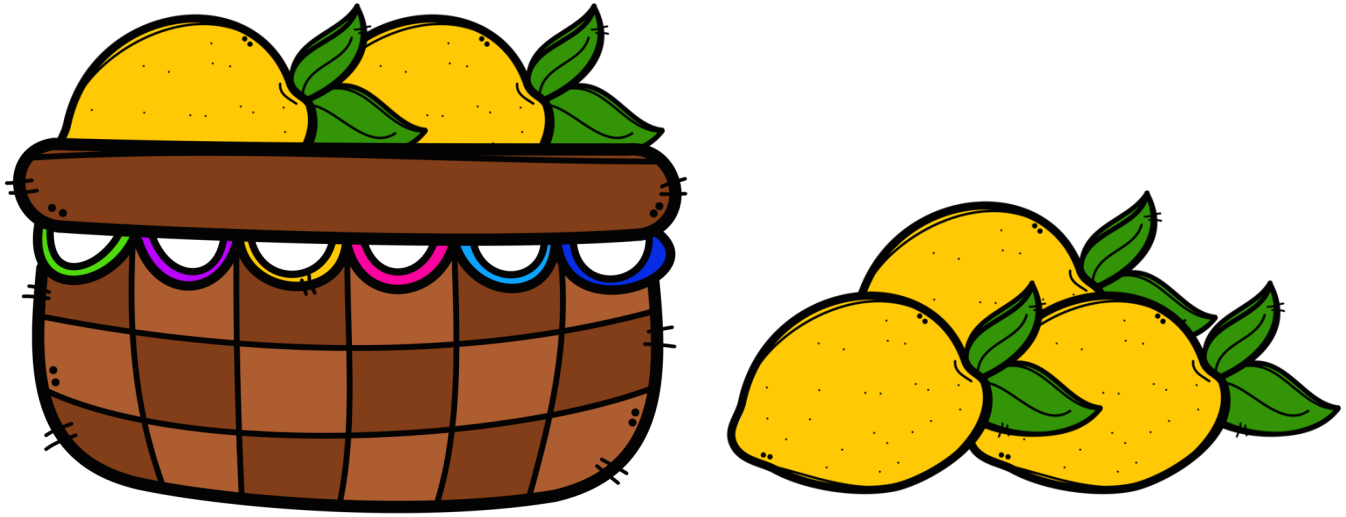

10

There are 7 lemons in the tree and 4 in the basket. How many lemons are there all together?

Oops! Try again

HOME

NEXT

10

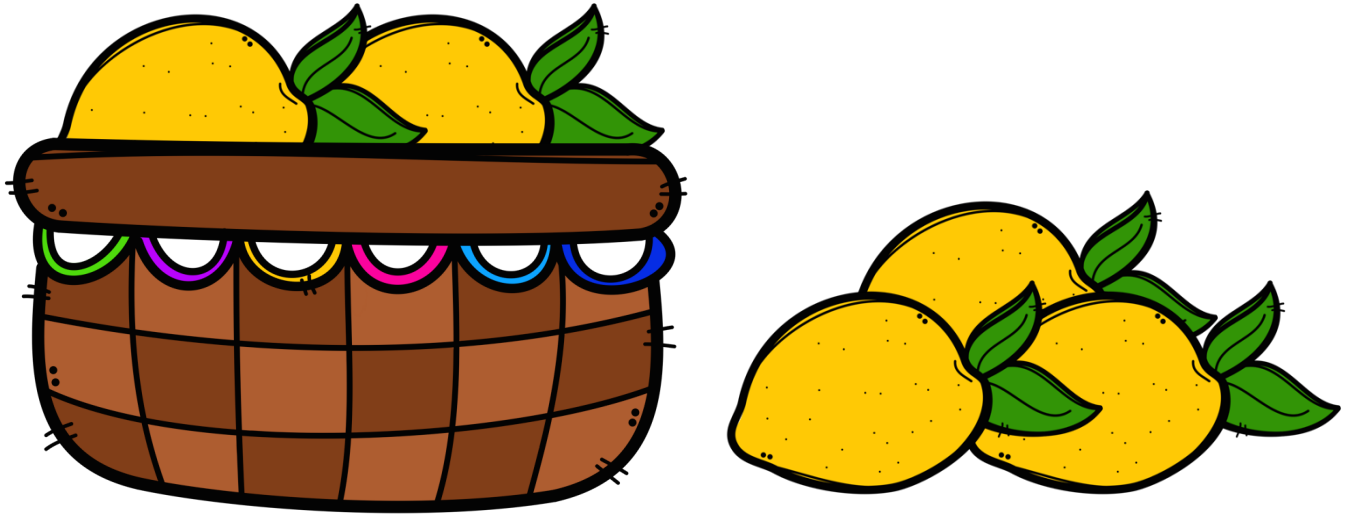

YES! There are 11 lemons all together.

10 13 11

HOME

NEXT

YOU DID IT!

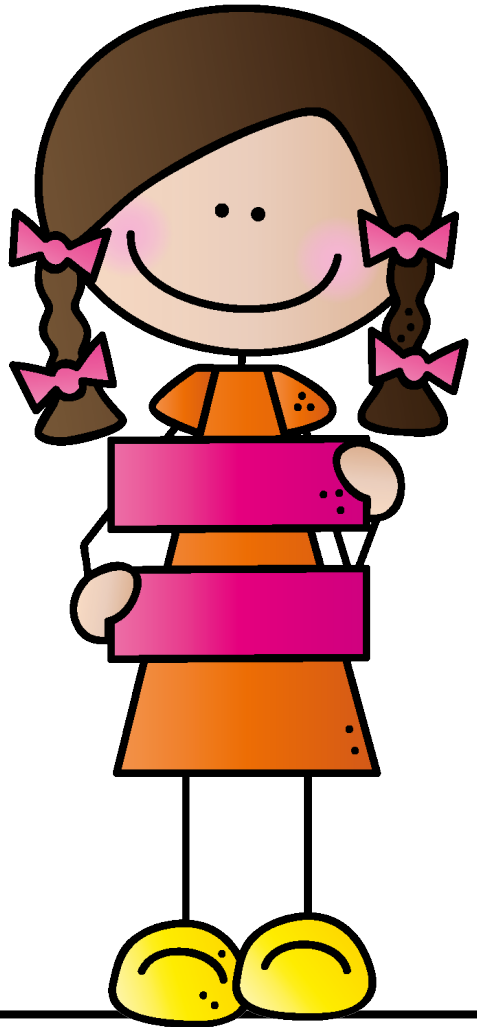

want to play another game?

yes, please!